Chapter 15 Lecture

The Cosmic Perspective

Seventh Edition

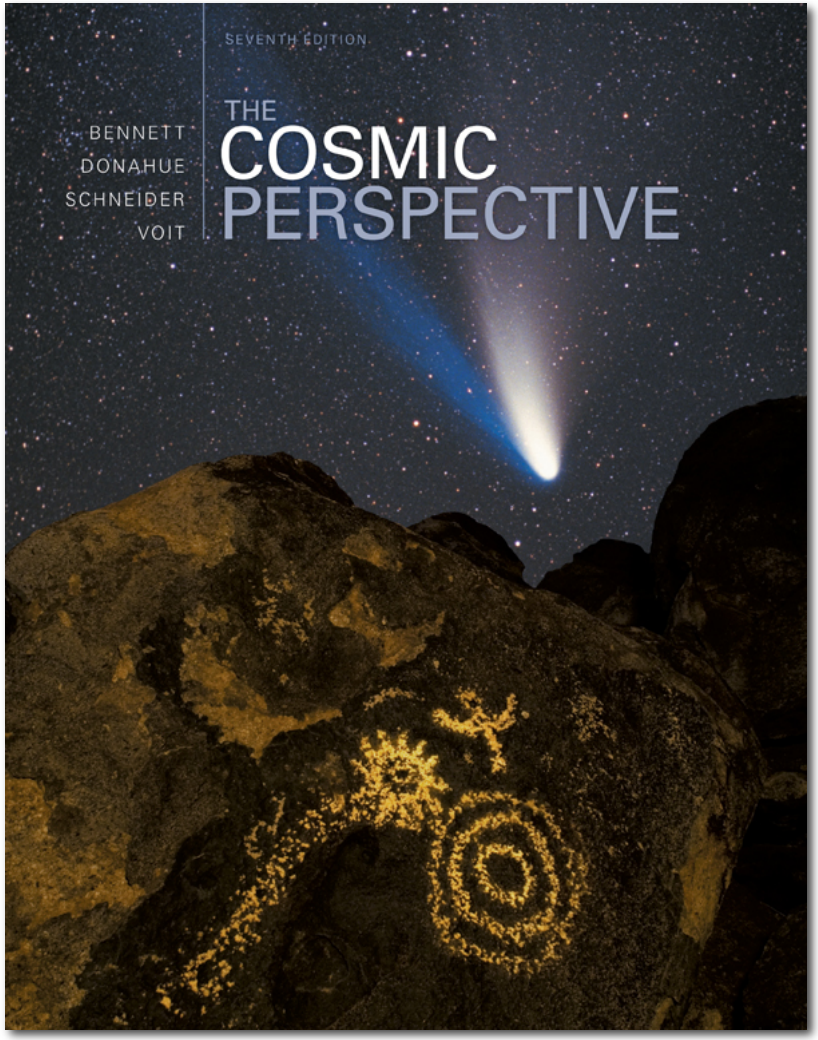

Surveying the Stars

© 2014 Pearson Education, Inc.

15.1 Properties of Stars

- Our goals for learning:
  - **How do we measure stellar luminosities?**
  - **How do we measure stellar temperatures?**
  - **How do we measure stellar masses?**

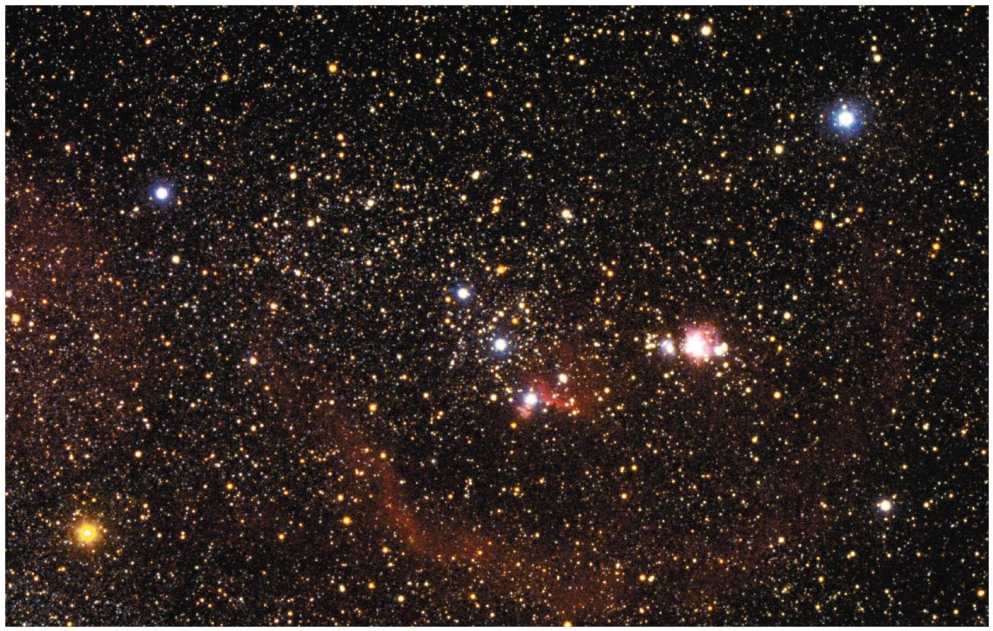

How do we measure stellar luminosities?

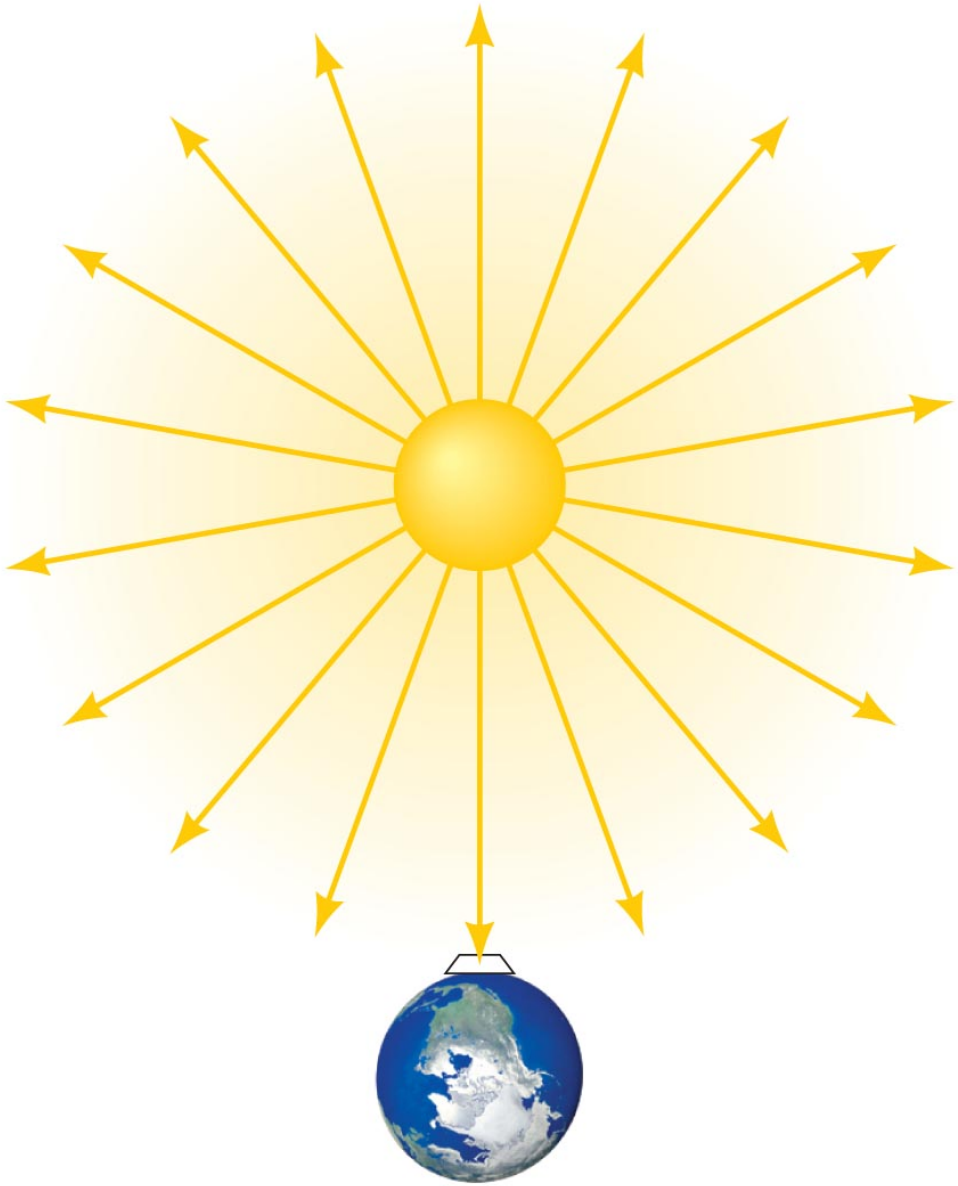

Not to scale!

© 2014 Pearson Education, Inc.

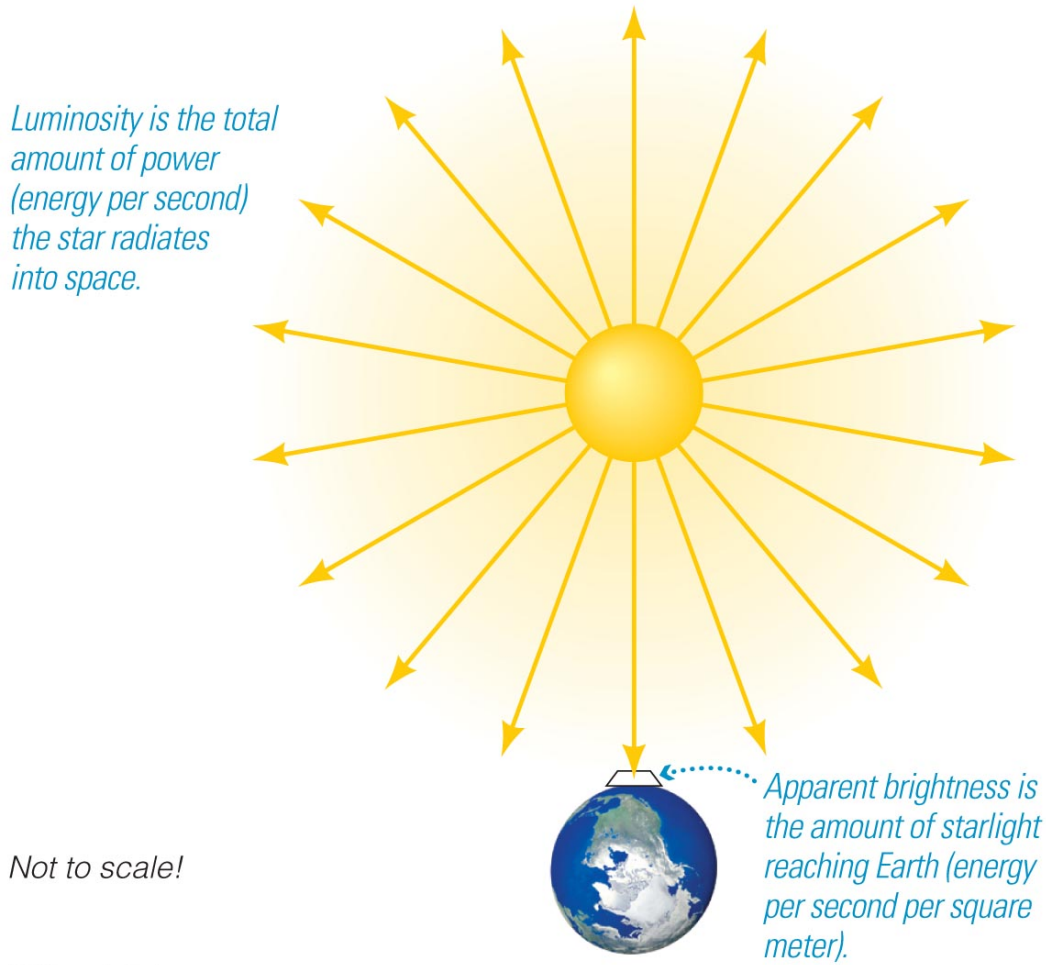

Luminosity:

- Amount of power a star radiates (energy per second = watts)

Apparent brightness:

- Amount of starlight that reaches Earth (energy per second per square meter)

© 2014 Pearson Education, Inc.

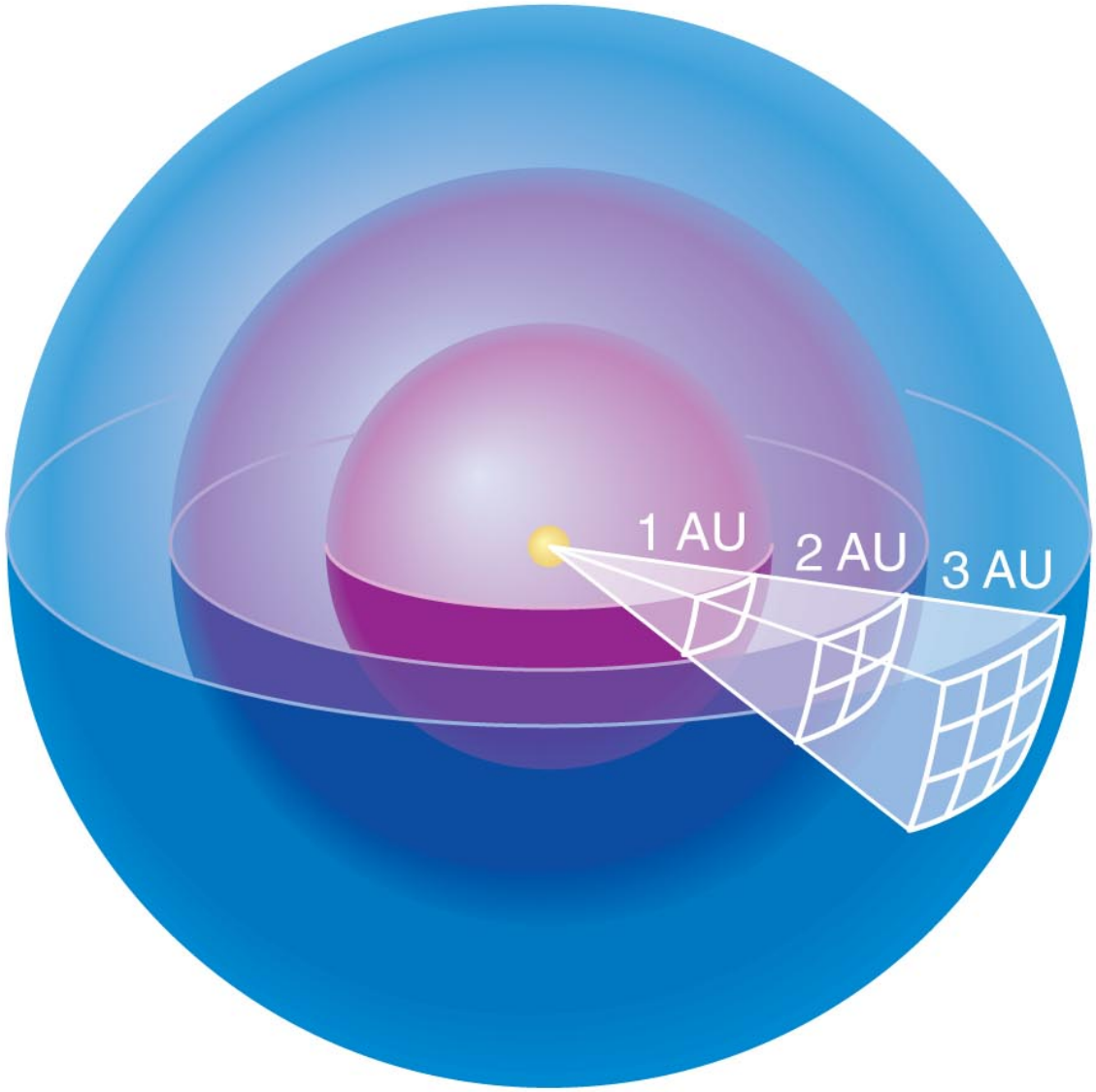

- The amount of luminosity passing through each sphere is the same.

  Area of sphere:

  4π (radius)^2

- Divide luminosity by area to get brightness.

© 2014 Pearson Education, Inc.

Inverse Square Law

- The relationship between apparent brightness and luminosity depends on distance:

$$\text{Brightness} = \frac{\text{Luminosity}}{4\pi\,(\text{distance})^2}$$

- We can determine a star's luminosity if we can measure its distance and apparent brightness:

$$\text{Luminosity} = 4\pi\,(\text{distance})^2 \times (\text{brightness})$$

UNITS:

apparant brightness (or flux) in J s^{-1} m^{-2} (W m^{-2})

source luminosity in J s^{-1} (W)

distance between observer and source in meters

Thought Question

How would the apparent brightness of Alpha Centauri change if it were three times farther away?

A. It would be only 1/3 as bright
B. It would be only 1/6 as bright.
C. It would be only 1/9 as bright.
D. It would be three times brighter.

© 2014 Pearson Education, Inc.

Thought Question

How would the apparent brightness of Alpha Centauri change if it were three times farther away?

A. It would be only 1/3 as bright

B. It would be only 1/6 as bright.

C. It would be only 1/9 as bright.

D. It would be three times brighter.

© 2014 Pearson Education, Inc.

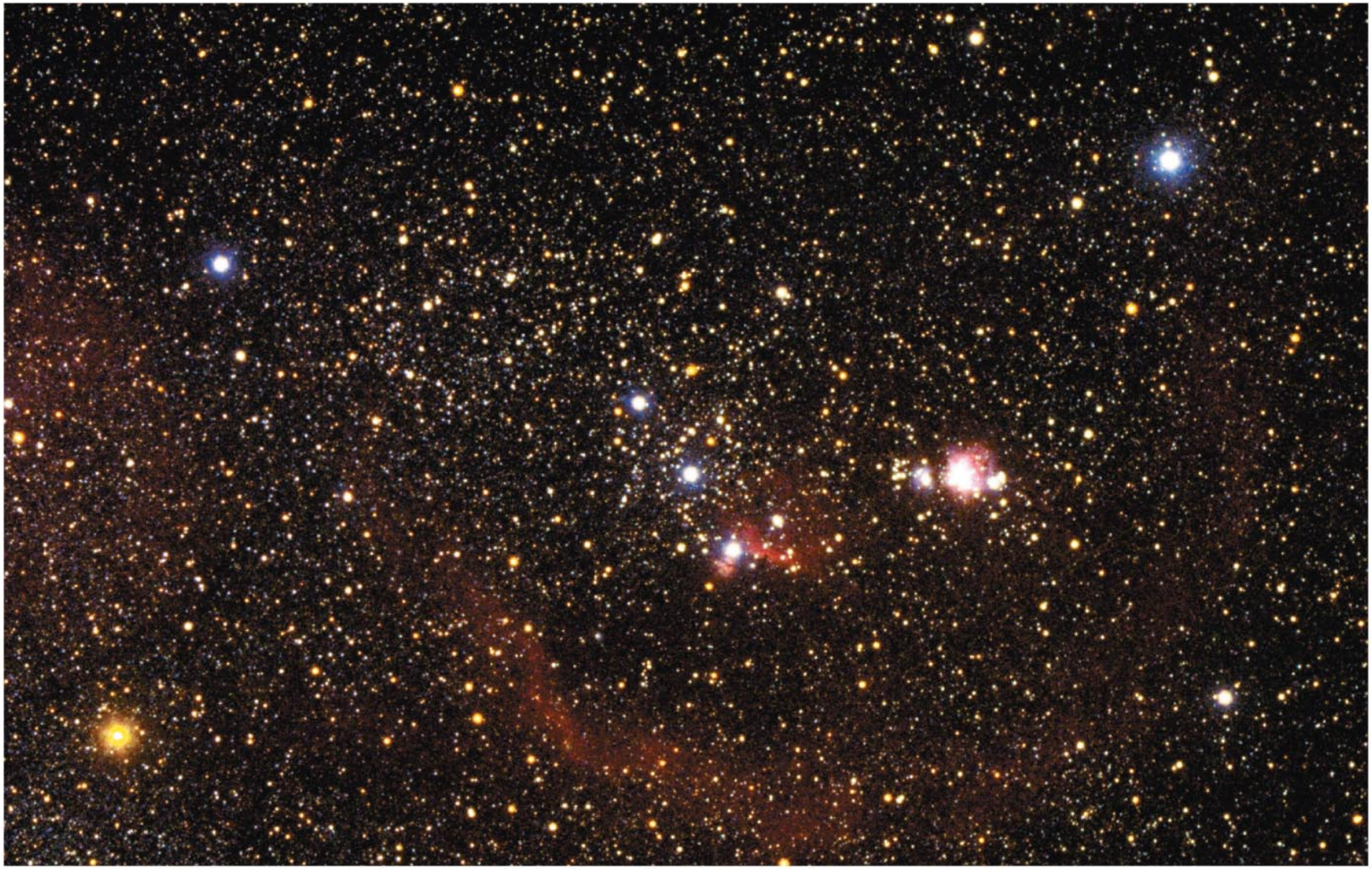

- So how far away are these stars?

© 2014 Pearson Education, Inc.

Measuring Distances

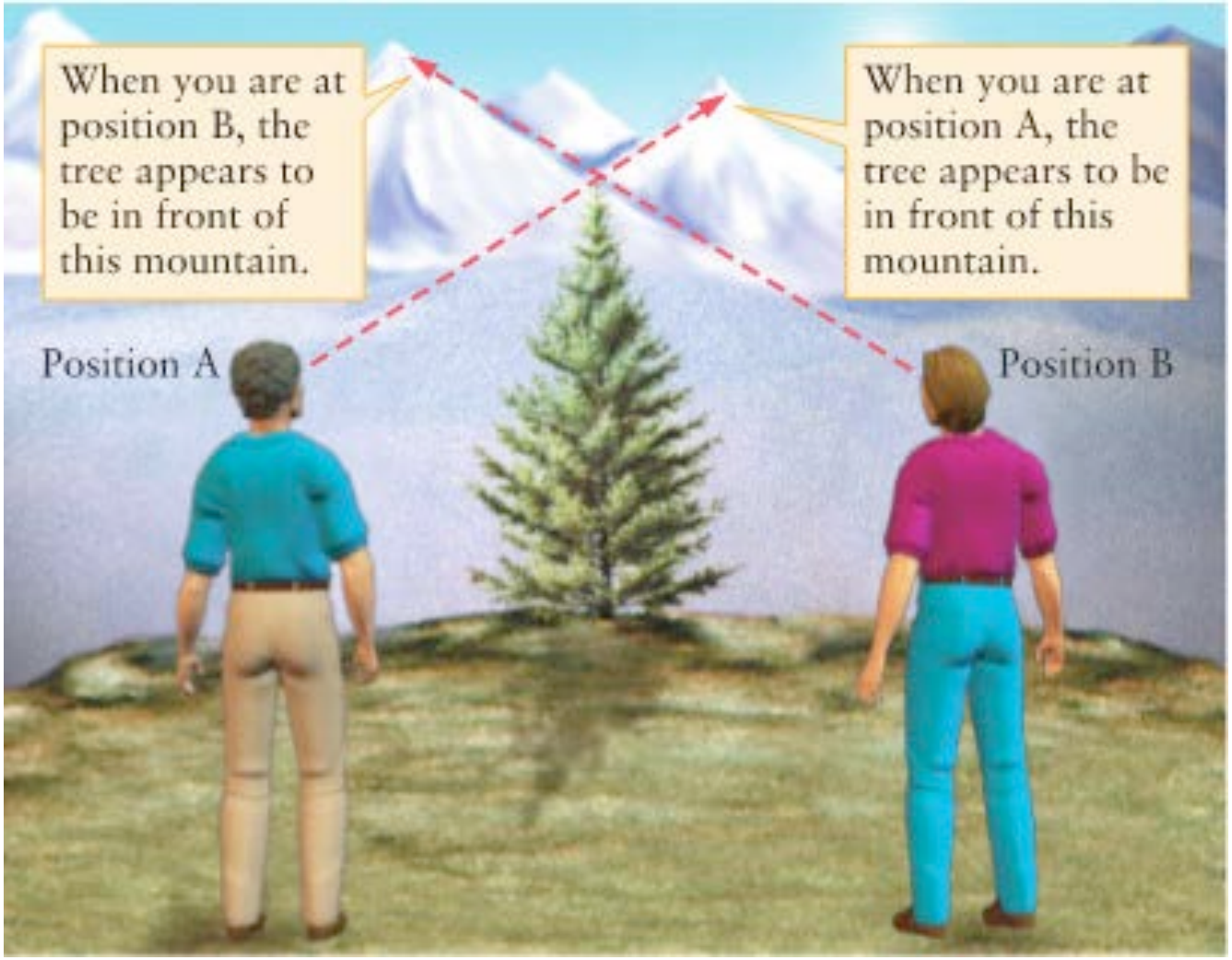

Parallax

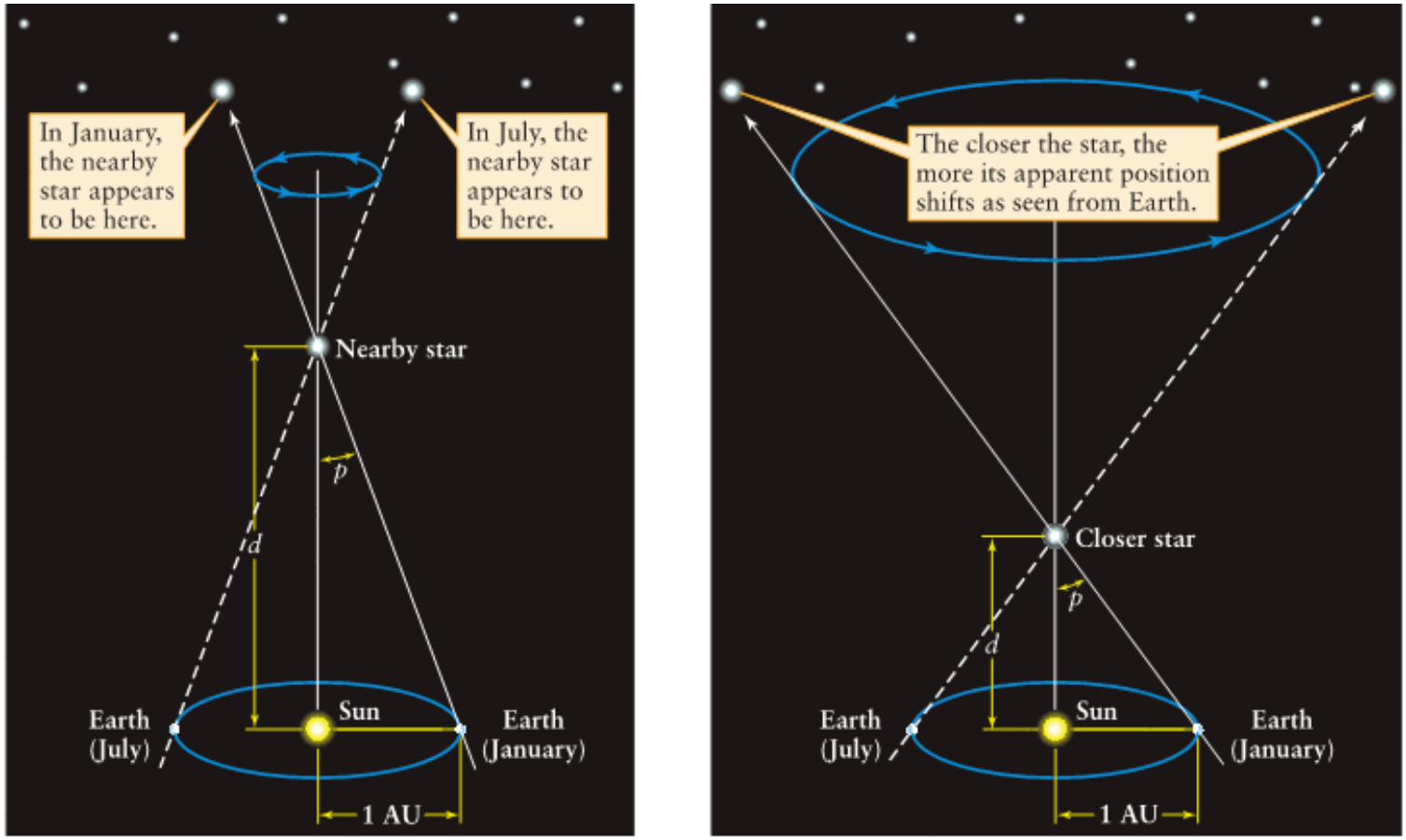

(a) Parallax of a nearby star

(b) Parallax of an even closer star

The distance d to the star (in parsecs) is just 1 over the parallax angle p (in arcseconds): **d = 1/p**.

© 2014 Pearson Education, Inc.

Parallax and Distance

$$p = \text{parallax angle}$$

$$d\,(\text{in parsecs}) = \frac{1}{p\,(\text{in arcseconds})}$$

$$d\,(\text{in light-years}) = 3.26 \times \frac{1}{p\,(\text{in arcseconds})}$$

© 2014 Pearson Education, Inc.

HIPPARCOS

The smallest parallax angle that can be measured from the ground is about 0.01 arcsec so the furthest stars that can have distances measured from the ground are at d = 1/0.01 = 100 pc.

Observations made in space permit measurements of even smaller parallax angles down to 0.001 arcsec corresponding to distances of 1000 pc.

The satellite **Hipparcos** has measured about 118,000 stars using the parallax method.

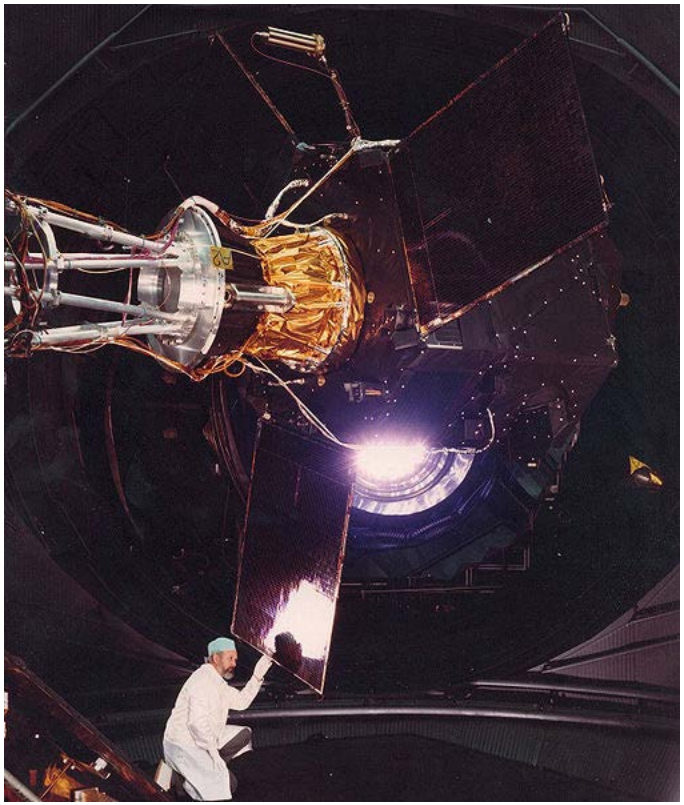

Hipparcos

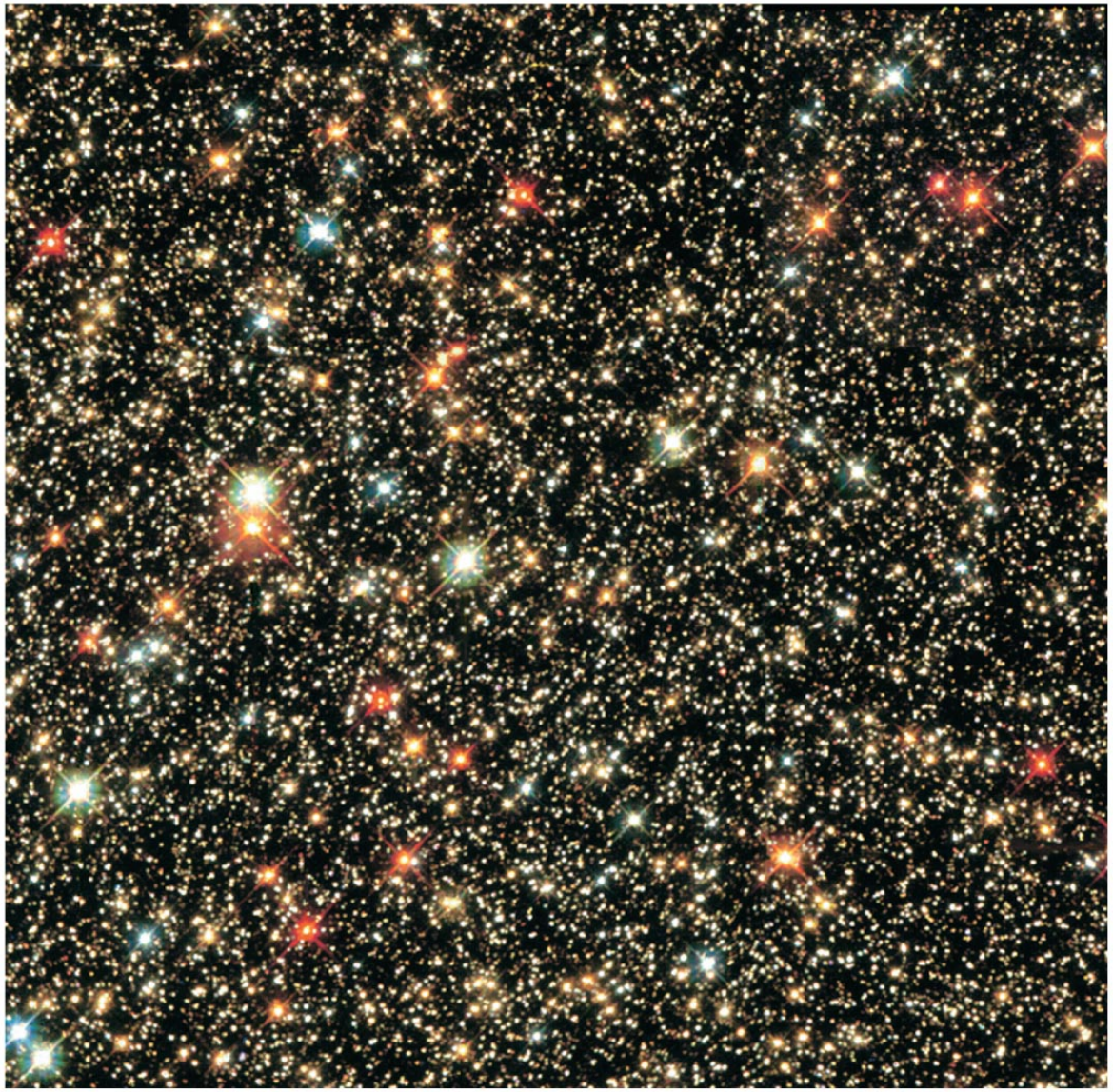

- Most luminous stars (not common):

  $10^6\ L_{Sun}$

- Least luminous stars (common):

  $10^{-4} L_{Sun}$

- (L_{Sun} is luminosity of Sun)

© 2014 Pearson Education, Inc.

Magnitude Scale: Apparent Magnitude

The **magnitude scale** is a system used to denote the brightness of an astronomical object.

Keep in mind that **the greater the apparent magnitude, the dimmer the star.**

A second magnitude star is a factor of 2.512 fainter in brightness than a 1 magnitude star, a third magnitude star is fainter by a factor of 2.512 from a second magnitude star …

$$m_1 - m_2 = 2.5\log_{10}\left(\frac{b_2}{b_1}\right)$$

m_1, m_2 = apparent magnitudes of sources 1 and 2, respectively

b_1, b_2 = apparant brightnesses of sources 1 and 2, respectively

Magnitude Scale: Apparent Magnitude

$$m_1 - m_2 = 2.5\log_{10}\left(\frac{b_2}{b_1}\right) \Rightarrow \frac{m_1 - m_2}{2.5} = \log_{10}\left(\frac{b_2}{b_1}\right) \Rightarrow 10^{\frac{m_1 - m_2}{2.5}} = \frac{b_2}{b_1}$$

Example: If the apparent magnitudes of two stars are $m_1 = 15$ and $m_2 = 10$ what is the ratio of the apparent brightnesses of star 2 to star 1 ($b_2/b_1 = ?$)

Solution:

$$\frac{b_2}{b_1} = 10^{\frac{m_1 - m_2}{2.5}} = 10^{\frac{15-10}{2.5}} = 10^{\frac{5}{2.5}} = 10^2 = 100$$

Magnitude Scale: Absolute Magnitude

Absolute magnitude: The apparent magnitude that a star would have if it were at a distance of 10 parsecs from Earth.

The apparent magnitude of the Sun is -26.7. If the Sun were moved to a distance of 10 parsecs from the Earth, it would look fainter and have a magnitude of +4.8.
(remember larger magnitudes means fainter)

The relation between the apparent and absolute magnitudes of an object is:

$$m - M = 5\log d - 5$$

d = distance between the Earth and the object in parsec

m - M is referred to as the distance modulus

How do we measure stellar temperatures?

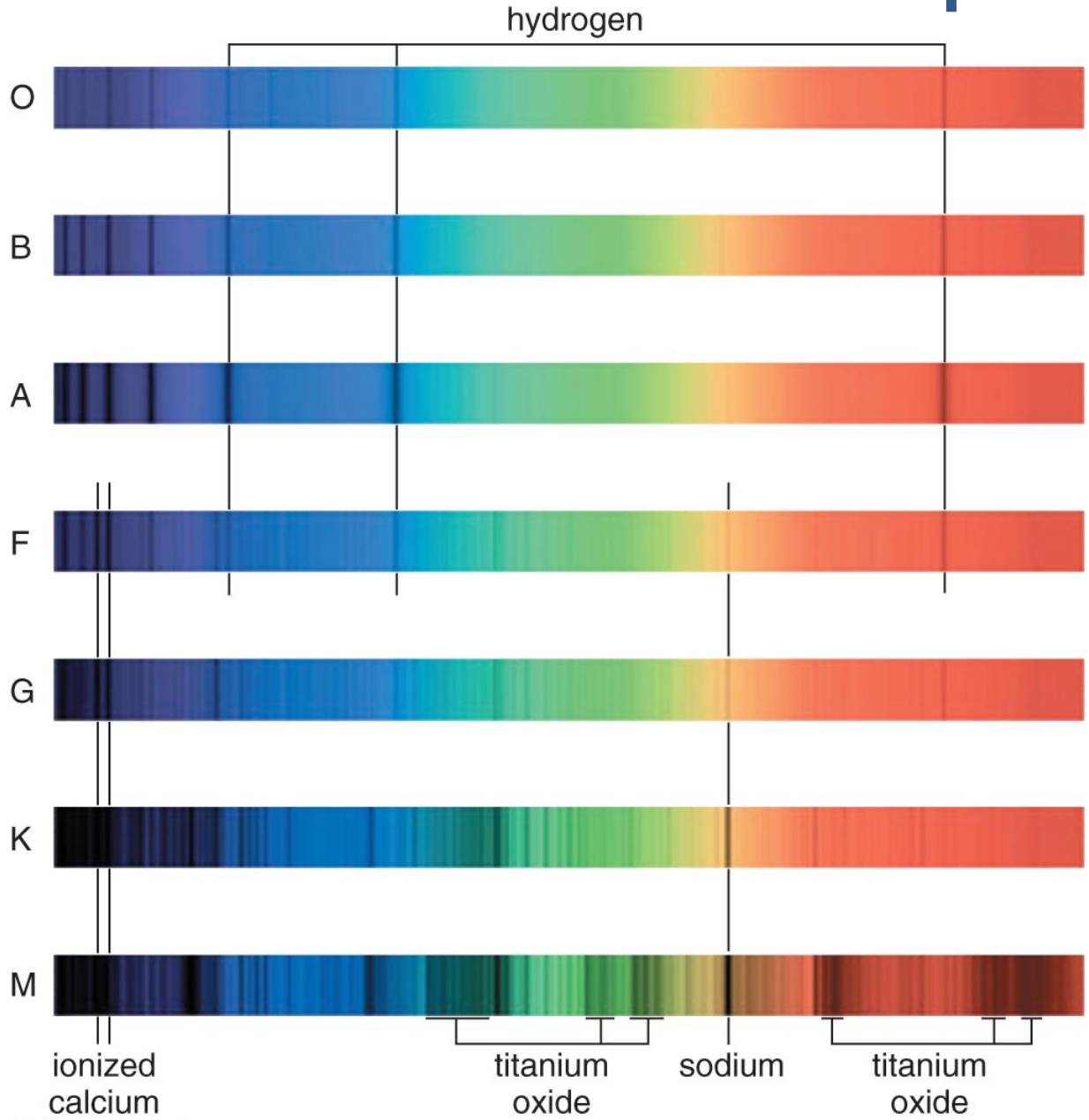

© 2014 Pearson Education, Inc.

Colors and Temperature

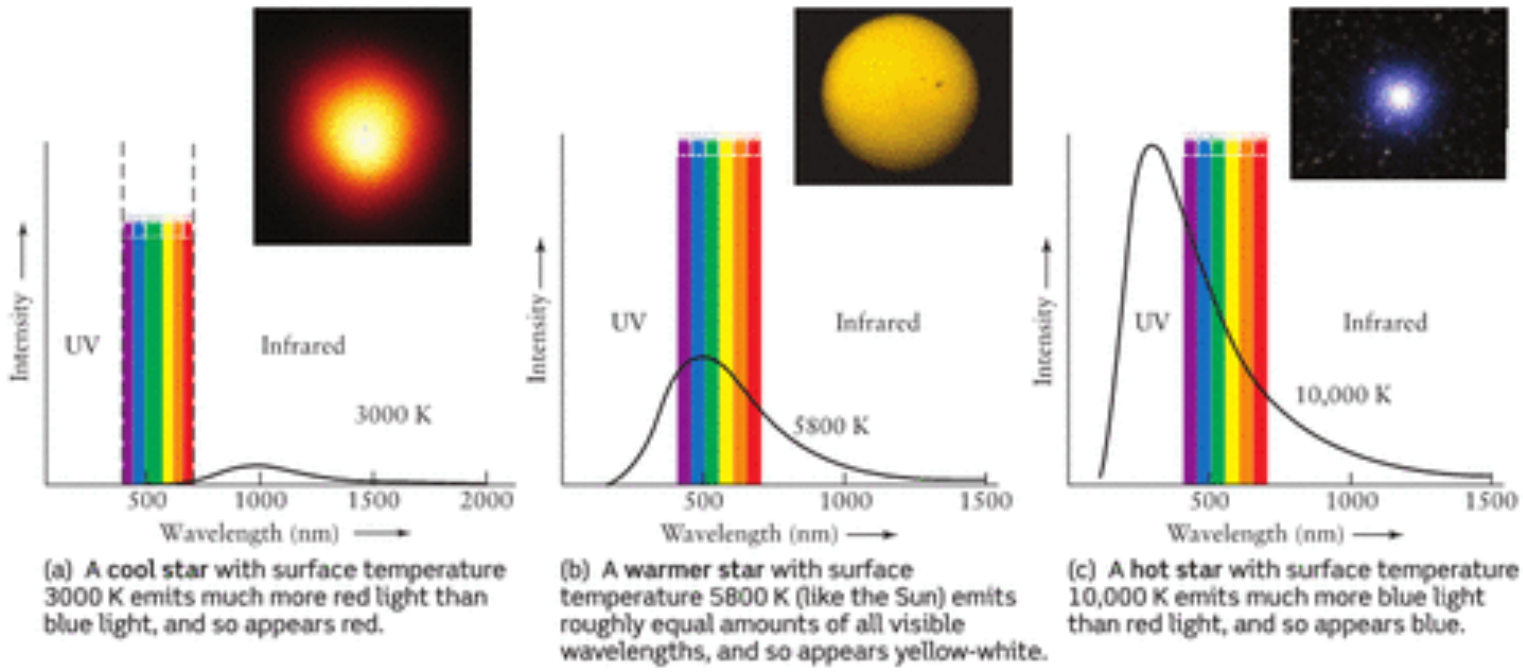

(a) **A cool star** with surface temperature 3000 K emits much more red light than blue light, and so appears red.

(b) **A warmer star** with surface temperature 5800 K (like the Sun) emits roughly equal amounts of all visible wavelengths, and so appears yellow-white.

(c) **A hot star** with surface temperature 10,000 K emits much more blue light than red light, and so appears blue.

A stars temperature is related its color. Red stars a relatively cold and blue stars are relatively hot.

Measuring Temperatures with Filters

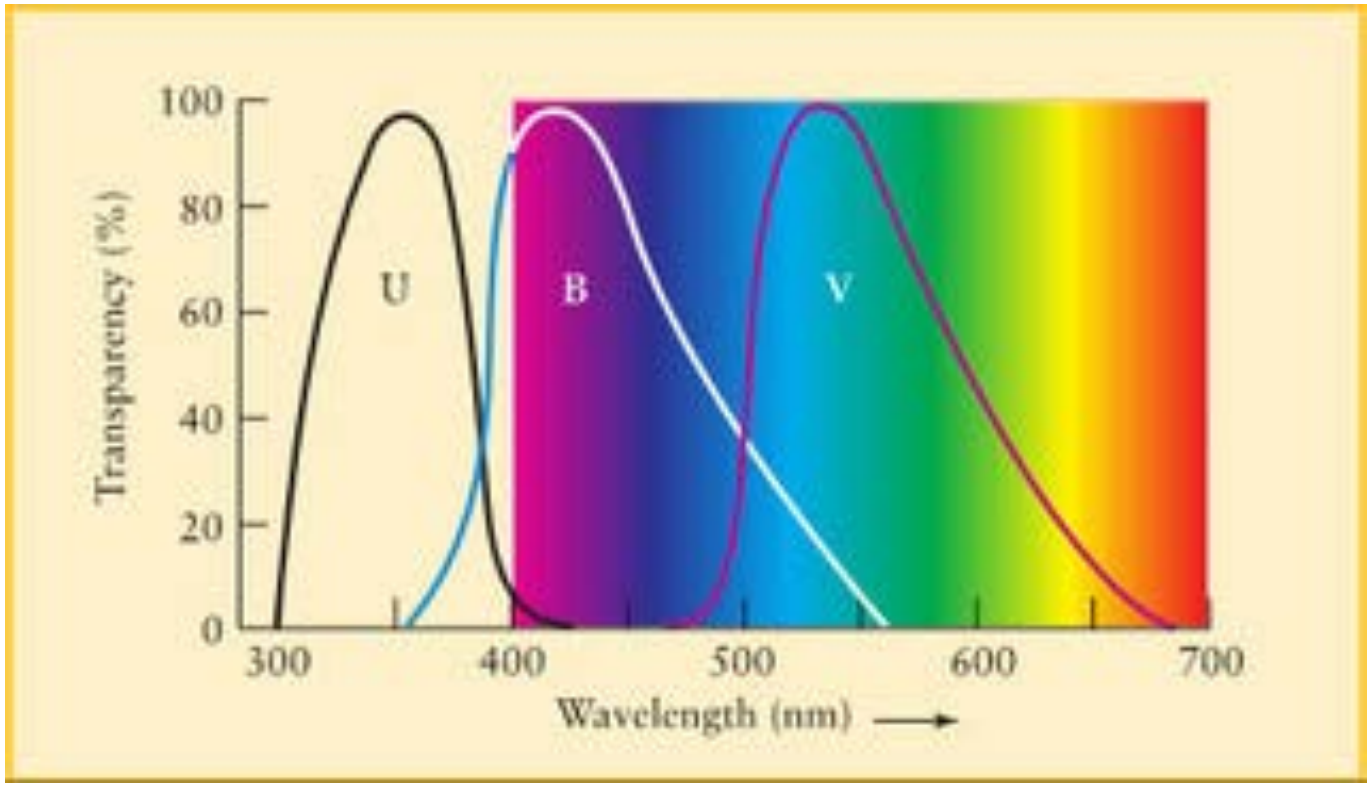

A filter is transparent to a certain wavelength band.
A **U filter** is more transparent in the ultraviolet band a **B filter** if more transparent in the blue and a **V filter** is more transparent in the yellow-green.

Measuring Temperatures with Filters

Method: First measure a stars brightness through each of the U, B and V filters. This gives the apparent brightnesses of b_U, b_B and b_V.

Then compare the relative brightnesses by taking the ratios b_V/b_B and b_B/b_U. These ratios indicate the temperature of the stars surface.

Spectra of Stars

Absorption spectra in stars are produced in the following way:

A star produces a **continuum spectrum** from hot (T_{gas}) dense gas in its atmosphere. This spectrum is very close to that of a **blackbody spectrum** with a temperature of T_{gas}.

The stars continuum radiation goes through cooler parts of its upper atmosphere where **photons of only certain wavelengths are absorbed.**

The **wavelengths** of the absorption lines are **characteristic of the elements and the ionization level** of the stars absorbing gas.

Stellar Classification

To bring some order in the zoo of stellar spectra astronomers have grouped stars according to the appearance of their spectra. These **classifications of stars according to the appearance of their spectra** are called **spectral classes**.

The **spectra classes** are labeled:

O B A F G K M L T

A refined scheme adds a number ranging from 0 to 9 to each letter. This subdivision of the spectral class is called **spectral type**.

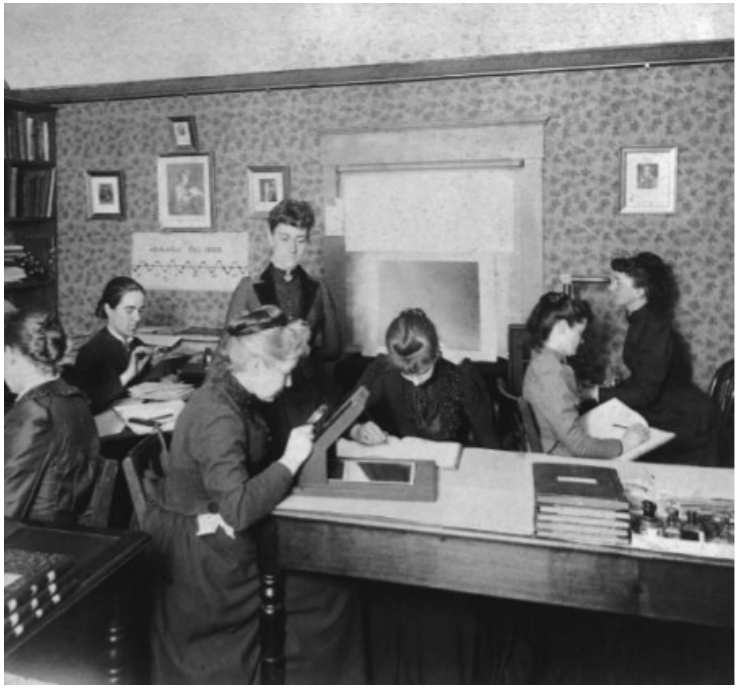

In the late 1800's a team of women at the Harvard College Observatory undertook the task of classifying the spectra of hundreds of thousands of stellar spectra.

Stellar Spectra and Temperature

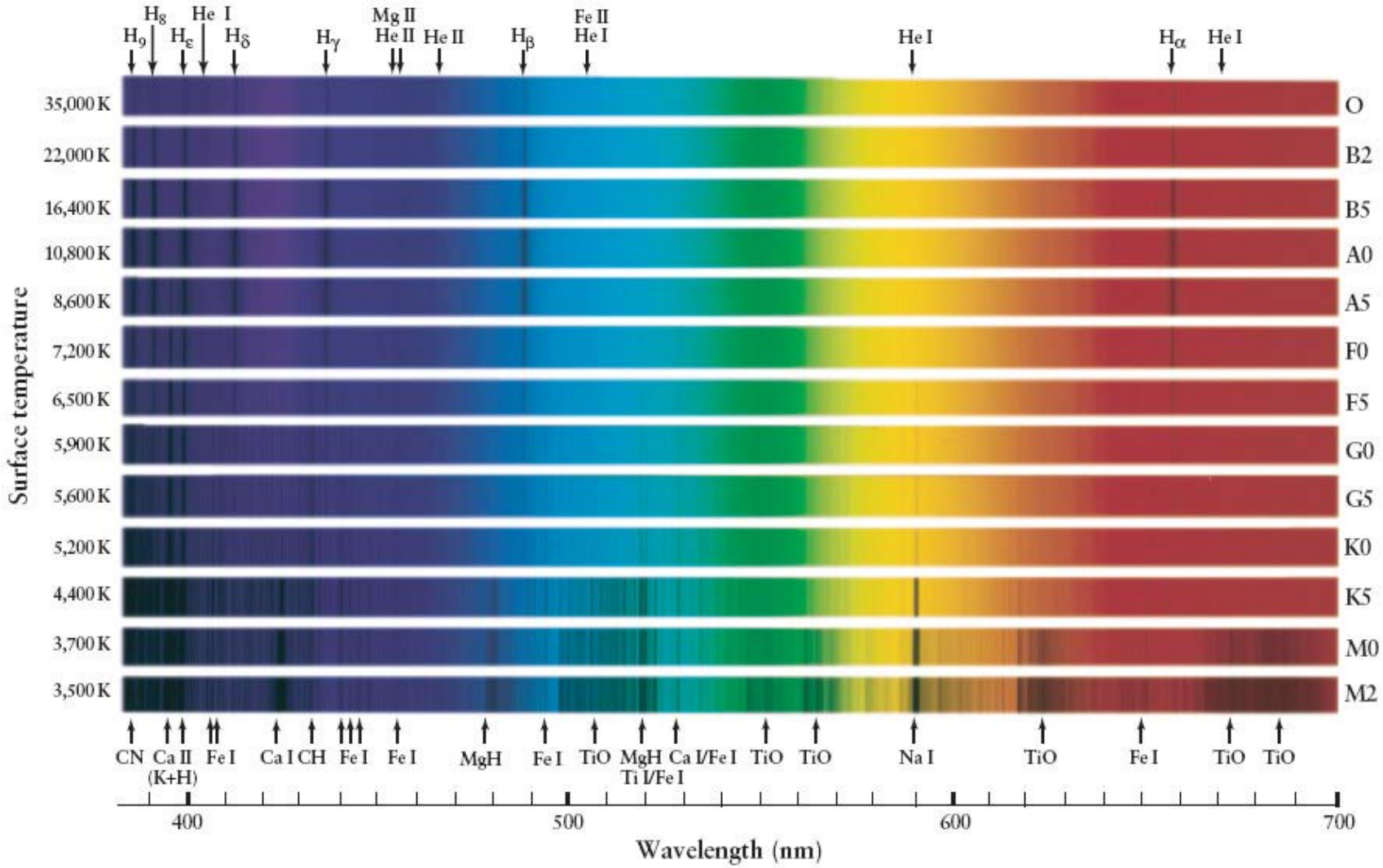

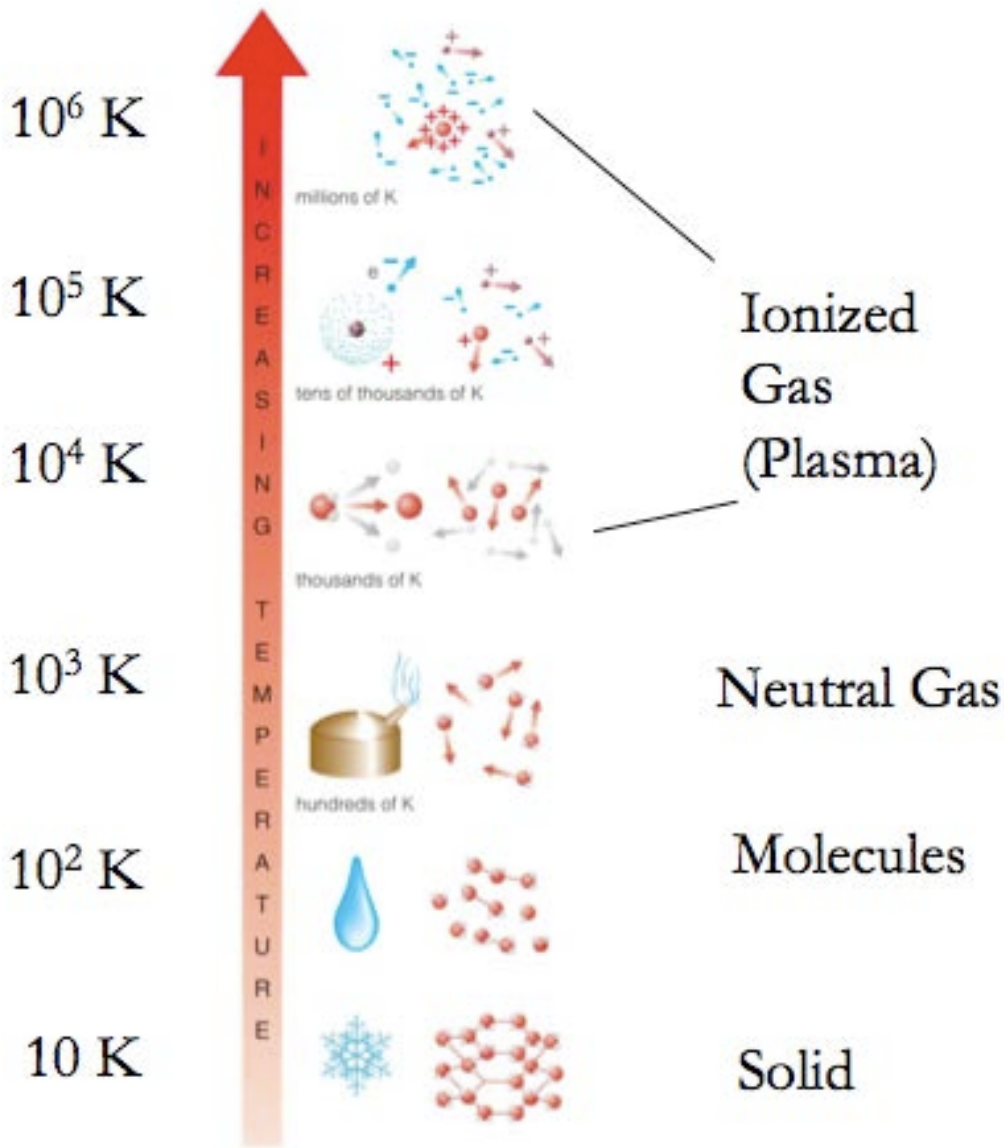

- Level of ionization also reveals a star's temperature.

© 2014 Pearson Education, Inc.

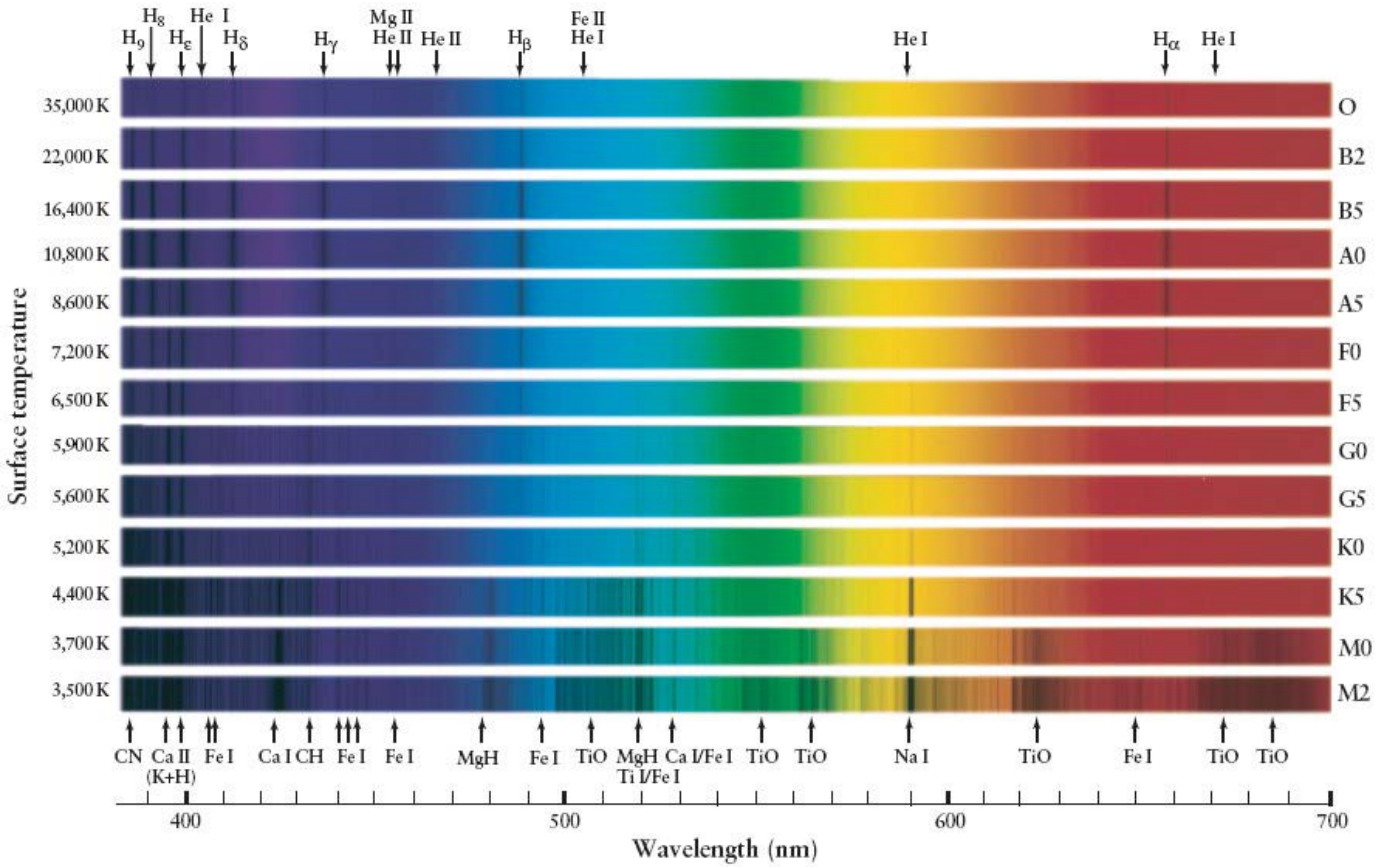

- Absorption lines in star's spectrum tell us its ionization level and its temperature.

- (Hottest) O B A F G K M (Coolest)

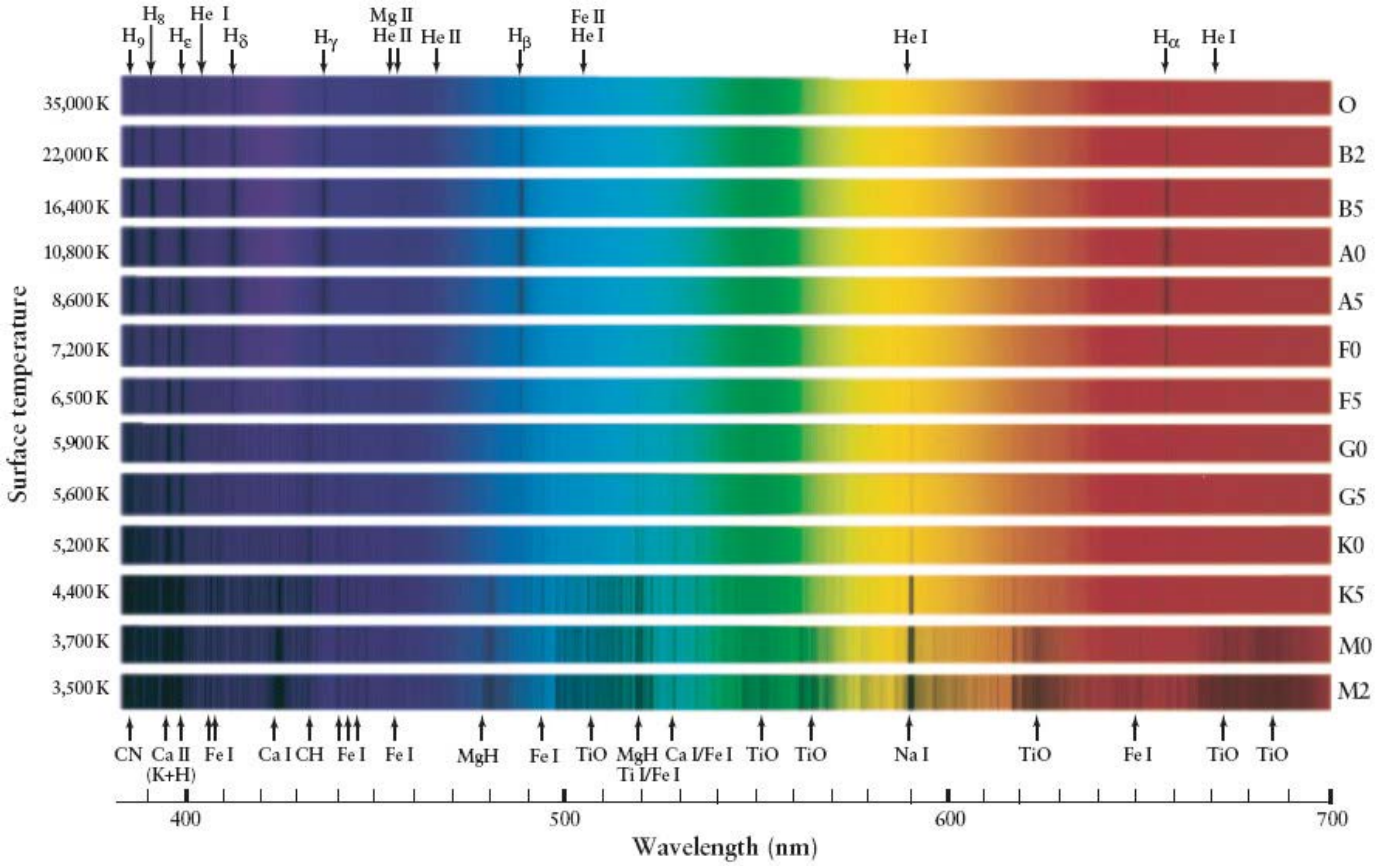

For T > 20,000 K most H atoms are ionized so the Balmer lines are very weak in very hot stars.

For T < 4,000 K most H atoms have electrons in the n = 1 level and the Balmer lines are very weak in very cool stars.

Remembering Spectral Types

(Hottest) O B A F G K M (Coolest)

- Oh, Be A Fine Girl, Kiss Me
- Only Boys Accepting Feminism Get Kissed Meaningfully

© 2014 Pearson Education, Inc.

Thought Question

Which kind of star is hottest?

A. M star
B. F star
C. A star
D. K star

© 2014 Pearson Education, Inc.

Thought Question

Which kind of star is hottest?

A. M star
B. F star
C. A star
D. K star

© 2014 Pearson Education, Inc.

Brown Dwarfs

Brown Dwarfs are starlike objects that are not massive enough ($M < 0.08\ M_{\odot}$) to sustain hydrogen fusion in their core.
They have temperatures lower than those of spectral class M stars.

They are primary heated by Kelvin-Helmoltz contraction.

Since they are so cool **their spectra peak in the infrared**.

Brown Dwarf spectra have a rich variety of **absorption lines produced by molecules**.

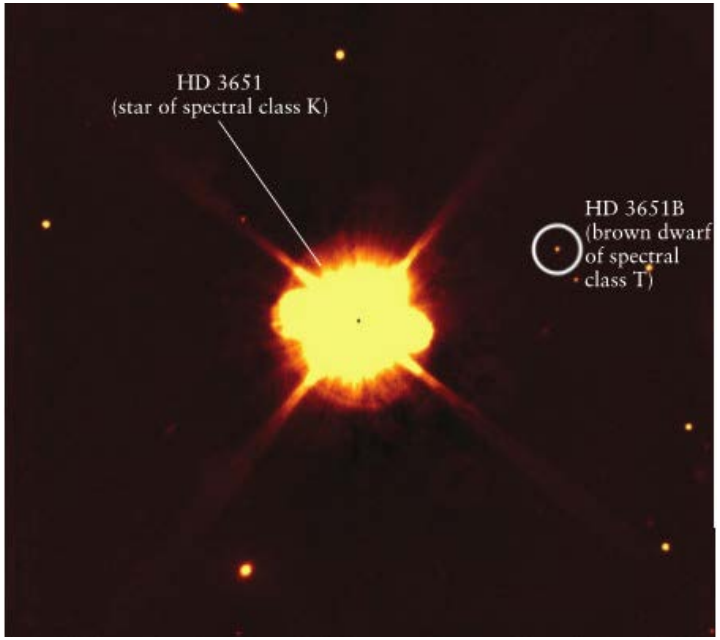

Infrared image of brown dwarf HD3561B. The star HD 3561 is of spectral class K, with a surface temperature of about 5200 K. HD 3651 is orbited by a brown dwarf with a surface temperature between 800 and 900 K and a luminosity just 1/300,000 that of the Sun.

Stellar Radii

$$\text{Stefan - Boltzmann Law}: F = \sigma T^4$$

$$\text{Inverse Square Law}: F = \frac{L}{4\pi R^2}$$

F = flux at the stars surface in W m^{-2}

L = stars luminosity in W

R = radius of stars emitting surface in meters

T = temperature of stars surface in kelvins

σ = Stefan - Boltzmann contant $= 5.67 \times 10^{-8}$ W m^{-2} K^{-4}

Stellar Radii

$L = 4\pi R^2 \sigma T^4$ Equation (1)

$L_\odot = 4\pi R_\odot^2 \sigma T_\odot^4$ Equation (2)

Dividing equation 1 by equation 2 we have:

$L/L_\odot = (R/R_\odot)^2 (T/T_\odot)^4$ Equation (3)

Solving for $R/R_\odot$ we have:

$R/R_\odot = \sqrt{L/L_\odot}(T_\odot/T)^2$

Example: The bright reddish star Betelgeuse in the constellation Orion is 60,000 times more luminous than the Sun and has a surface temperature of 3500 K. How much larger is Betelgeuse's radius from the Sun's radius ? ($T_\odot$=5,800 K)

Measuring the Properties of Stars

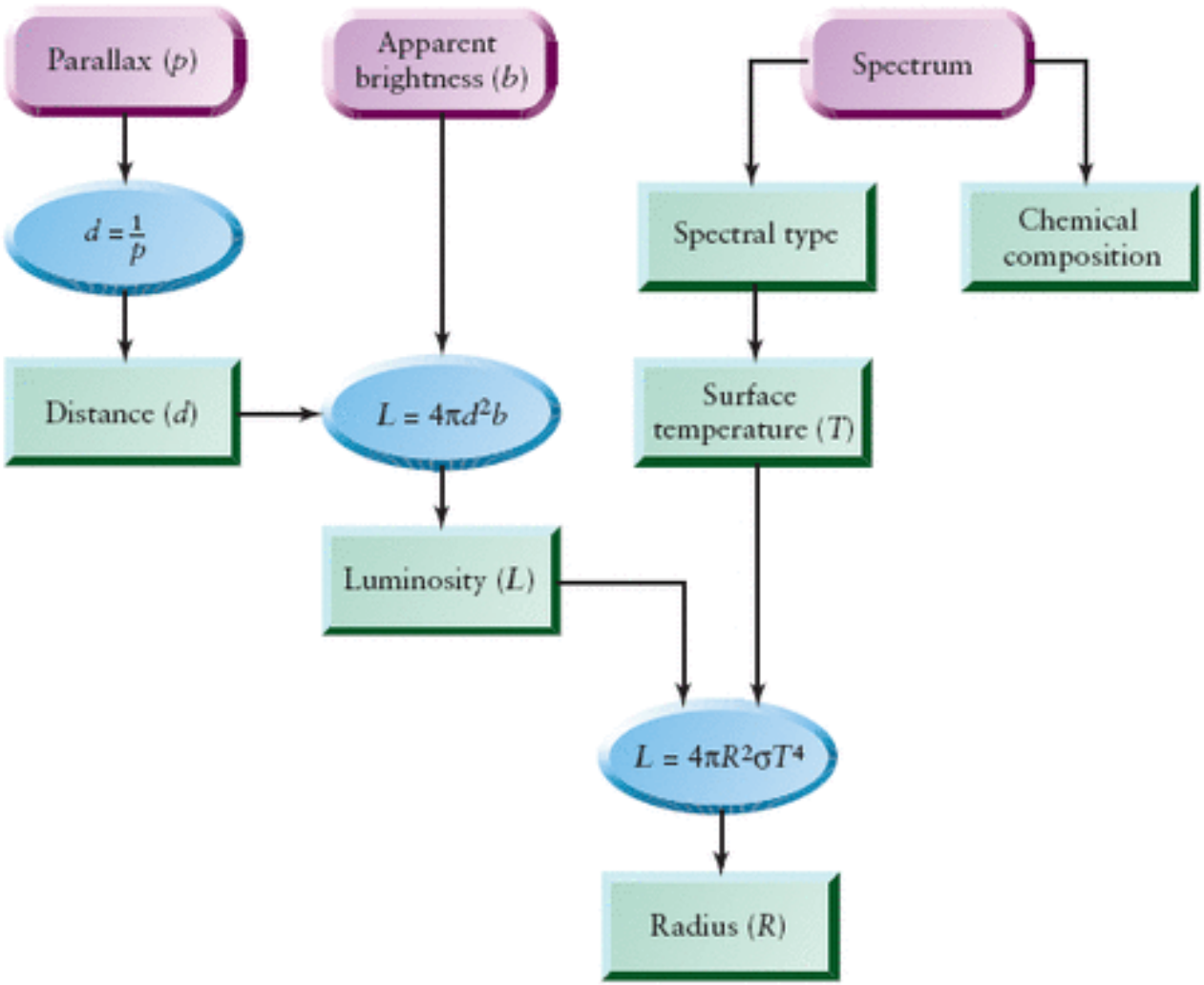

Binary Star Systems

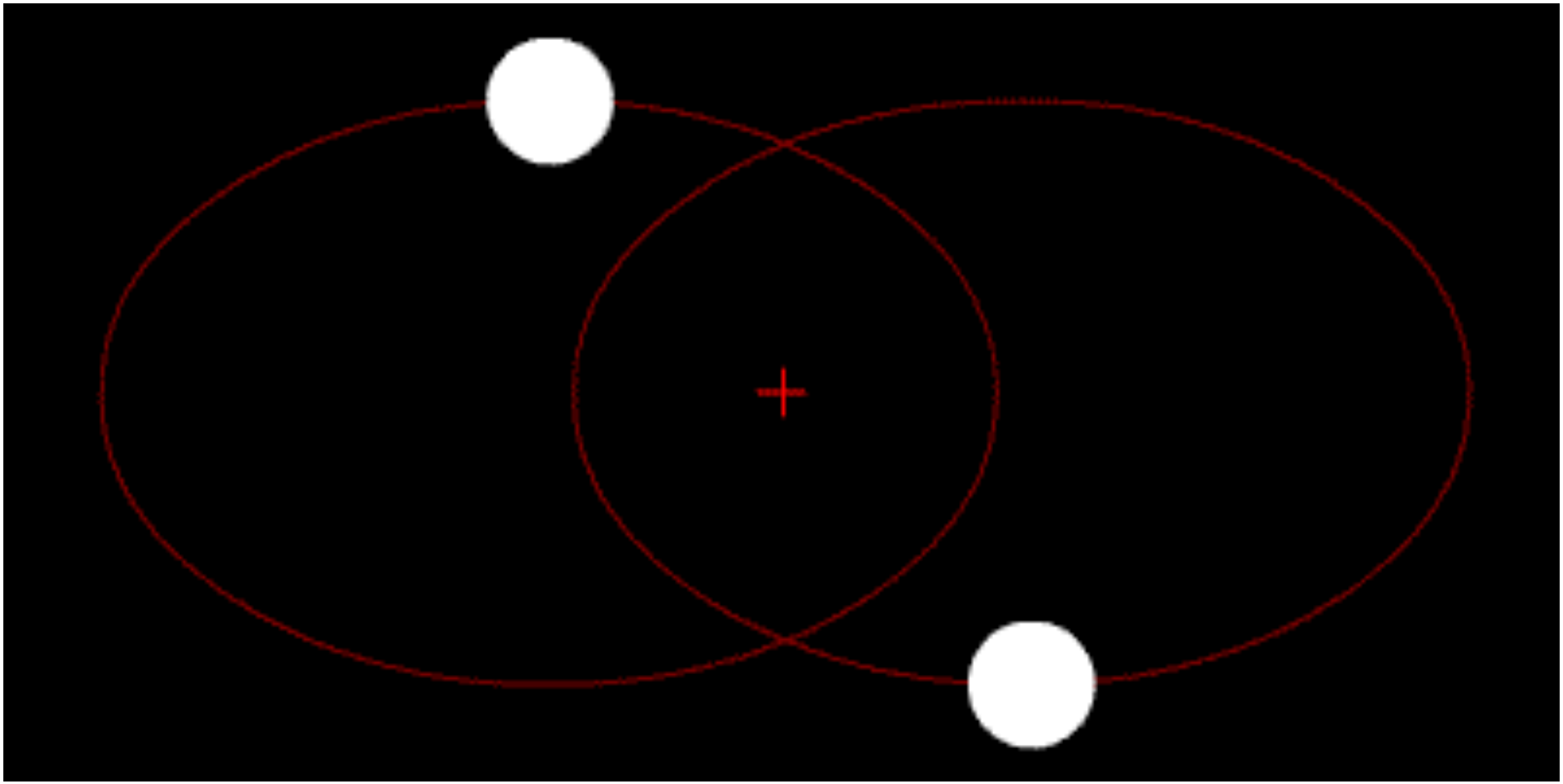

How do we measure stellar masses?

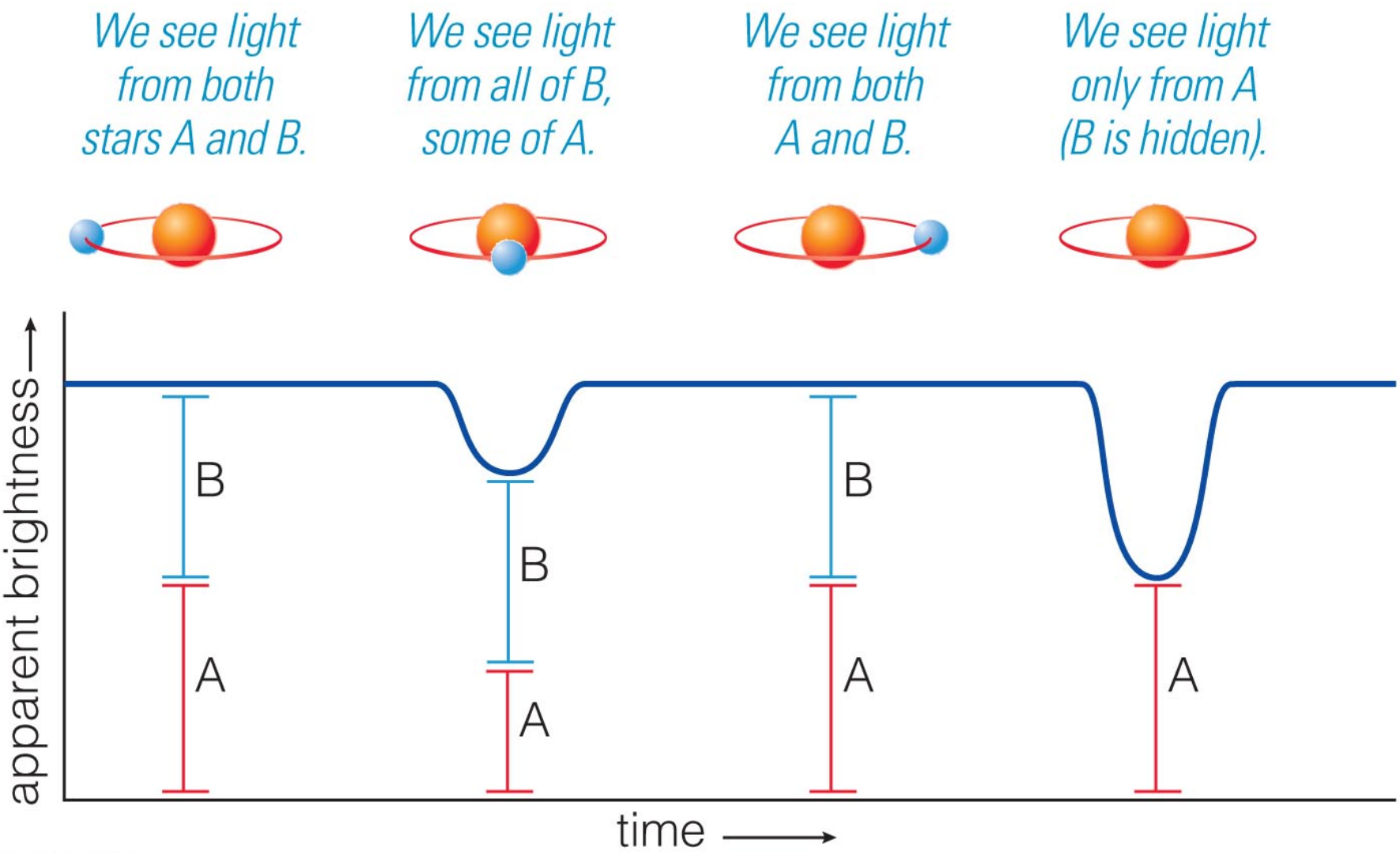

© 2014 Pearson Education, Inc.

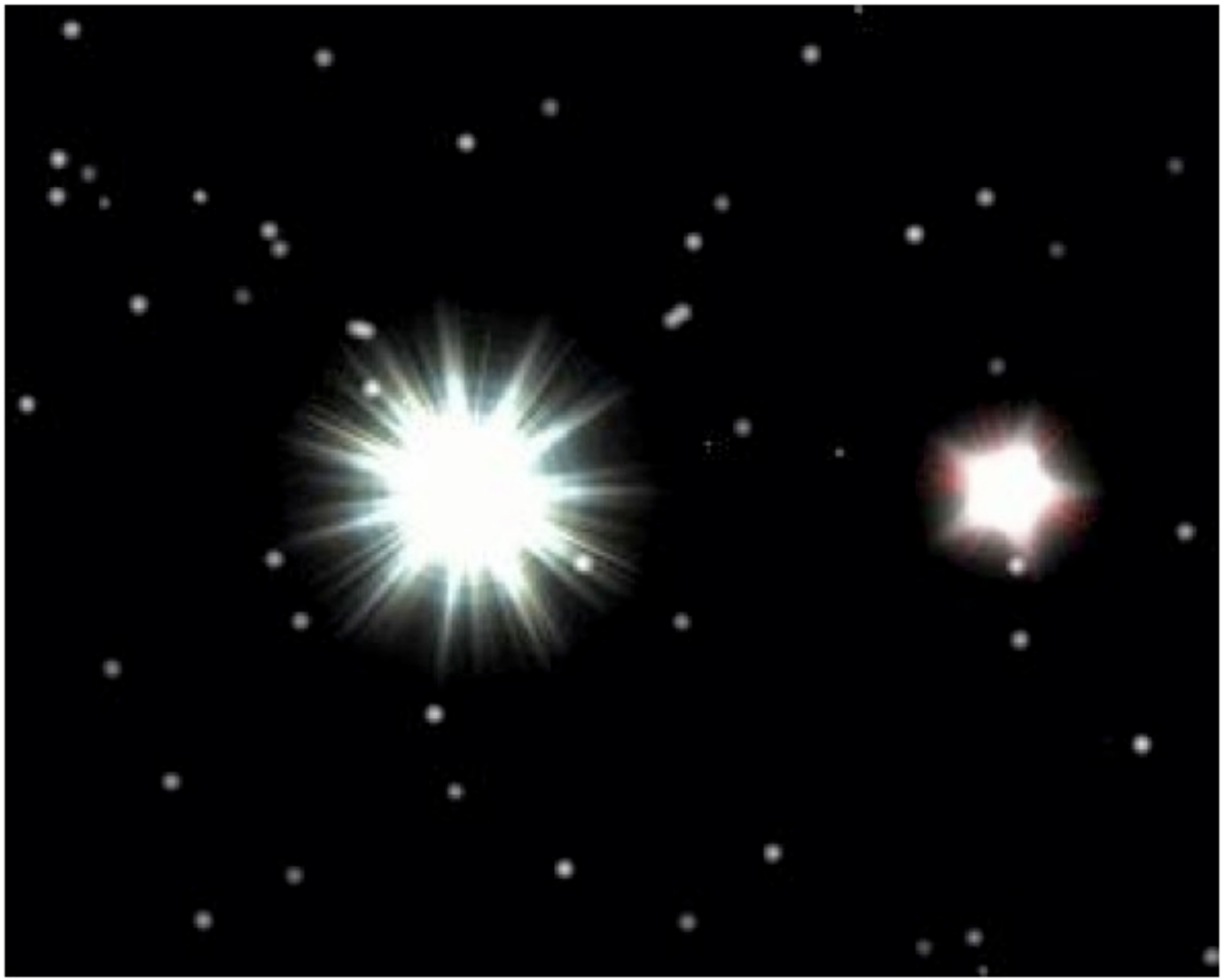

- The orbit of a binary star system depends on strength of gravity.

© 2014 Pearson Education, Inc.

Types of Binary Star Systems

- Visual binary
- Spectroscopic binary
- Eclipsing binary

About half of all stars are in binary systems.

© 2014 Pearson Education, Inc.

Visual Binary

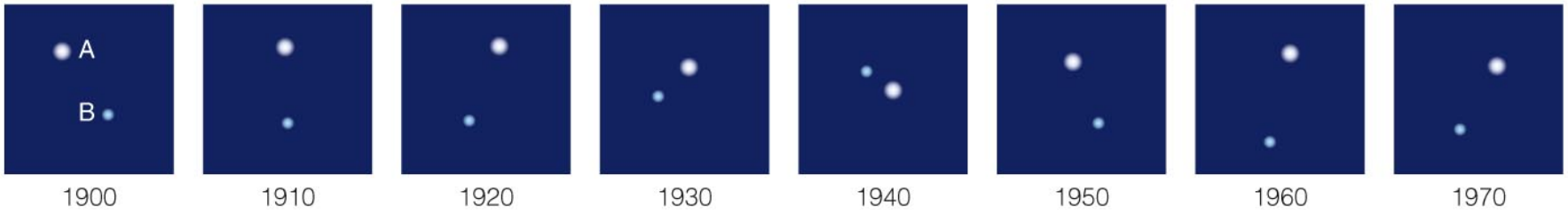

- We can directly observe the orbital motions of these stars.

© 2014 Pearson Education, Inc.

Spectroscopic Binary

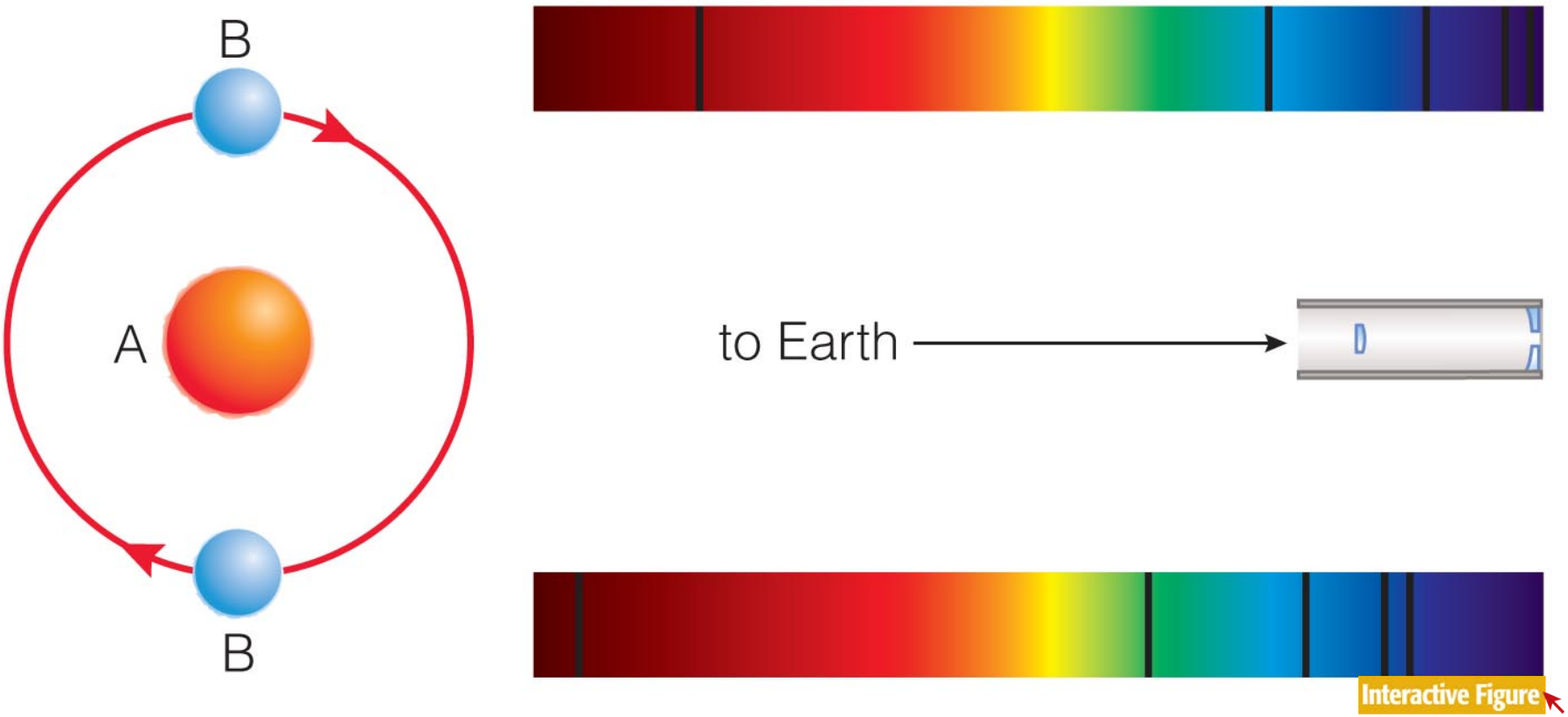

- We determine the orbit by measuring Doppler shifts.

© 2014 Pearson Education, Inc.

Eclipsing Binary

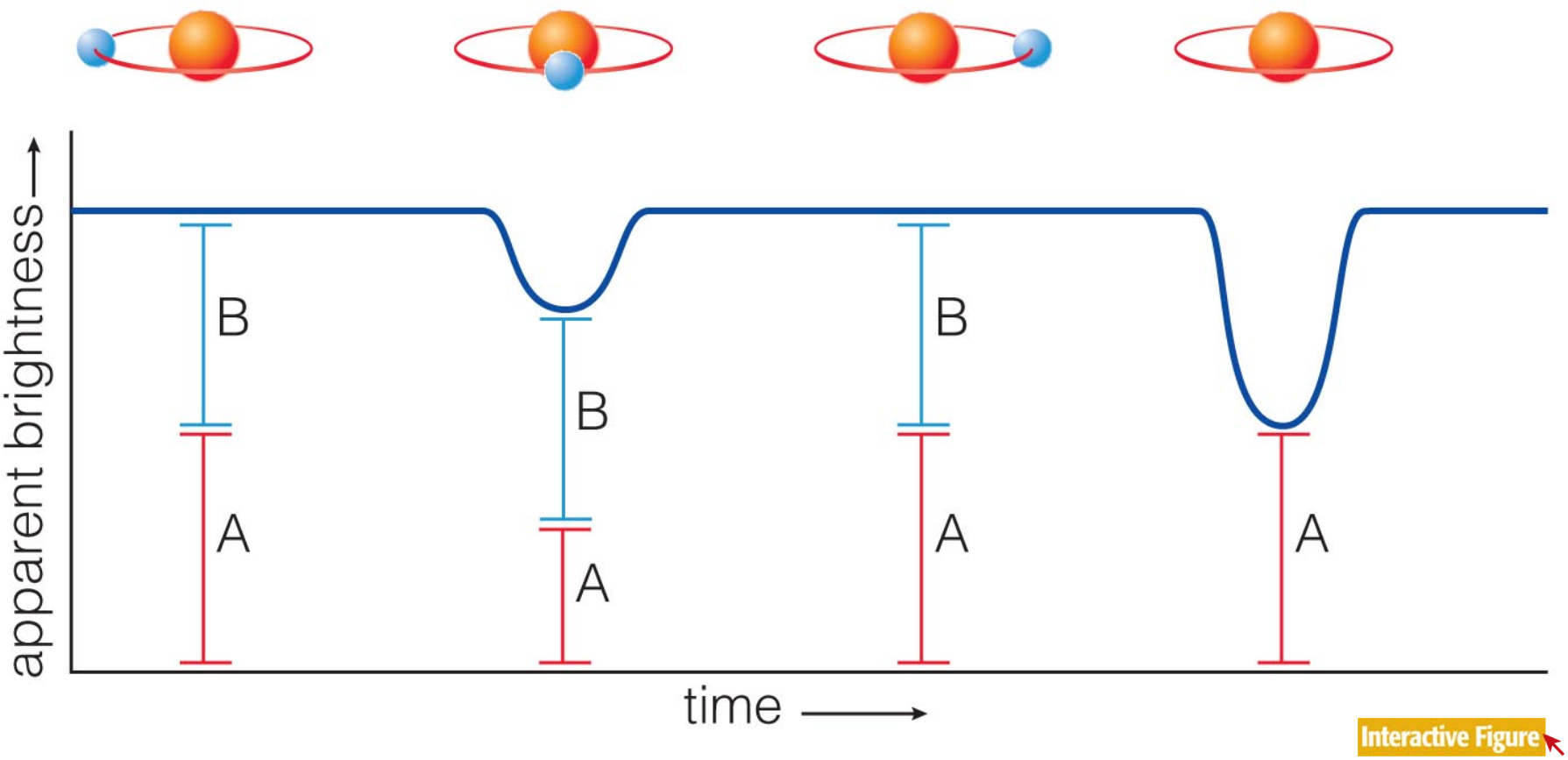

- We can measure periodic eclipses.

© 2014 Pearson Education, Inc.

Masses of Stars in Binary Systems

$$M_1 + M_2 = \frac{4\pi^2}{G}\frac{a^3}{P^2}$$

$$\frac{M_1}{M_2} = \frac{v_2}{v_1} = \frac{a_2}{a_1}$$

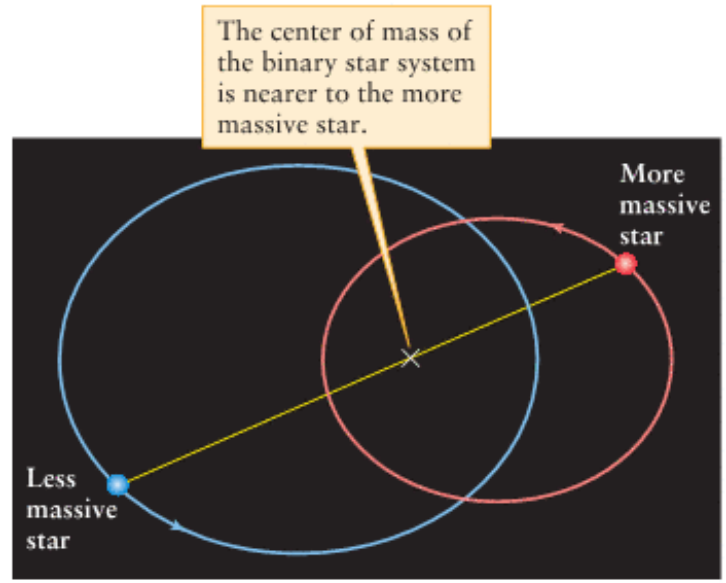

(b) A binary star system

P = period of orbit

$a = a_1 + a_2$ (a_1, a_2 are the semimajor axes of the orbits of M_1, M_2, respectively)

M_1, M_2 = masses of stars
v_1, v_2 = orbital velocities of stars

Need two out of three observables to measure mass:

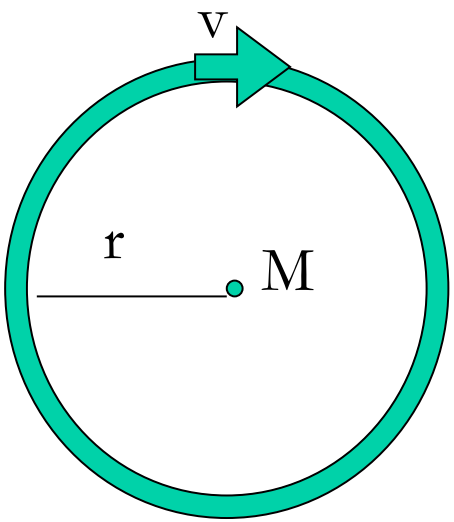

1. Orbital period (p)
2. Orbital separation (a or r = radius)
3. Orbital velocity (v)

For circular orbits, $v = 2\pi r/p$.

© 2014 Pearson Education, Inc.

Spectroscopic Binaries

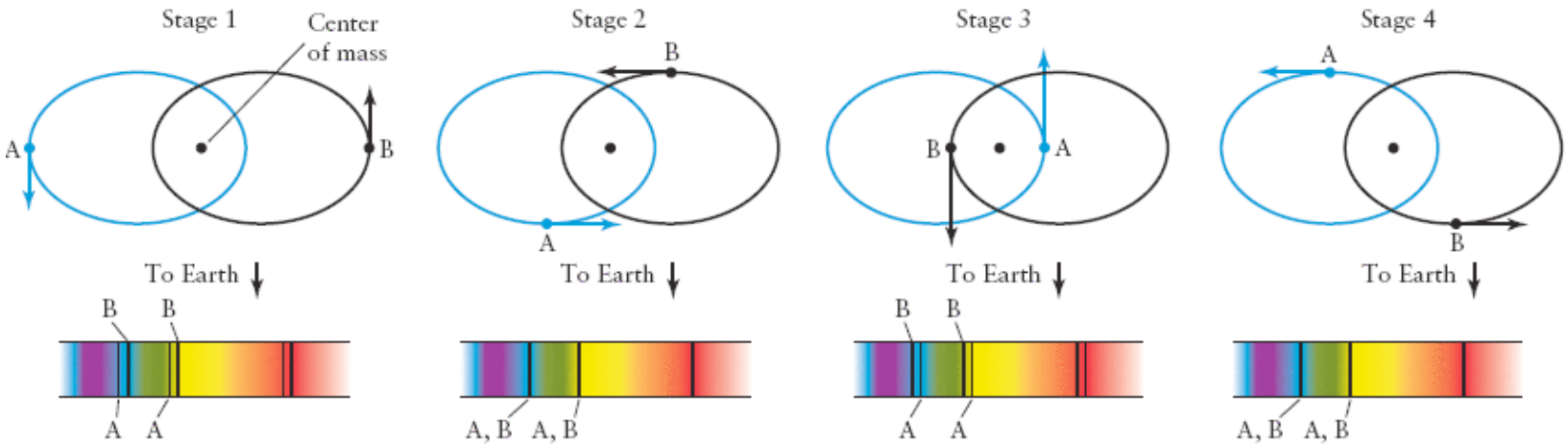

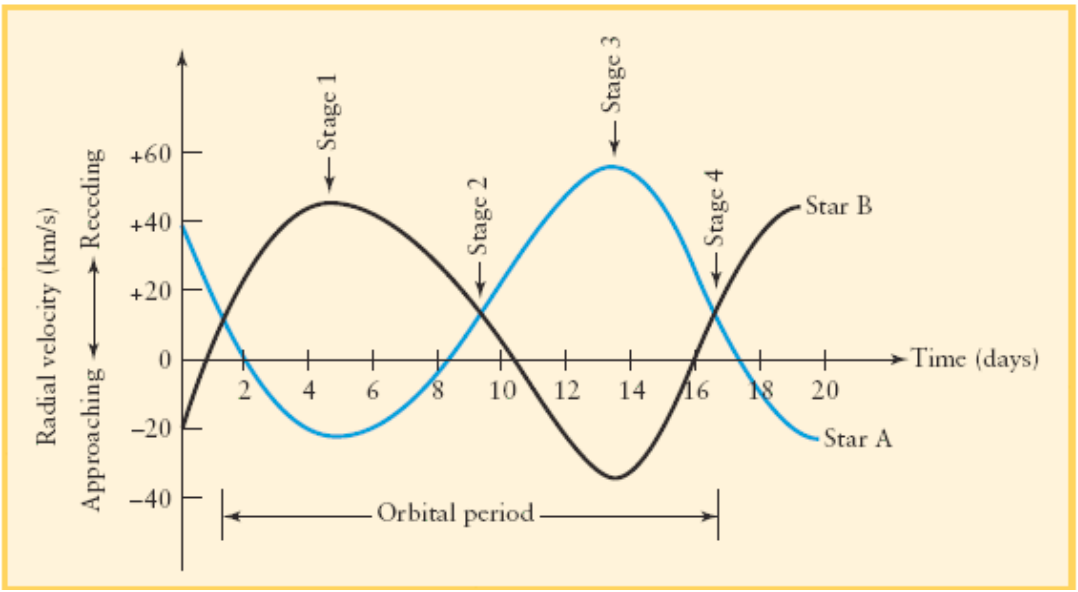

Radial Velocity Curves of Spectroscopic binary system HD 171978

What have we learned?

- **How do we measure stellar luminosities?**
  - If we measure a star's apparent brightness and distance, we can compute its luminosity with the inverse square law for light.
  - Parallax tells us distances to the nearest stars.
- **How do we measure stellar temperatures?**
  - A star's color and spectral type both reflect its temperature.

© 2014 Pearson Education, Inc.

What have we learned?

- **How do we measure stellar masses?**
  - Newton's version of Kepler's third law tells us the total mass of a binary system, if we can measure the orbital period (*p*) and average orbital separation of the system (*a*).

© 2014 Pearson Education, Inc.

15.2 Patterns Among Stars

- Our goals for learning:
  - **What is a Hertzsprung-Russell diagram?**
  - **What is the significance of the main sequence?**
  - **What are giants, supergiants, and white dwarfs?**
  - **Why do the properties of some stars vary?**

© 2014 Pearson Education, Inc.

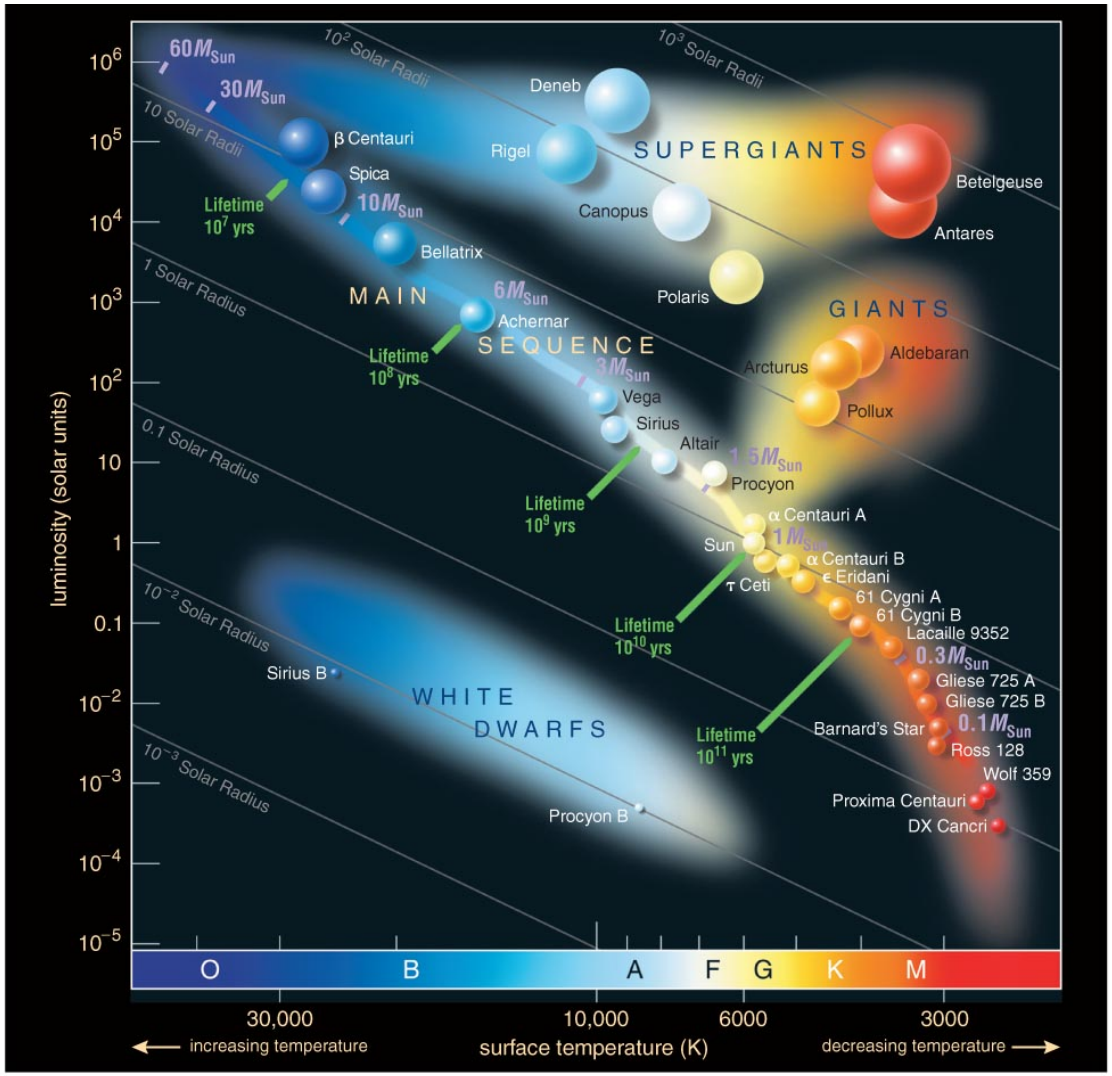

Luminosity

Temperature

- An H-R diagram plots the luminosity and temperature of stars.

© 2014 Pearson Education, Inc.

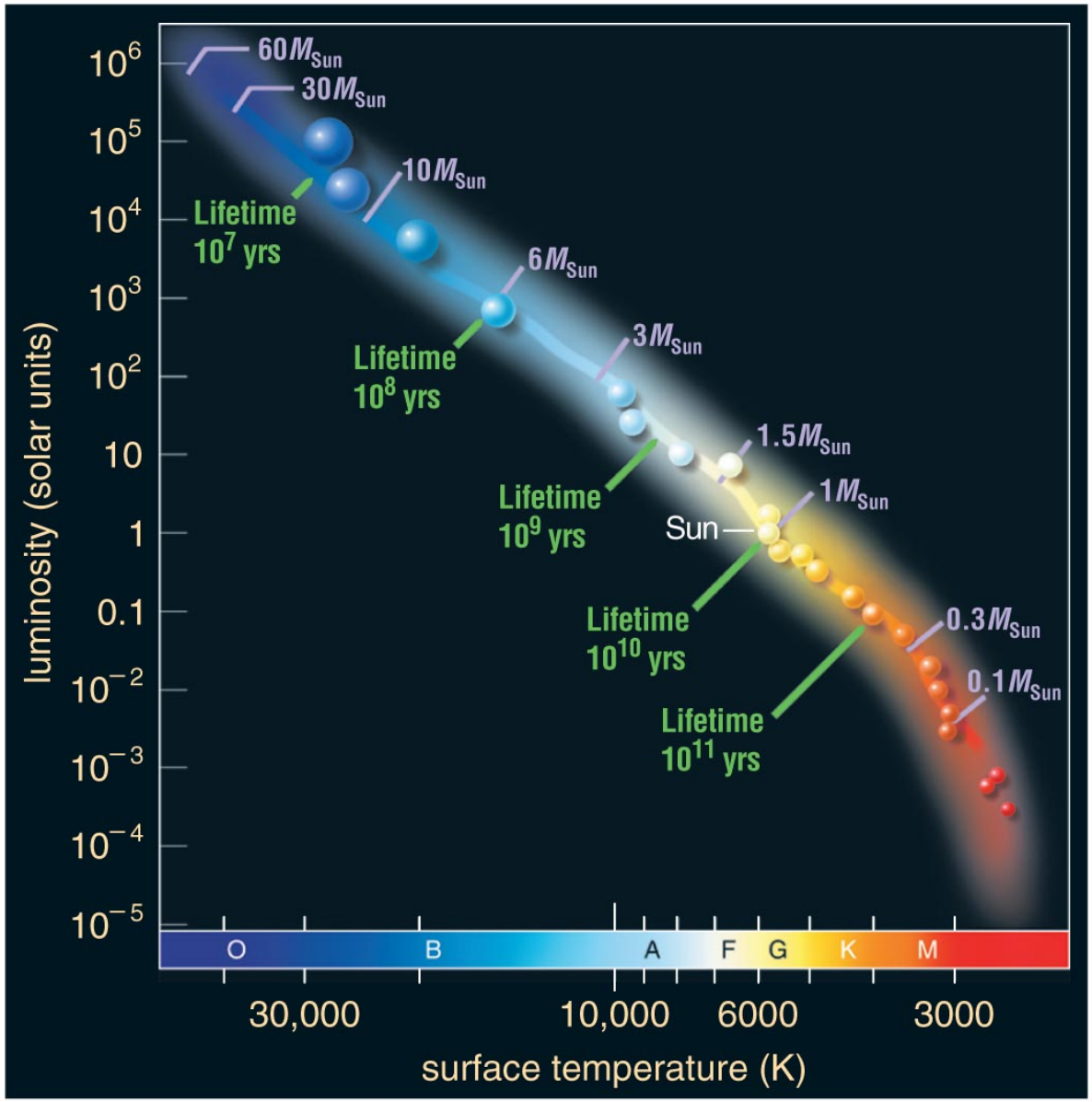

- Most stars fall somewhere on the ***main sequence*** of the H-R diagram.

© 2014 Pearson Education, Inc.

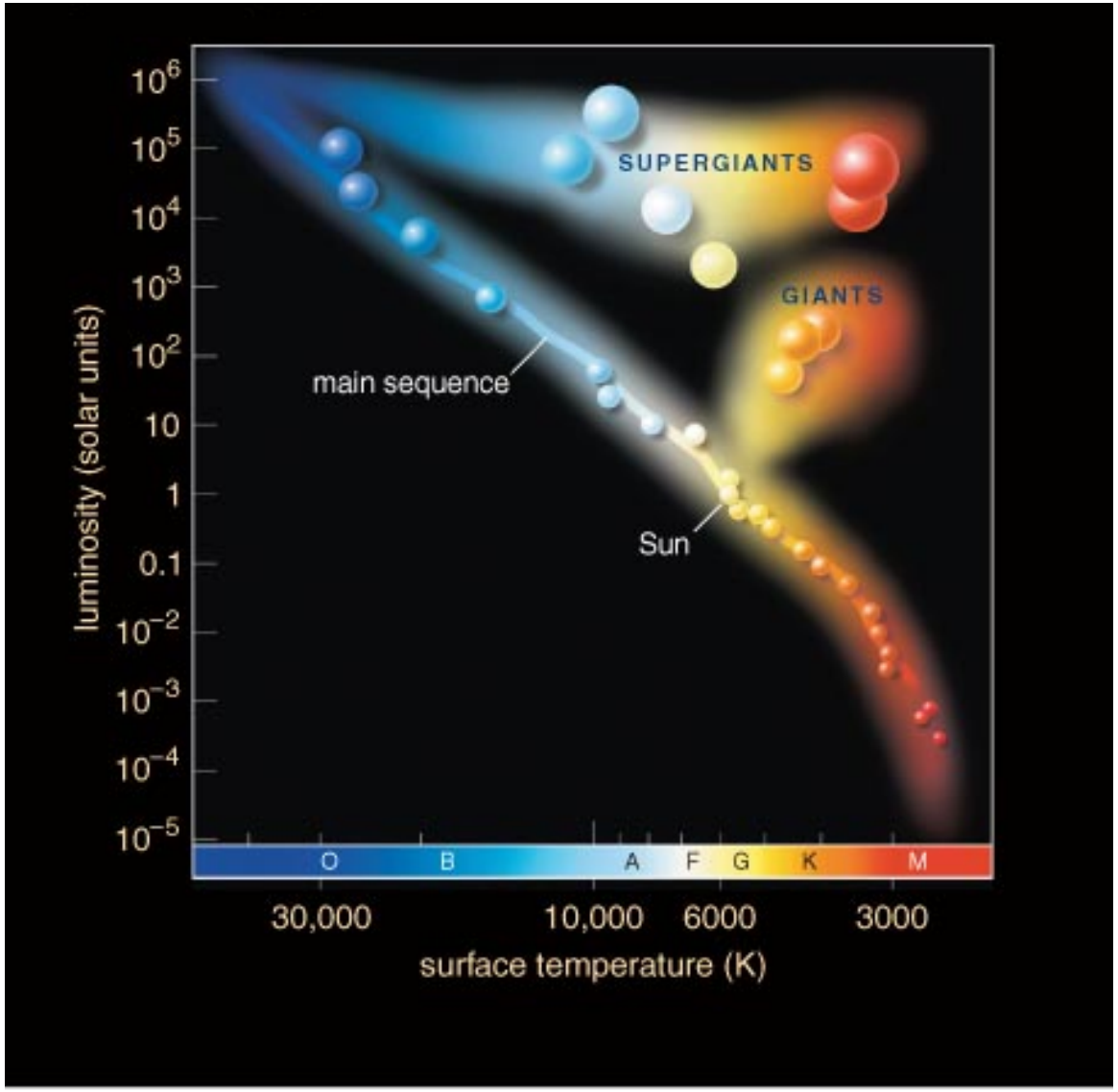

- Stars with lower *T* and higher *L* than main-sequence stars have larger radii. These stars are called ***giants*** and ***supergiants***.

© 2014 Pearson Education, Inc.

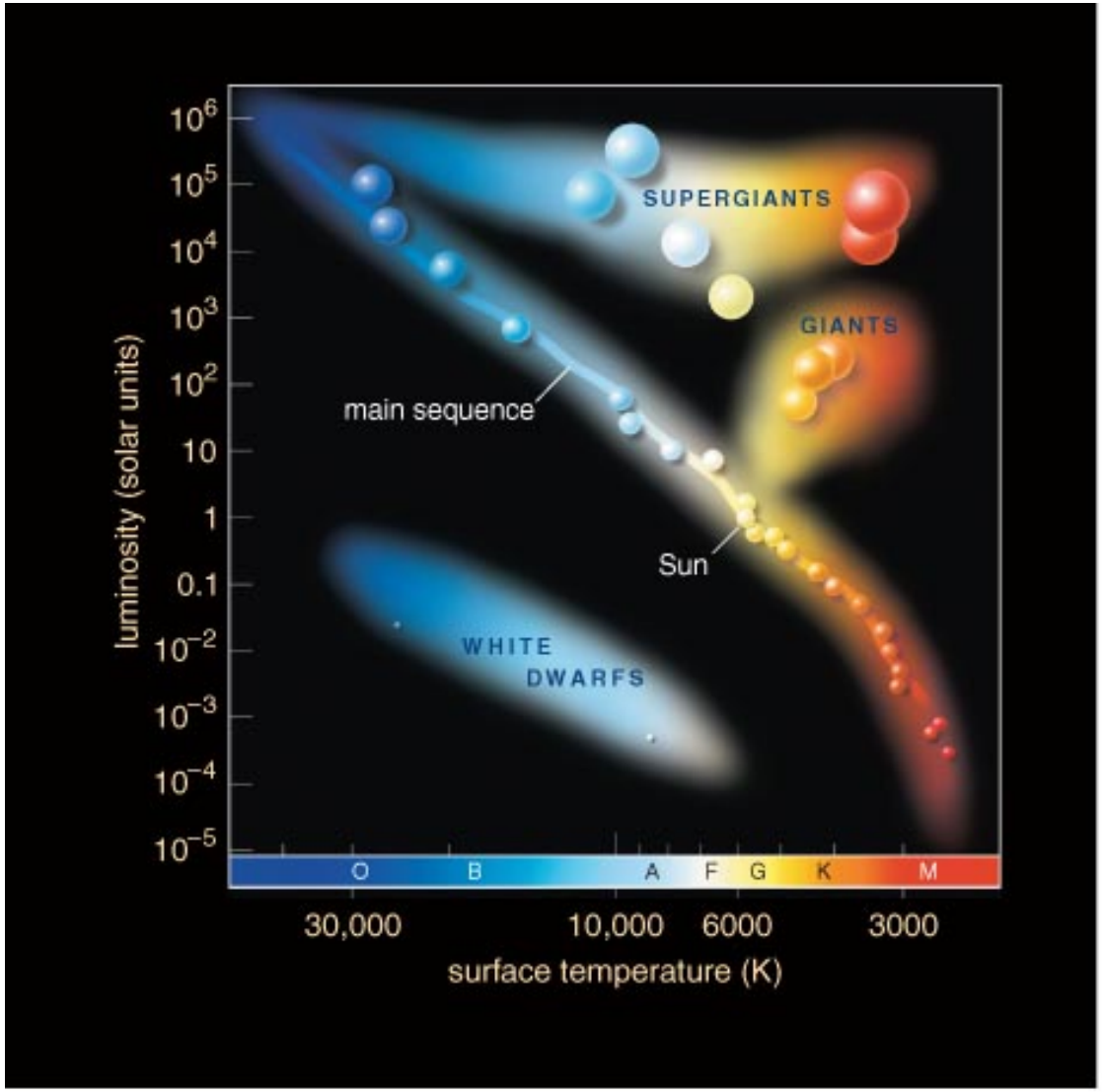

- Stars with higher *T* and lower *L* than main-sequence stars have smaller radii. These stars are called ***white dwarfs***.

© 2014 Pearson Education, Inc.

Categories of Stars

Main-sequence stars: hydrogen fusion is taking place in their cores. About 90% of the stars (including the Sun) in the night sky lie along the main sequence.

Giant stars: luminosities of 100–1000 $L_\odot$ and temperatures of 3000–6000 K. Red giants have T : 3000–5000 K.

Supergiant stars: considerably bigger and brighter than typical red giants, with radii of up to 1000 $R_\odot$.

White Dwarfs: A low-mass star that has exhausted all its thermonuclear fuel and contracted to a size roughly equal to the size of the Earth (*has-been star*).

Brown Dwarfs: Starlike (~Jupiter-size, $M < 0.08M_\odot$) objects that are not massive enough to sustain hydrogen fusion in their core (*never-will-be star*).

Absorption Line Widths of Stars

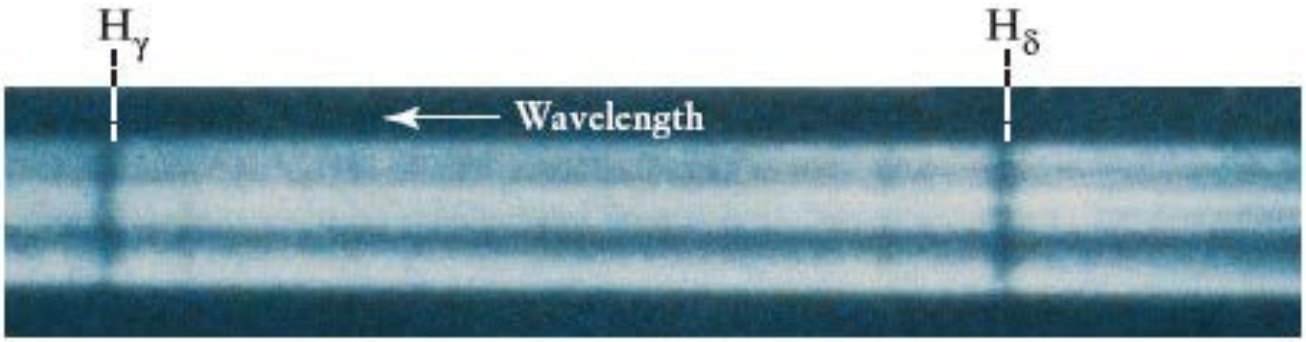

(a)

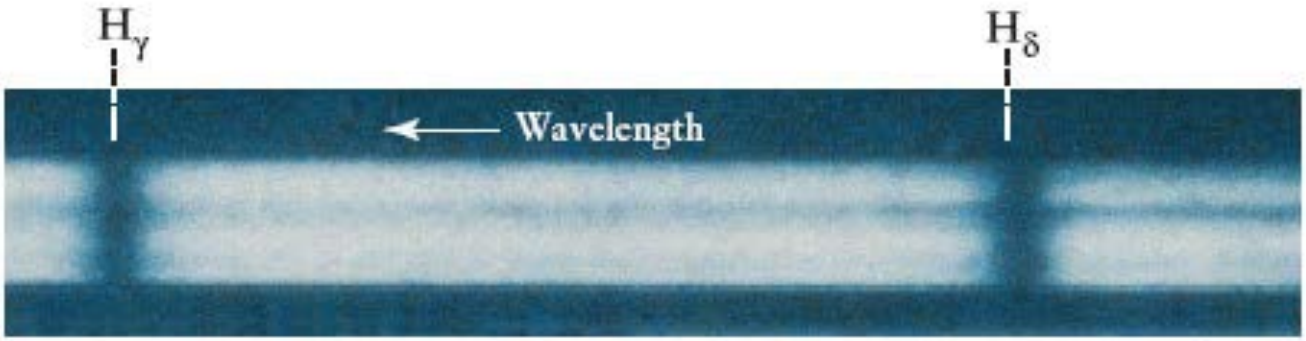

A supergiant star has a low-density, low-pressure atmosphere: its spectrum has narrow absorption lines

(b) A main-sequence star has a denser, higher-pressure atmosphere: its spectrum has broad absorption lines

Absorption Line Widths of Stars

The widths of the absorption lines in stellar spectra depends on the density and pressure of the gas causing the absorption.

The widths of the absorption lines (especially the H lines) indicate the category (ie. main sequence, giant, supergiant) the star belongs to.

In the 1930s W. W. Morgan and P. C. Keenan of the Yerkes Observatory of the University of Chicago classified stars into **luminosity classes** depending on the widths of their lines.

Luminosity Classes: V (Main sequence), IV (Subgiant), III (Giant), II (Bright giant), Ib(Less luminous supergiant) and Ia(Most Luminous supergiant)

Stellar Luminosity Classes

- A star's full classification includes spectral type (line identities) and luminosity class (line shapes, related to the size of the star):

  I - supergiant
  II - bright giant
  III - giant
  IV - subgiant
  V - main sequence

  Examples: Sun - G2 V
  Sirius - A1 V
  Proxima Centauri - M5.5 V
  Betelgeuse - M2 I

© 2014 Pearson Education, Inc.

Stellar Spectral Type and Luminosity Class

Combining the **spectral type** (which gives the stars temperature) with the **luminosity class** (which indicates on what branch of the H-R diagram the star lies one can estimate the stars luminosity.

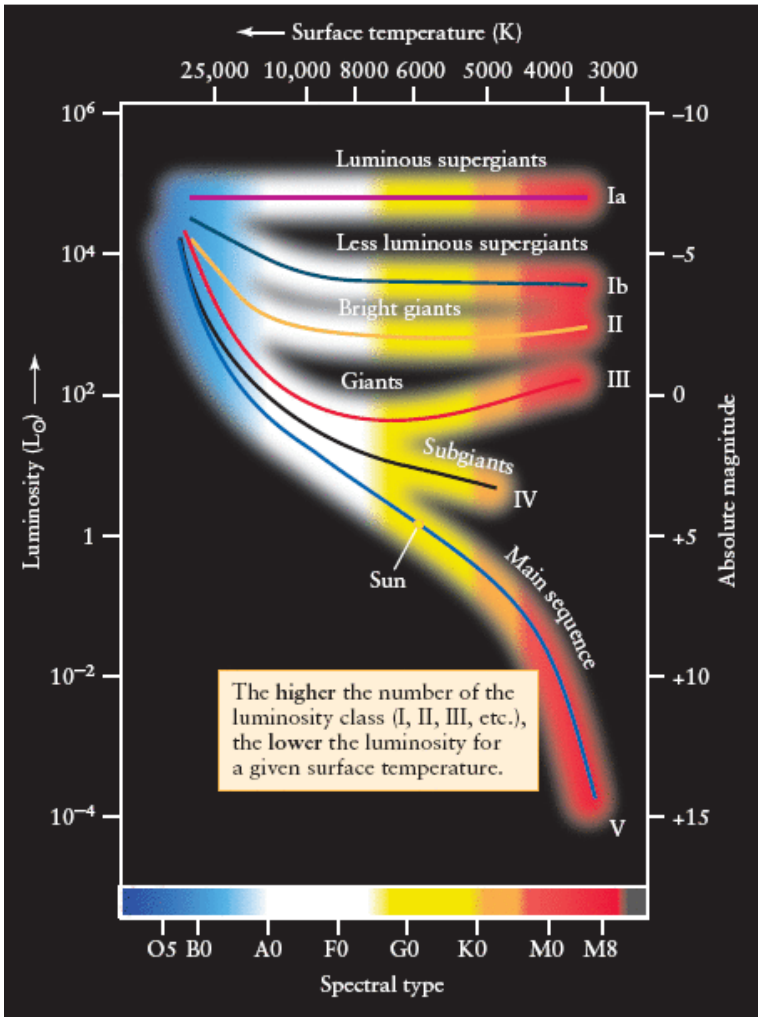

Examples: What is the luminosity of

-a G2 V star ?
-a M0 II star ?
-a B0 Ia star ?

H-R diagram with Luminosity Classes..

Luminosity ⟶

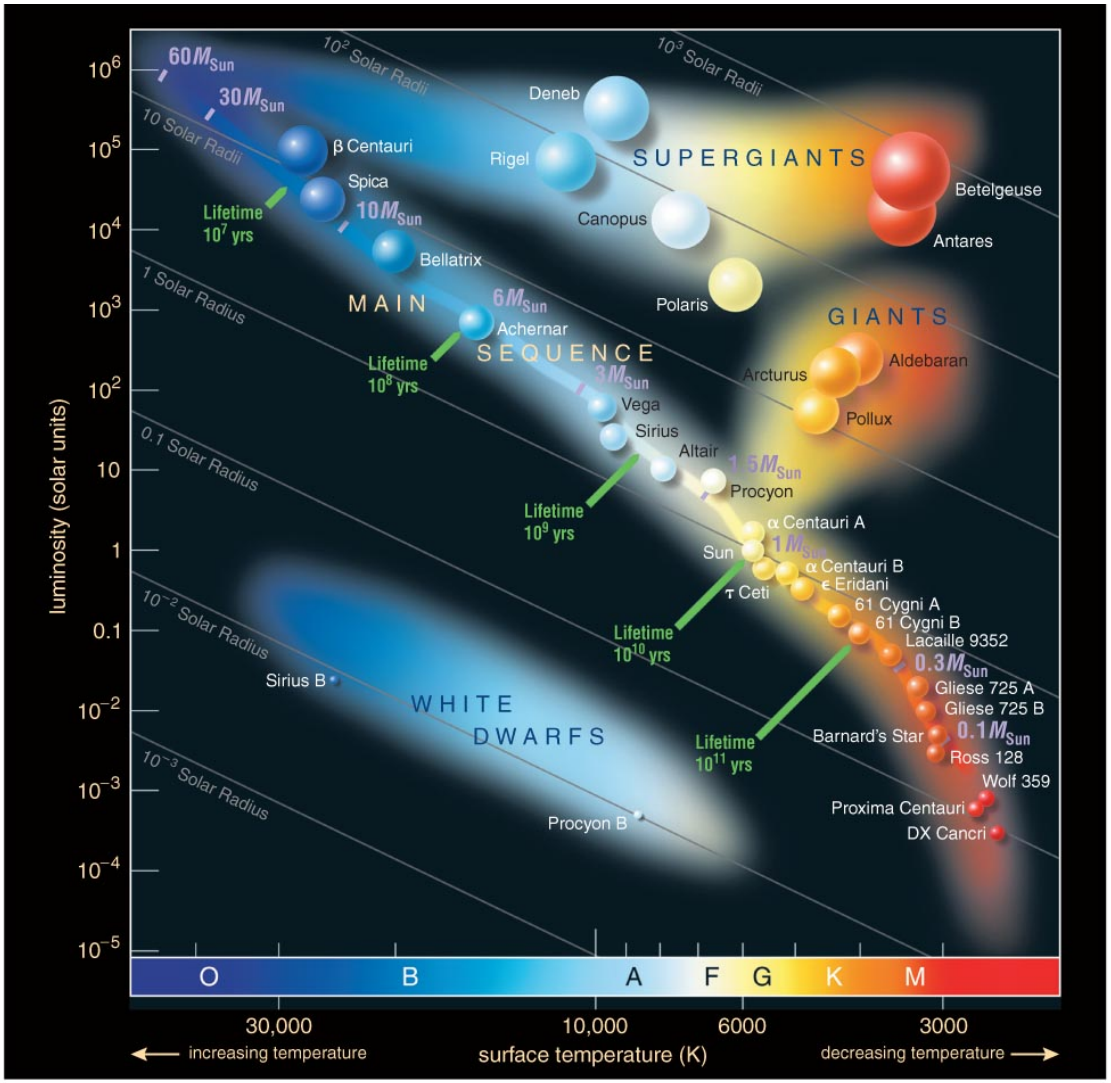

⟵ Temperature

- H-R diagram depicts:

  Temperature

  Luminosity

  Luminosity Class

  Radius

Luminosity

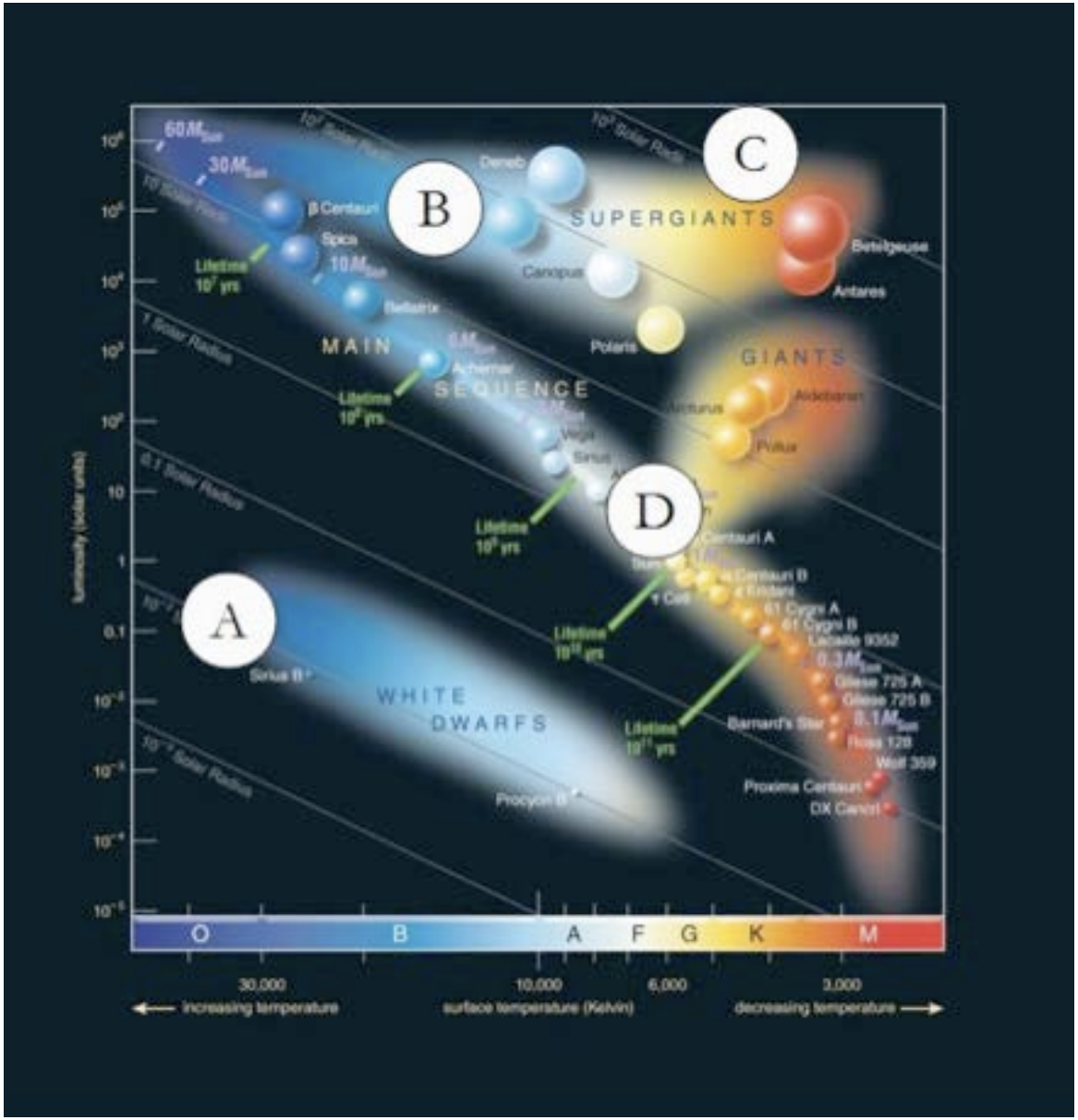

Temperature

- Which star is the hottest?

© 2014 Pearson Education, Inc.

Luminosity

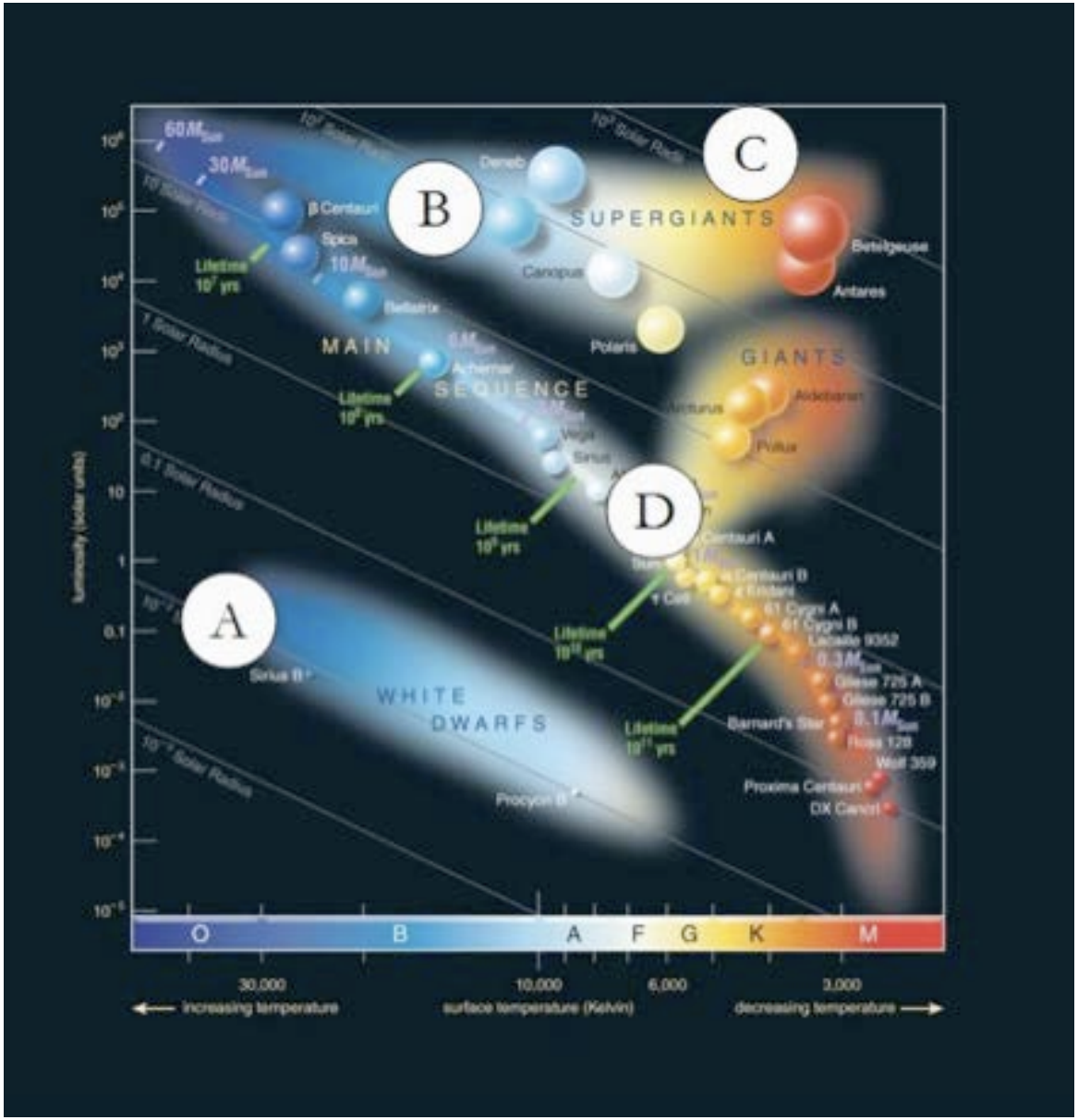

Temperature

- Which star is the hottest?

A

© 2014 Pearson Education, Inc.

Luminosity

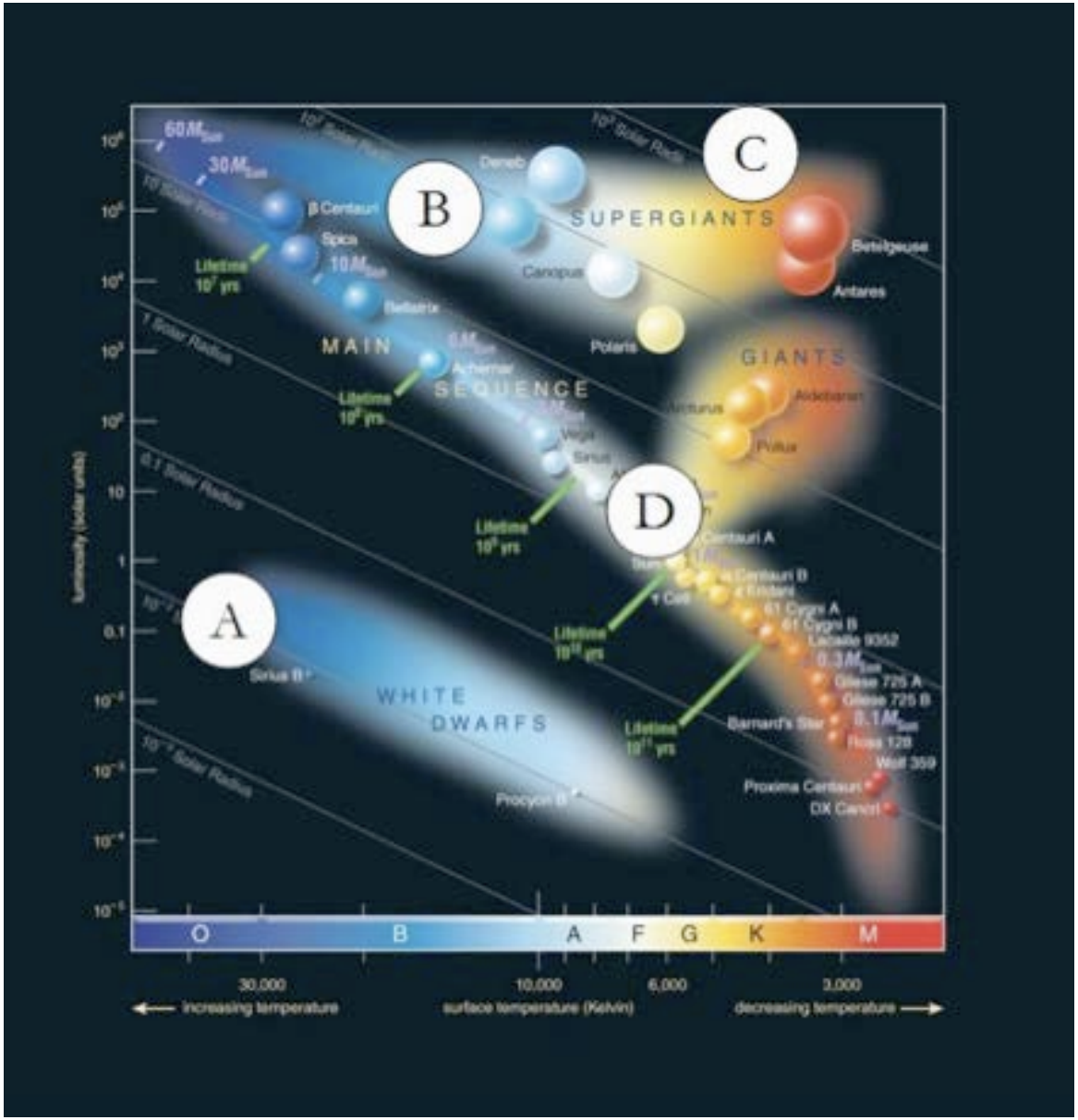

Temperature

- Which star is the most luminous?

© 2014 Pearson Education, Inc.

Luminosity

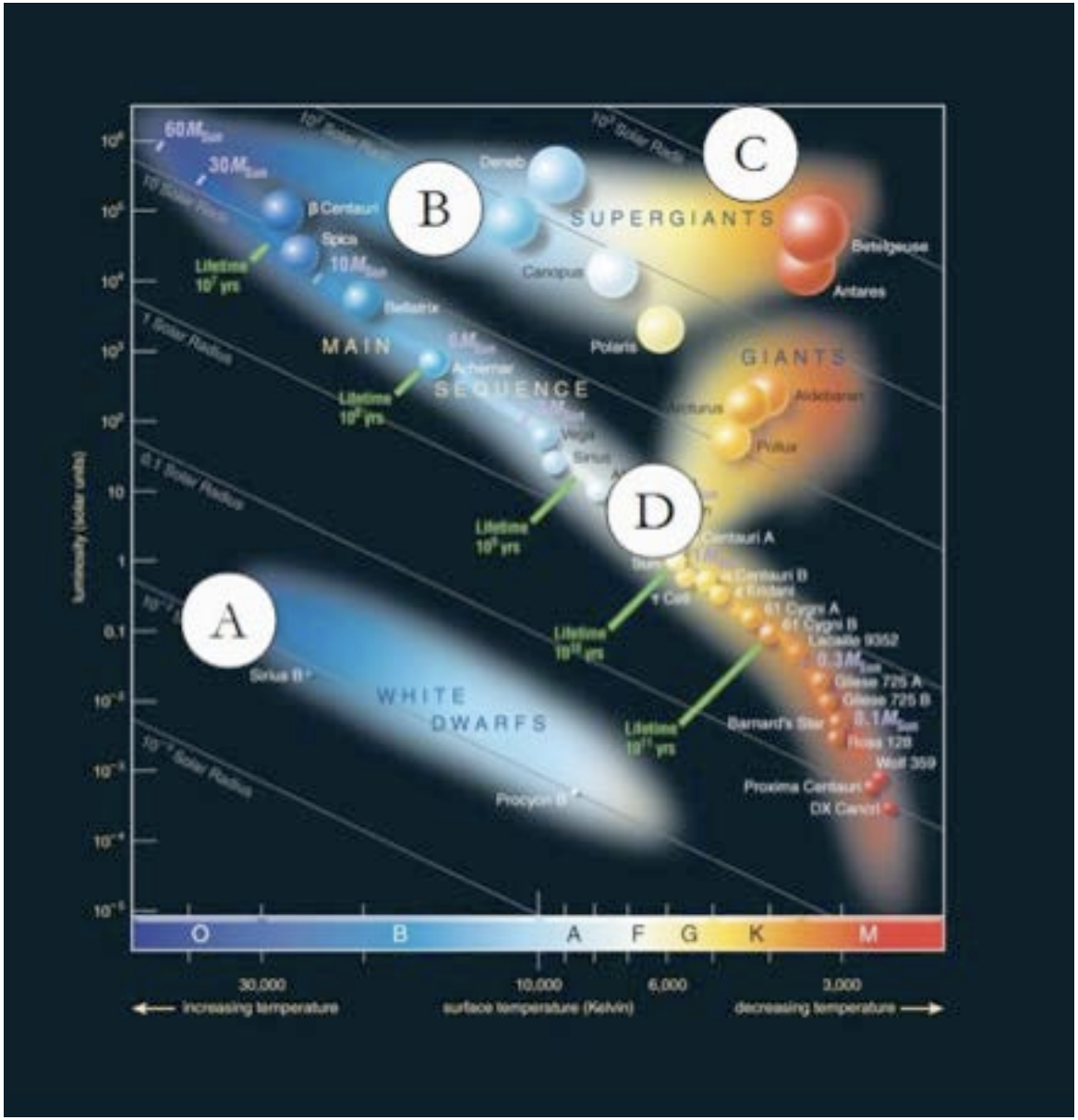

Temperature

- Which star is the most luminous?

C

© 2014 Pearson Education, Inc.

Luminosity

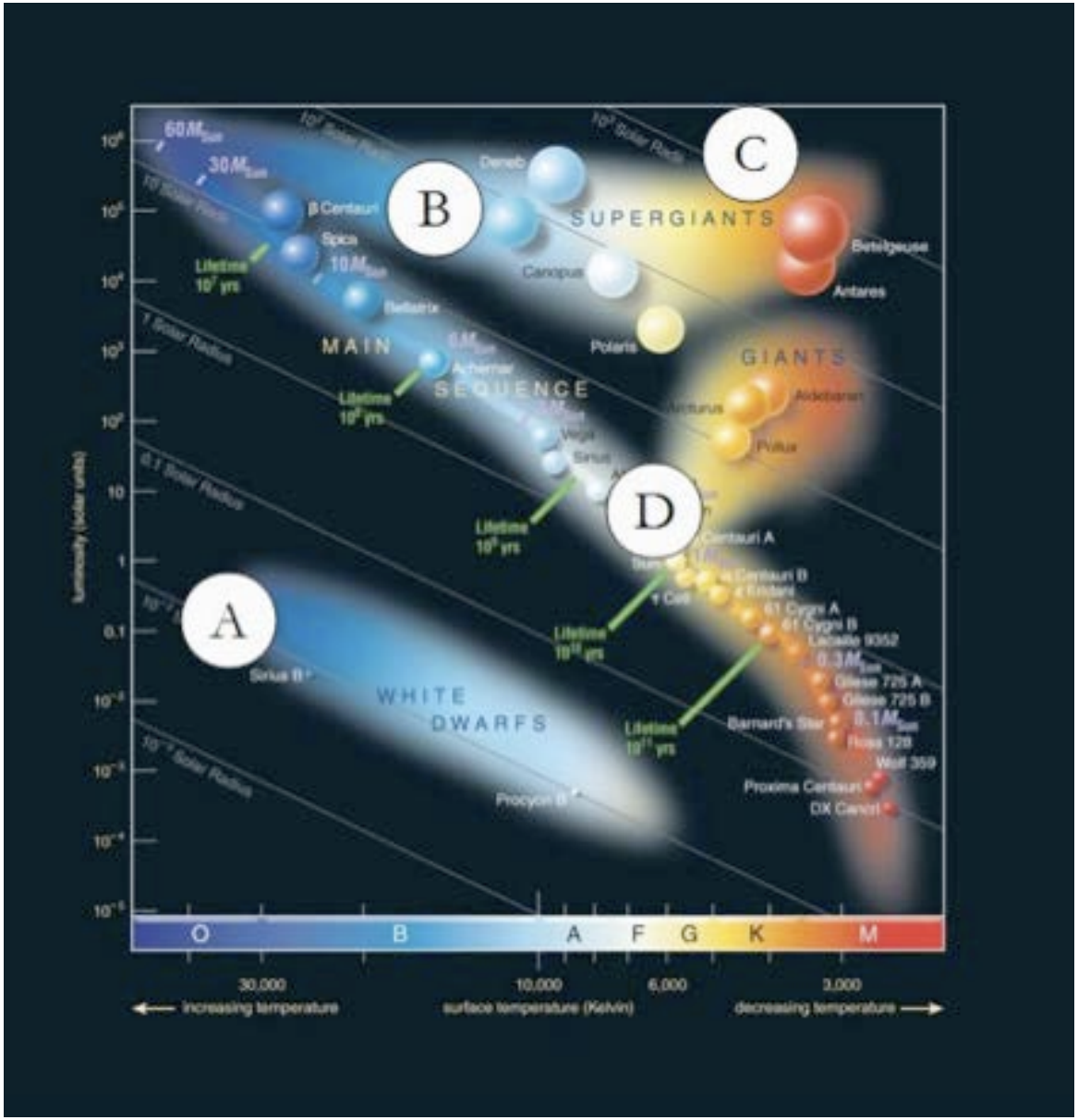

Temperature

- Which star is a main-sequence star?

© 2014 Pearson Education, Inc.

Luminosity

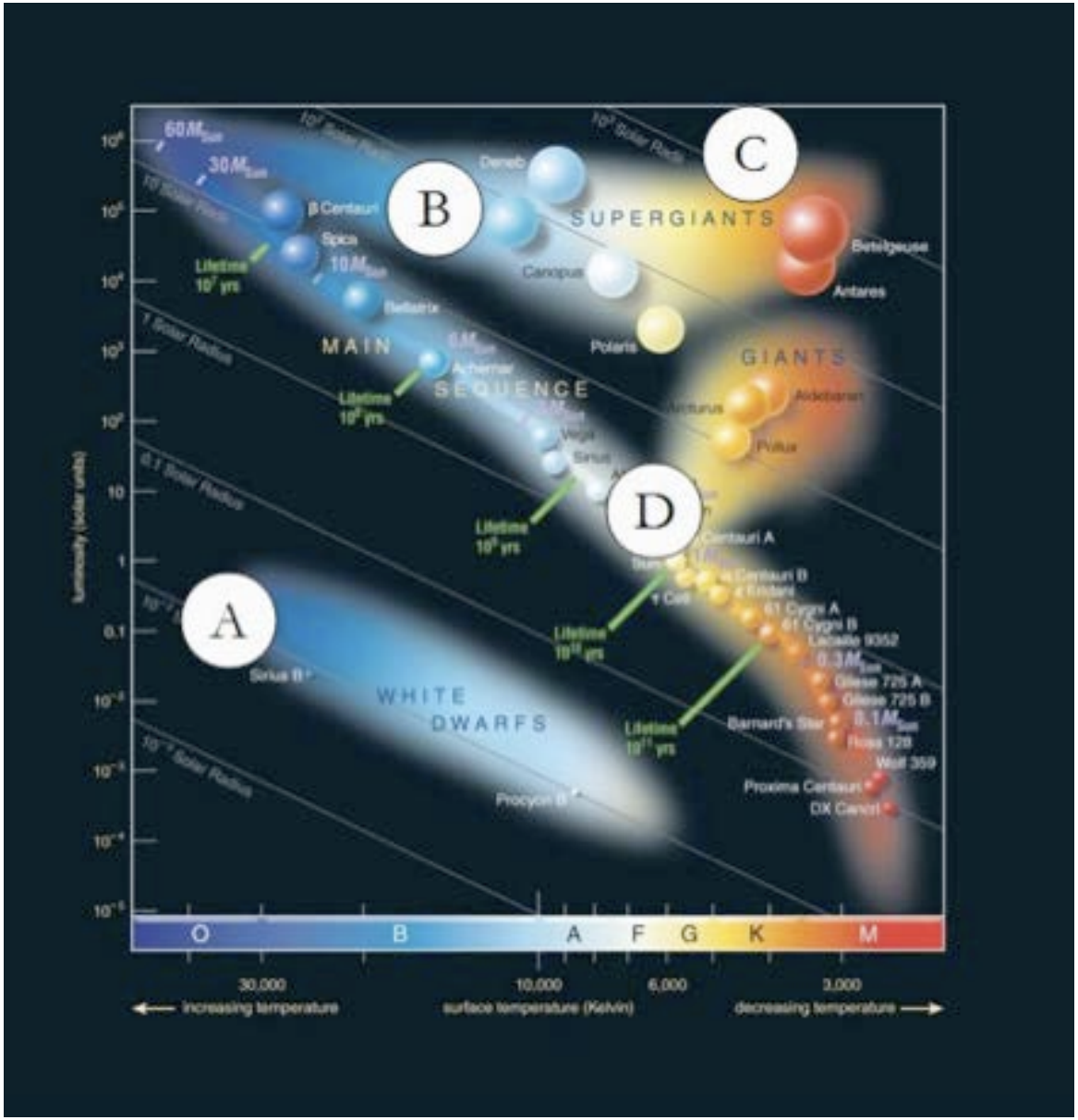

Temperature

- Which star is a main-sequence star?

D

© 2014 Pearson Education, Inc.

Luminosity

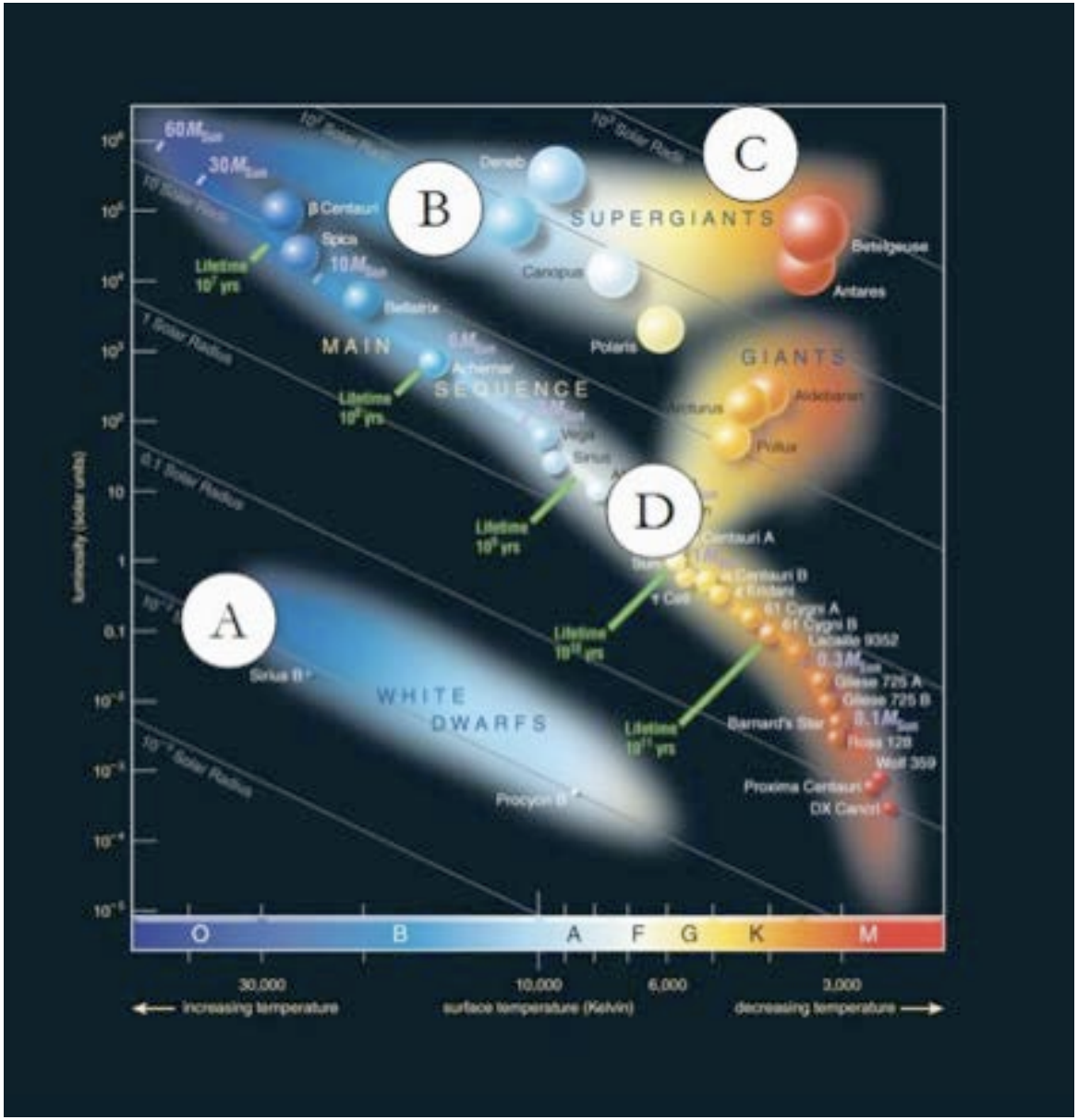

Temperature

- Which star has the largest radius?

© 2014 Pearson Education, Inc.

Luminosity

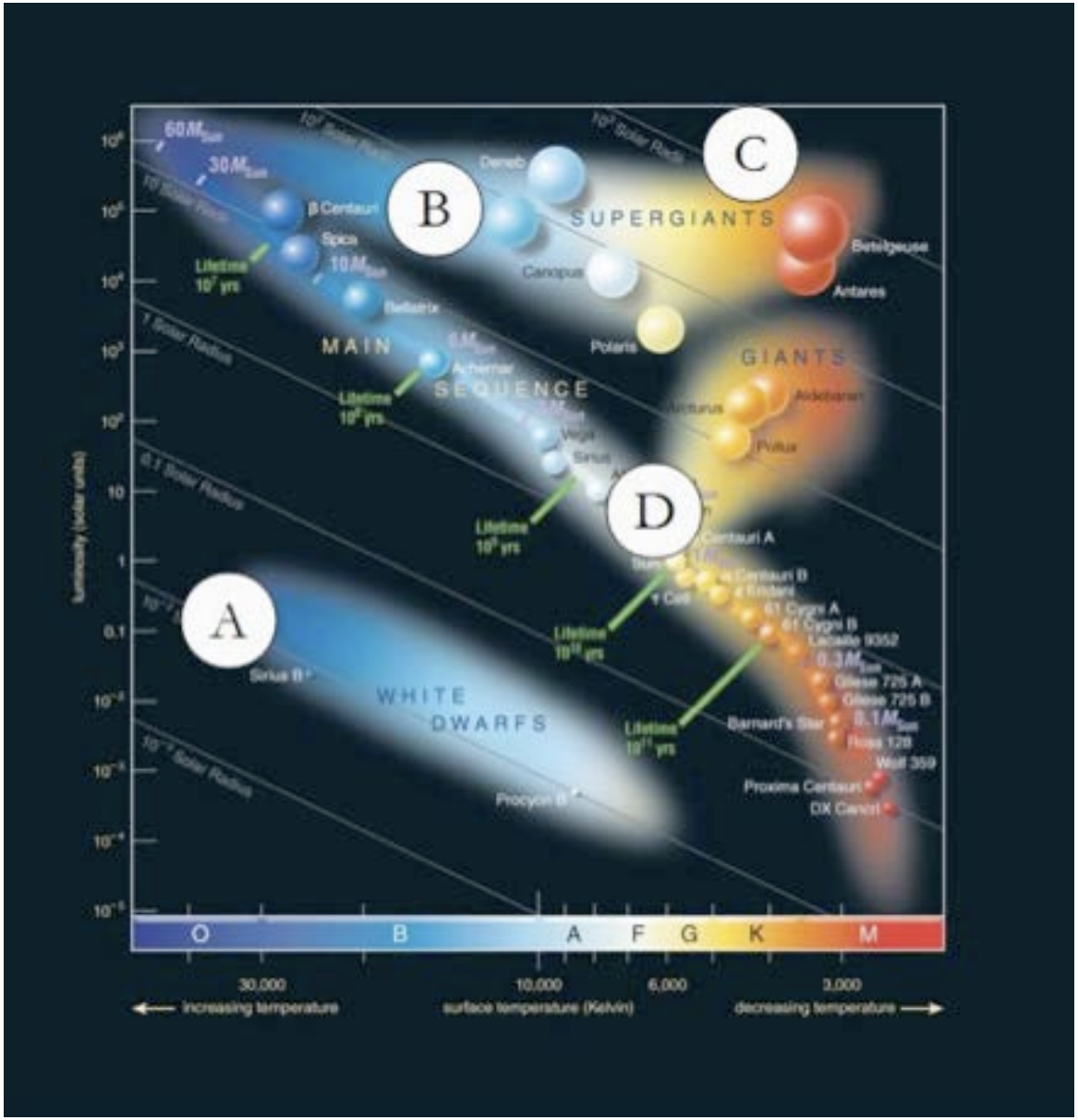

Temperature

- Which star has the largest radius?

C

© 2014 Pearson Education, Inc.

What is the significance of the main sequence?

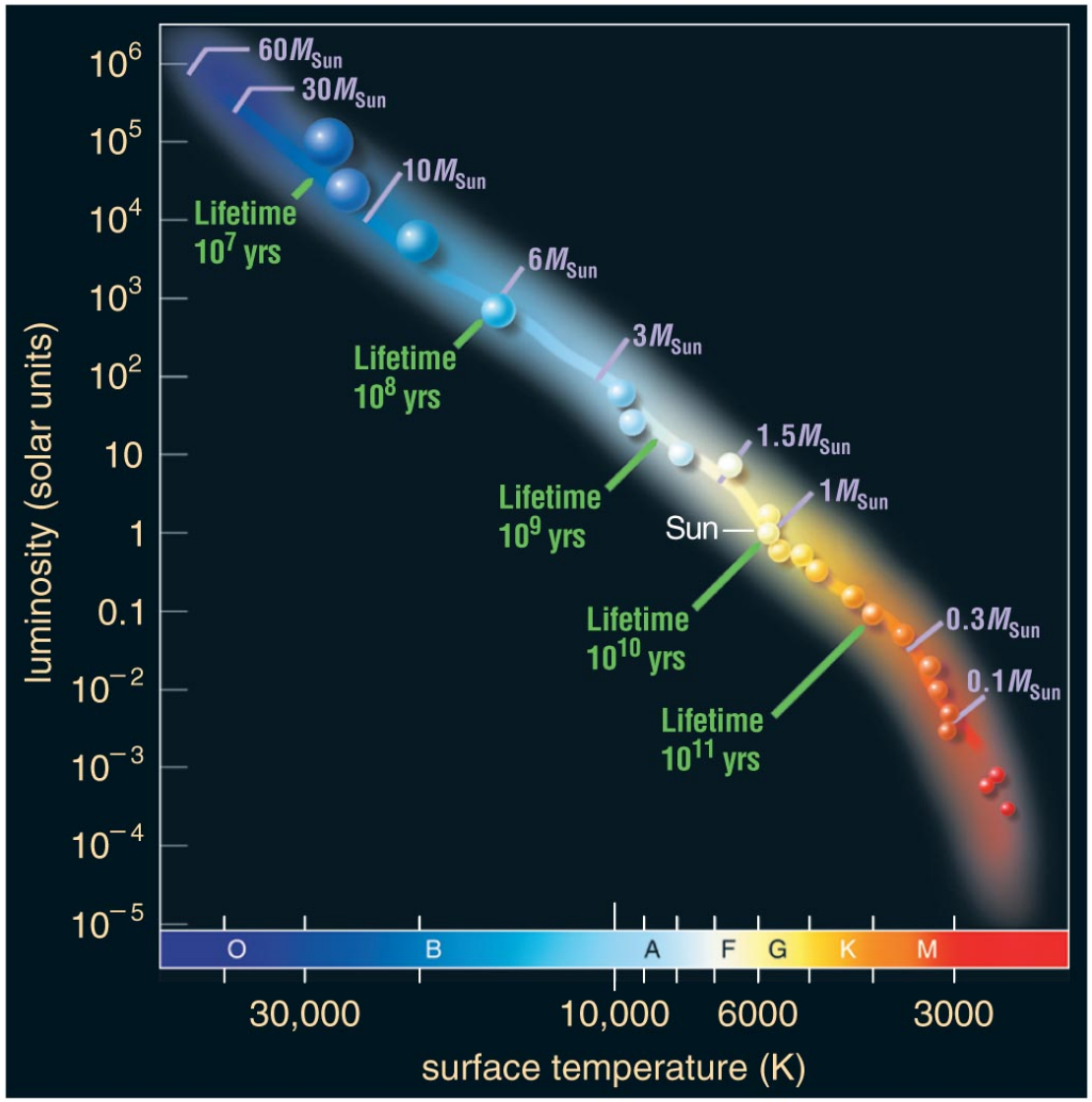

© 2014 Pearson Education, Inc.

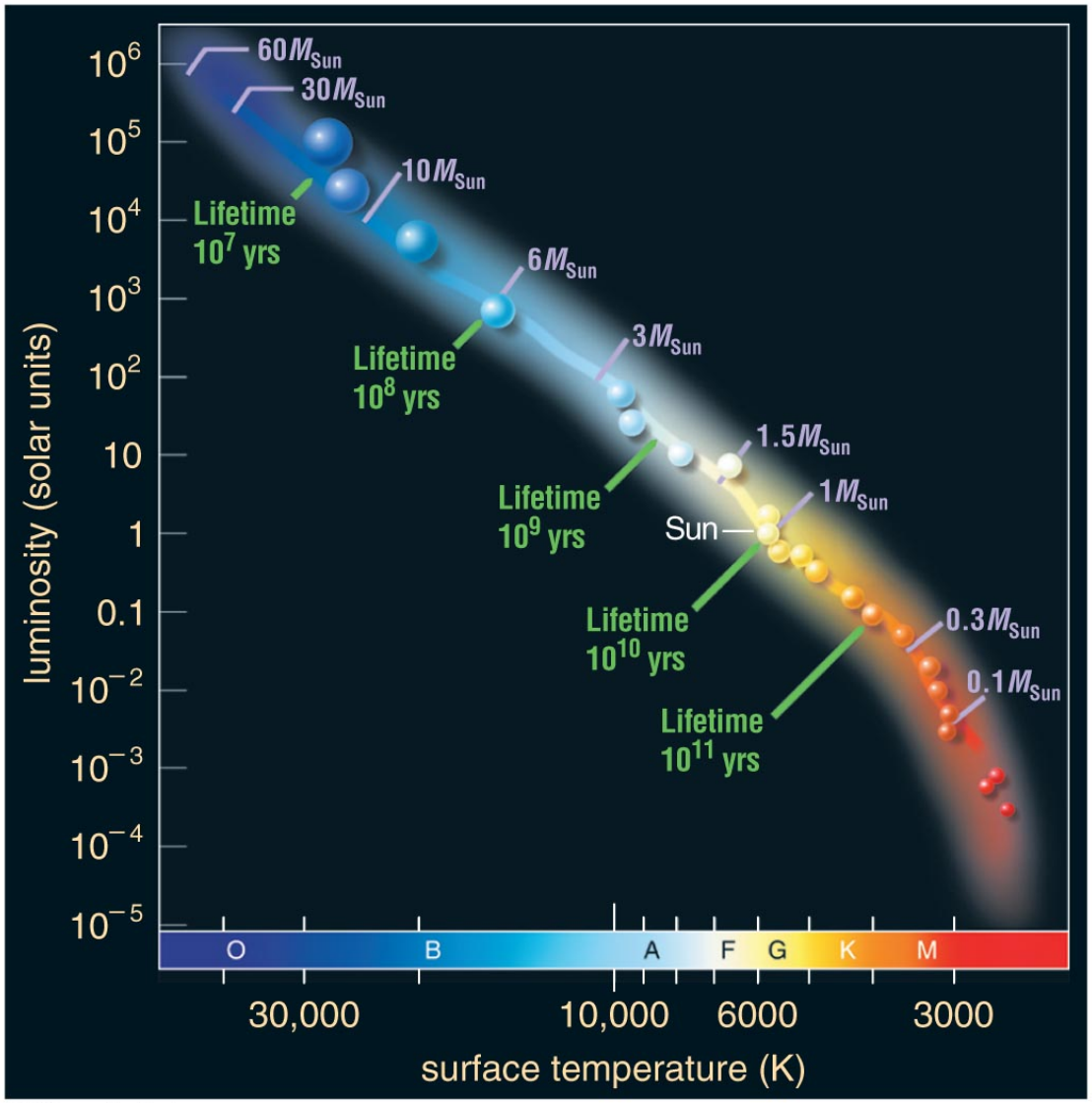

- ***Main-sequence stars*** are fusing hydrogen into helium in their cores like the Sun.
- Luminous main-sequence stars are hot (blue).
- Less luminous ones are cooler (yellow or red).

© 2014 Pearson Education, Inc.

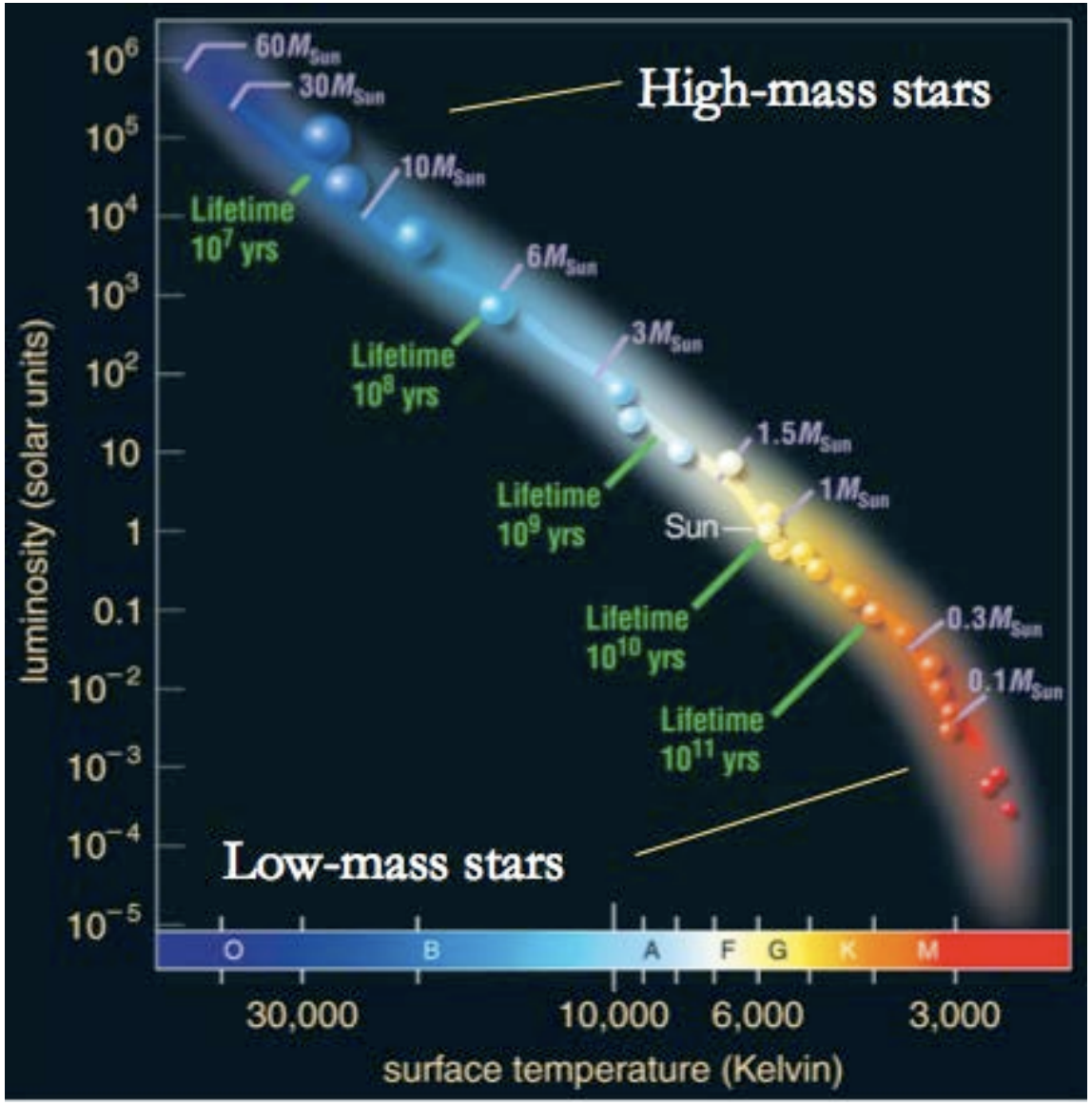

- Mass measurements of main-sequence stars show that the hot, blue stars are much more massive than the cool, red ones.

© 2014 Pearson Education, Inc.

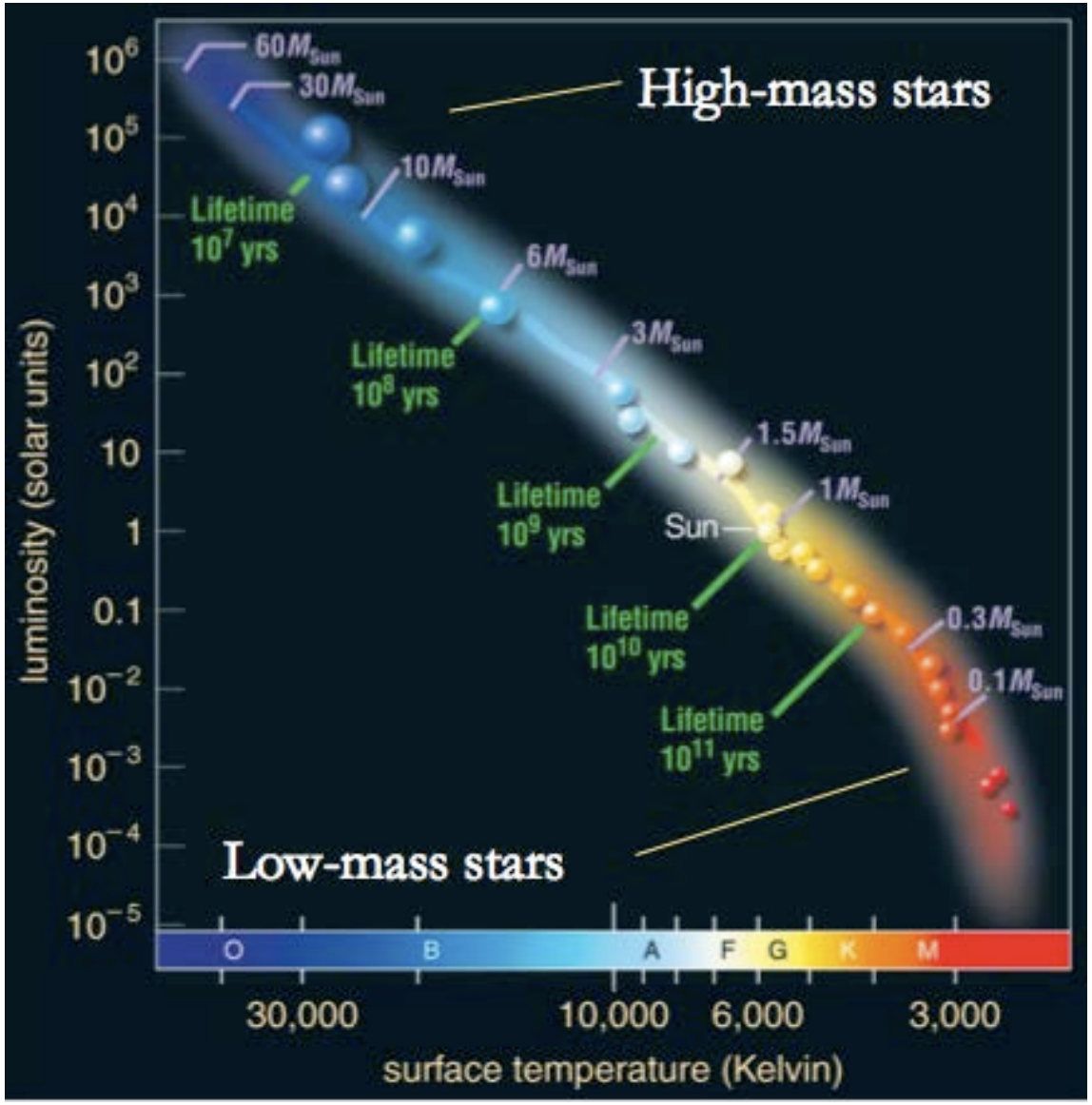

- The mass of a normal, hydrogen-burning star determines its luminosity and spectral type.

© 2014 Pearson Education, Inc.

Mass-Luminosity Relation for Main Sequence Stars

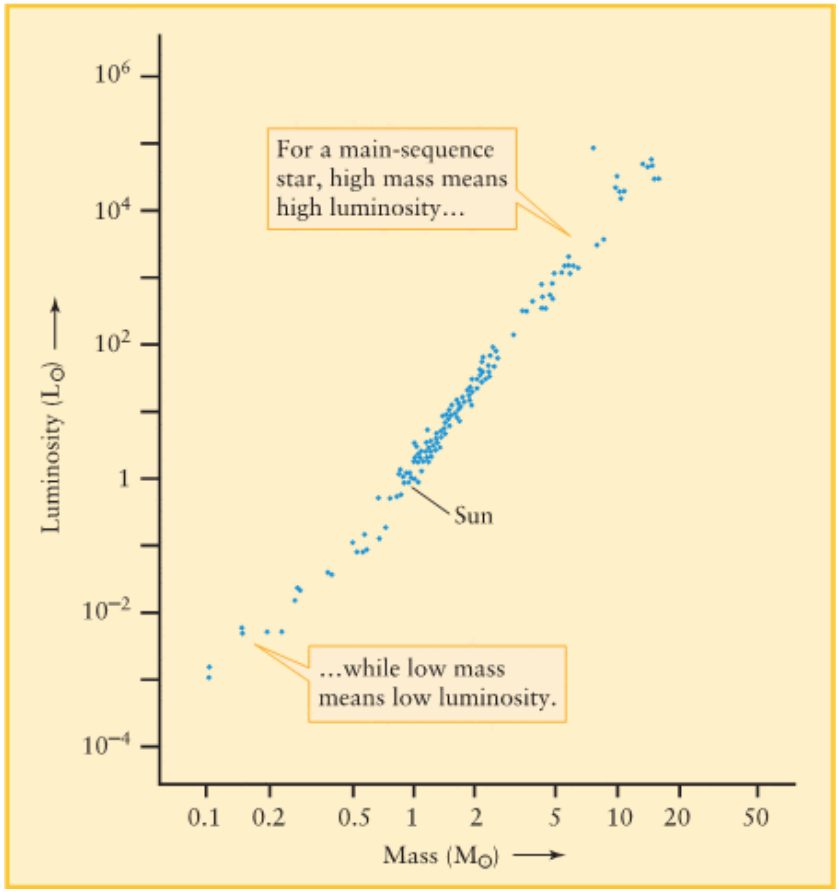

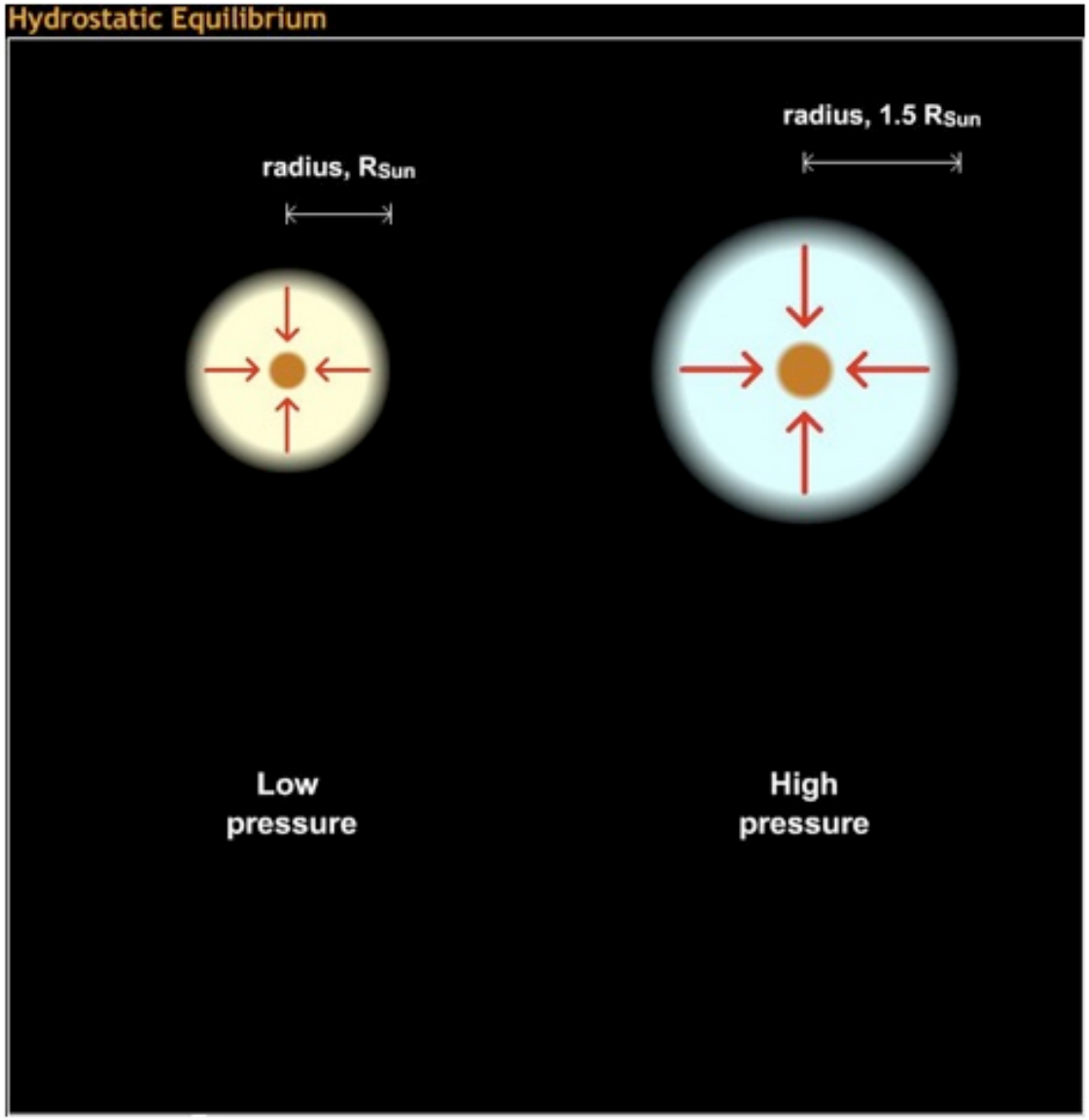

Explaining the M-L correlation: The more massive a star the larger the pressure, density and temperature in its core in order to balance gravity. This leads to a larger fusion reaction rate and thus a larger luminosity.

- Core pressure and temperature of a higher-mass star need to be larger in order to balance gravity.
- Higher core temperature boosts fusion rate, leading to larger luminosity.

© 2014 Pearson Education, Inc.

Stellar Properties Review

- ***Luminosity:*** from brightness and distance

  (0.08M_{Sun}) $10^{-4}L_{\text{Sun}}$–$10^{6}L_{\text{Sun}}$ **(100M_{Sun})**

- ***Temperature:*** from color and spectral type

  (0.08M_{Sun}) 3000 K–50,000 K **(100M_{Sun})**

- ***Mass:*** from period (*p*) and average separation (*a*) of binary star orbit

  $0.08M_{\text{Sun}}$–$100M_{\text{Sun}}$

© 2014 Pearson Education, Inc.

Mass and Lifetime

- ***Sun's life expectancy ~*** 12 billion years

How long will a star remain on the main sequence?

$E = fMc^2$, where f is the fraction of the star's mass that's converted into energy

$$L = \frac{E}{t} \Rightarrow t = \frac{E}{L} = \frac{fMc^2}{L} \propto \frac{M}{M^{3.5}} = \frac{1}{M^{2.5}}$$

$$t_{star} = t_{solar}\left(\frac{M_{solar}}{M_{star}}\right)^{2.5}, \quad t_{solar} = 1.2 \times 10^{10} \text{years}$$

Main-Sequence Star Summary

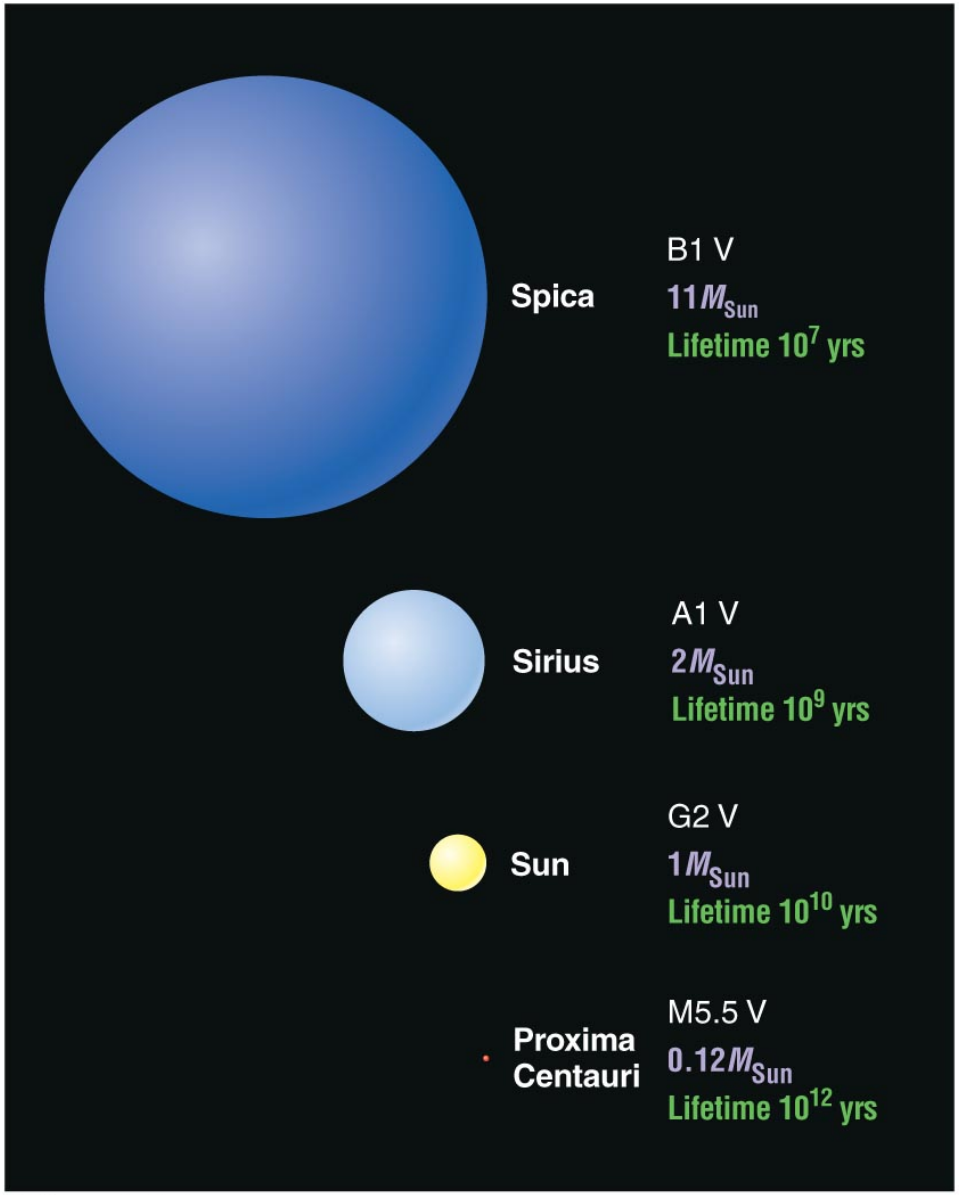

High-Mass Star:

- High luminosity
- Short-lived
- Larger radius
- Blue

Low-Mass Star:

- Low luminosity
- Long-lived
- Small radius
- Red

© 2014 Pearson Education, Inc.

What are giants, supergiants, and white dwarfs?

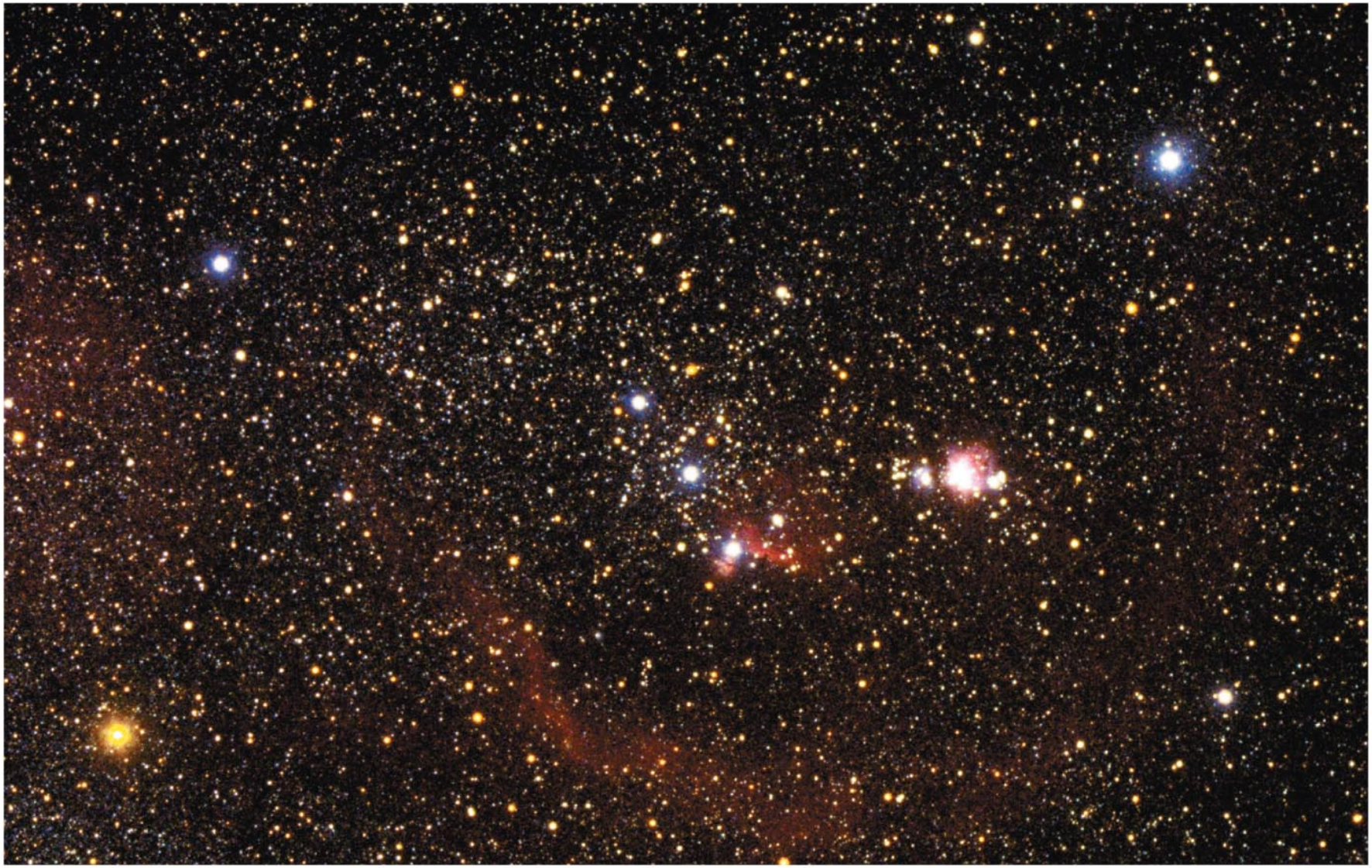

© 2014 Pearson Education, Inc.

Sizes of Giants and Supergiants

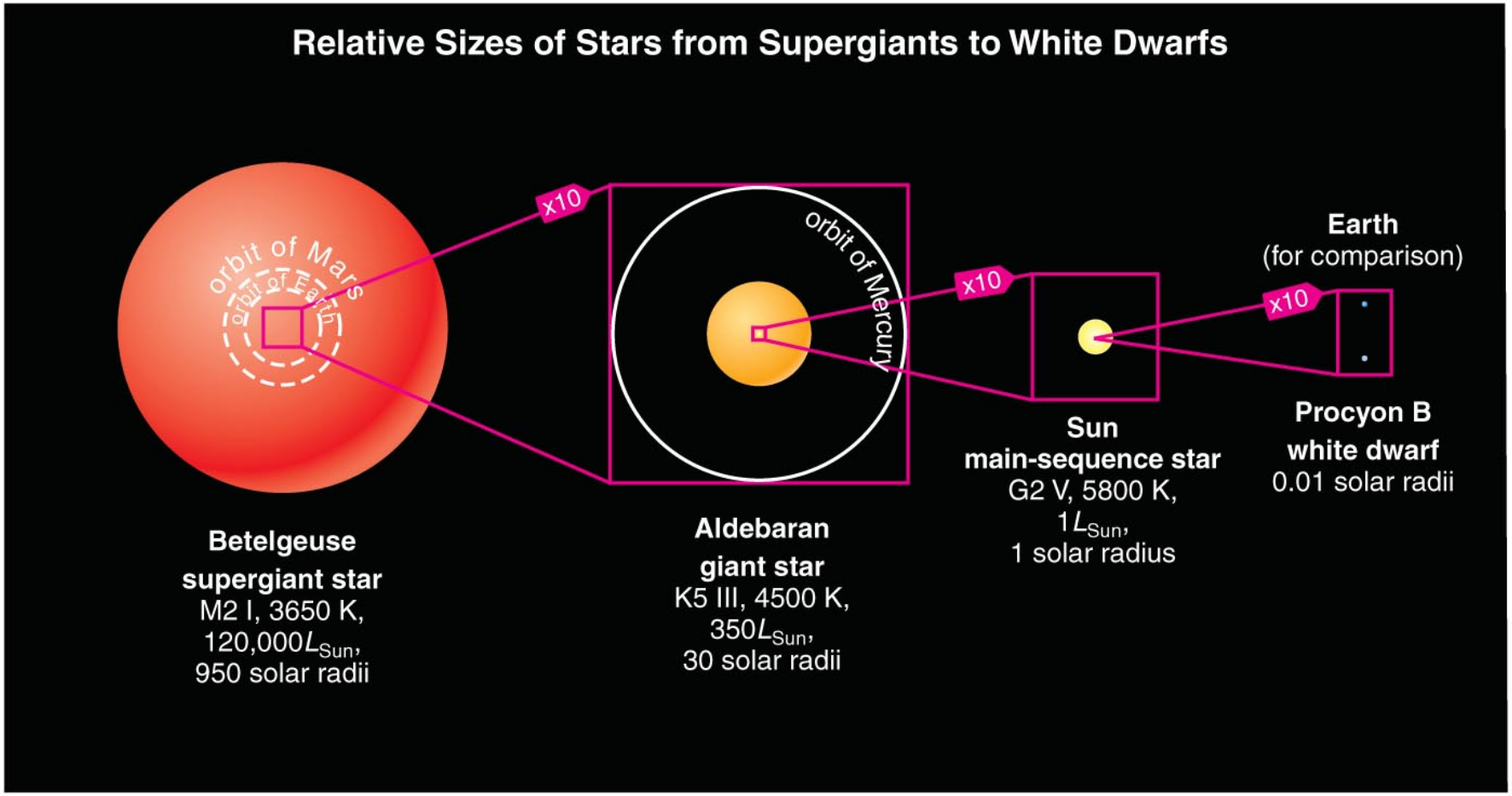

© 2014 Pearson Education, Inc.

Off the Main Sequence

- Stellar properties depend on both mass and age: Those that have finished fusing H to He in their cores are no longer on the main sequence.

- All stars become larger and redder after exhausting their core hydrogen: **giants** and **supergiants.**

- Most stars end up small and white after fusion has ceased: **white dwarfs.**

© 2014 Pearson Education, Inc.

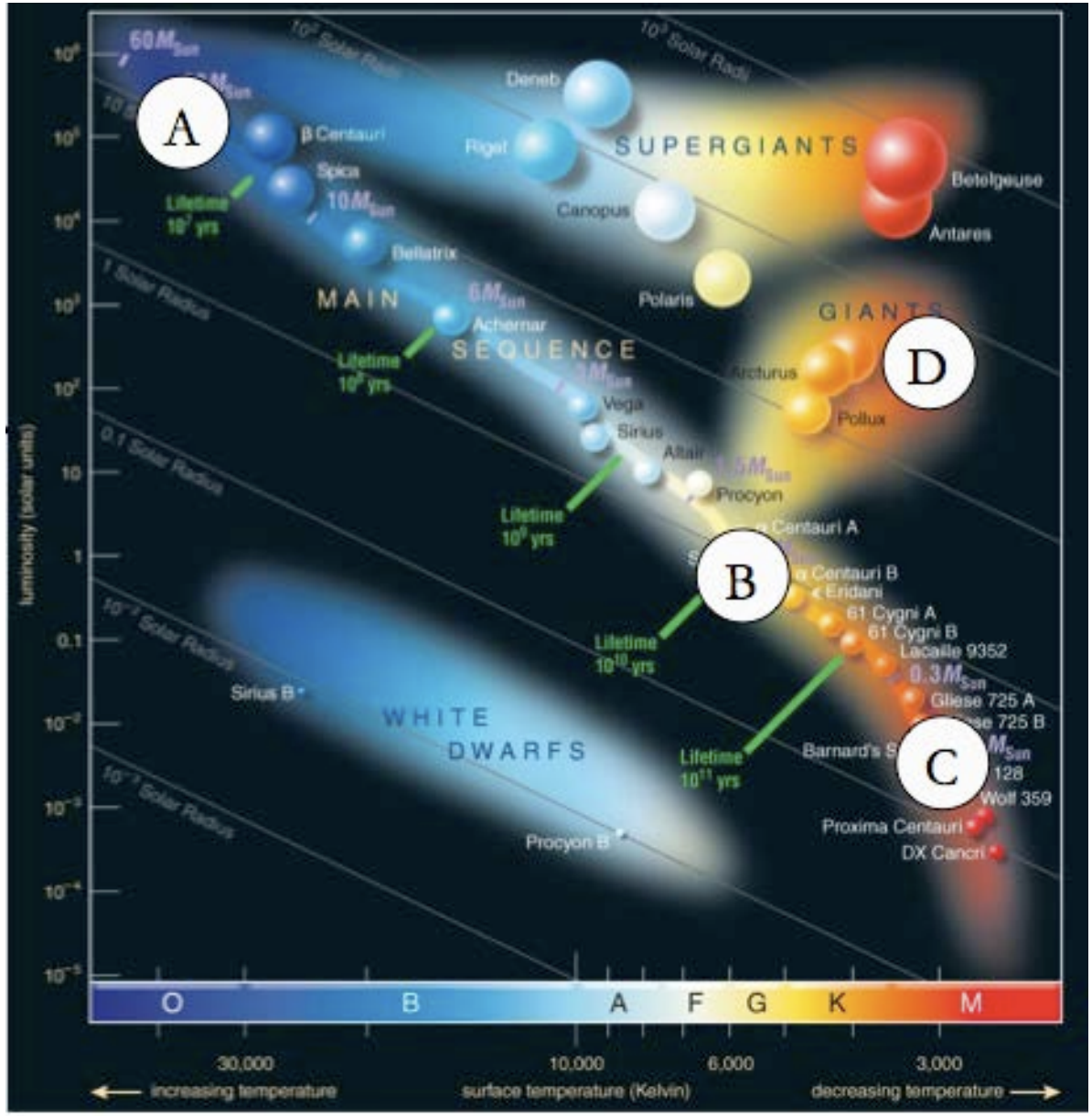

Luminosity

Temperature

- Which star is most like our Sun?

© 2014 Pearson Education, Inc.

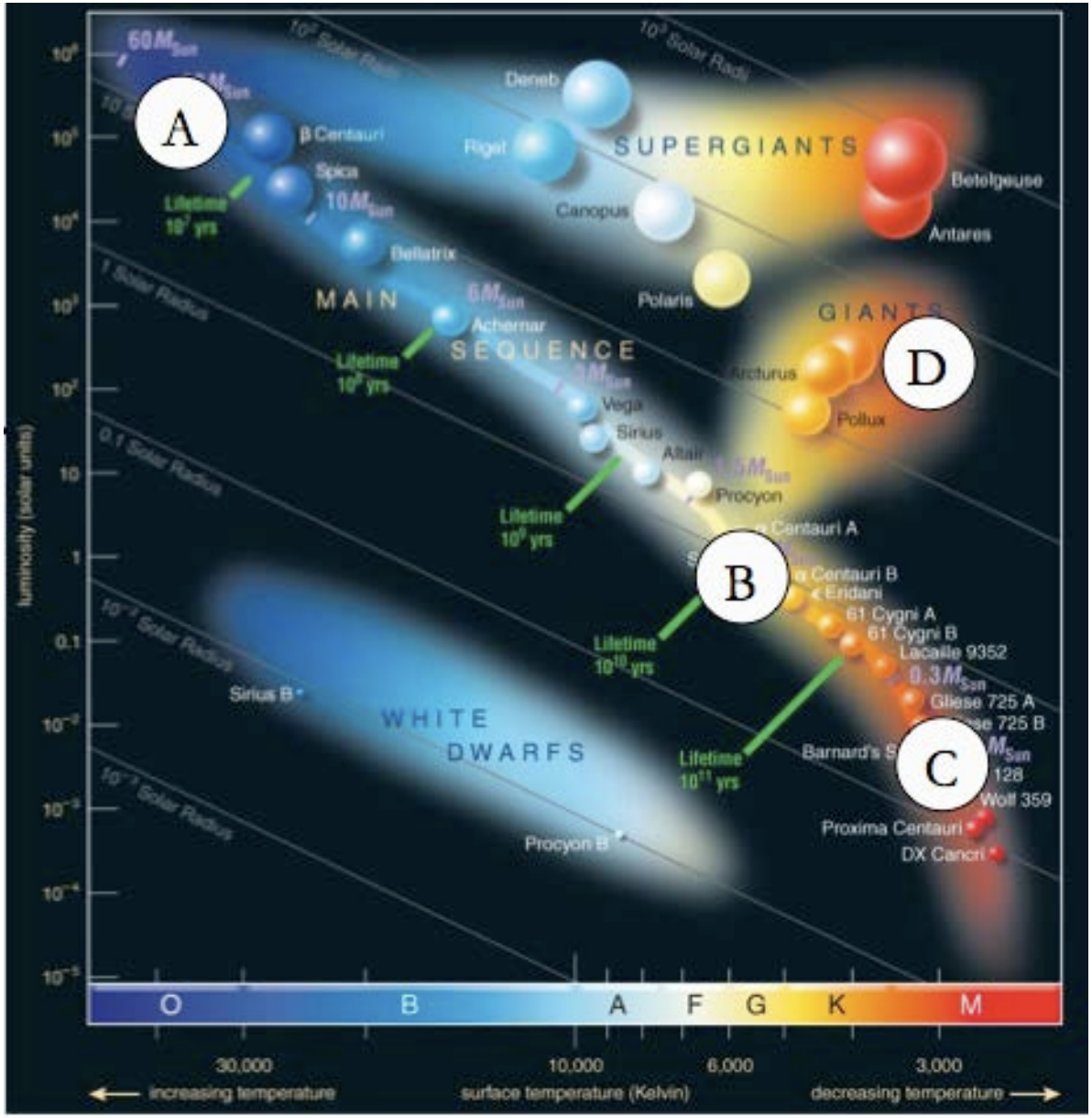

Luminosity

Temperature

- Which star is most like our Sun?

B

© 2014 Pearson Education, Inc.

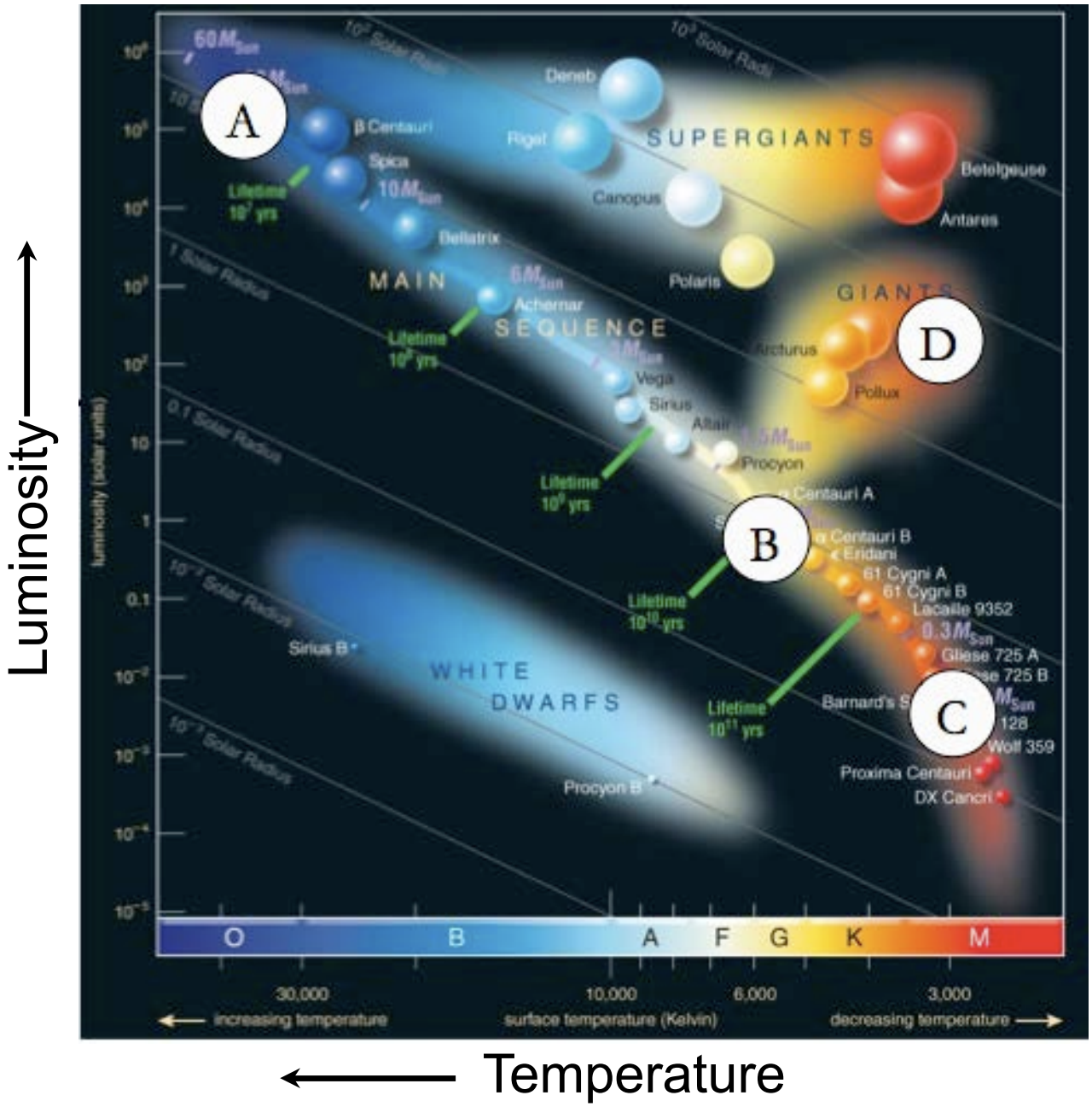

- Which of these stars will have changed the least 10 billion years from now?

© 2014 Pearson Education, Inc.

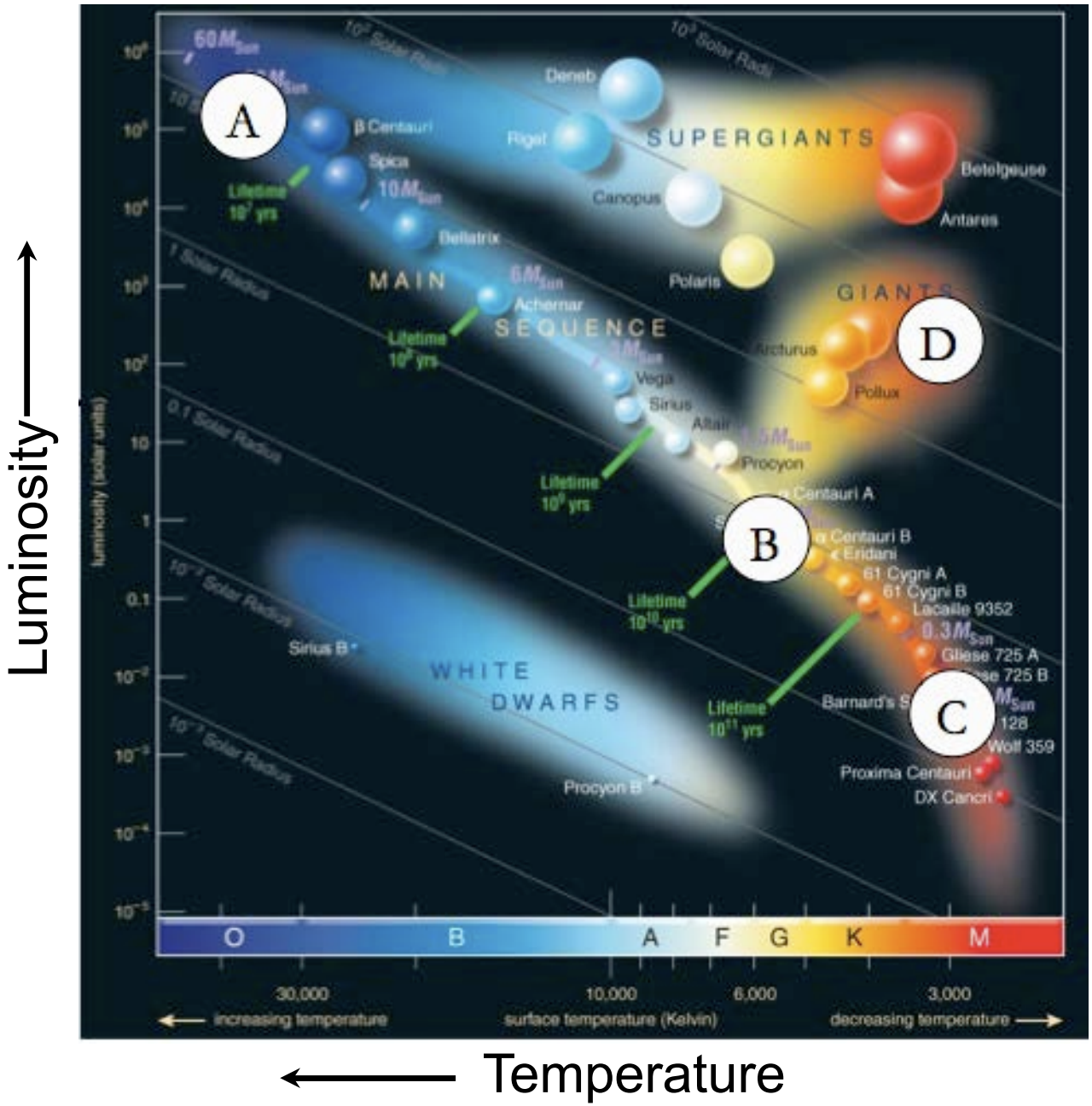

Luminosity

Temperature

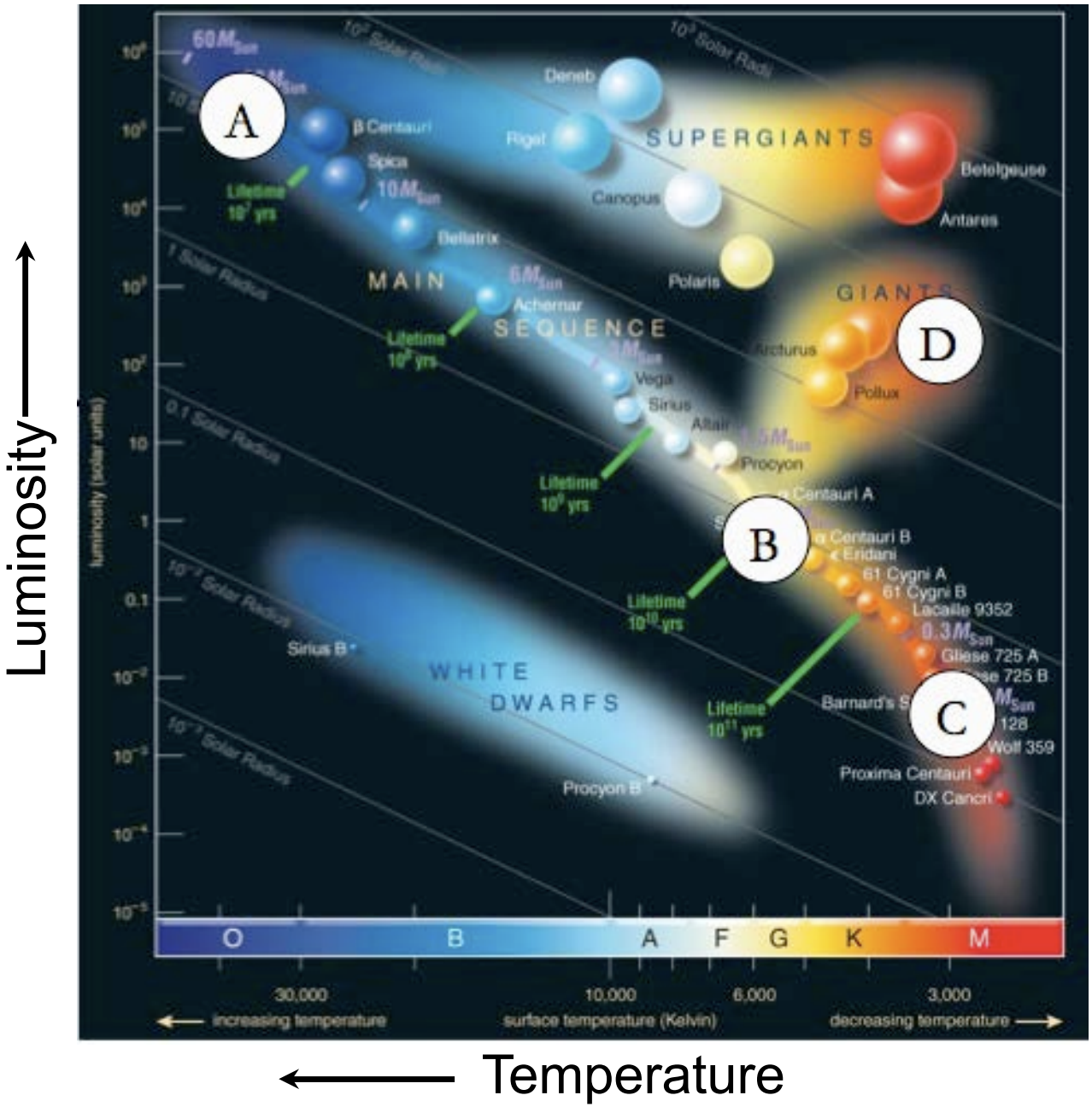

- Which of these stars will have changed the least 10 billion years from now?

C

© 2014 Pearson Education, Inc.

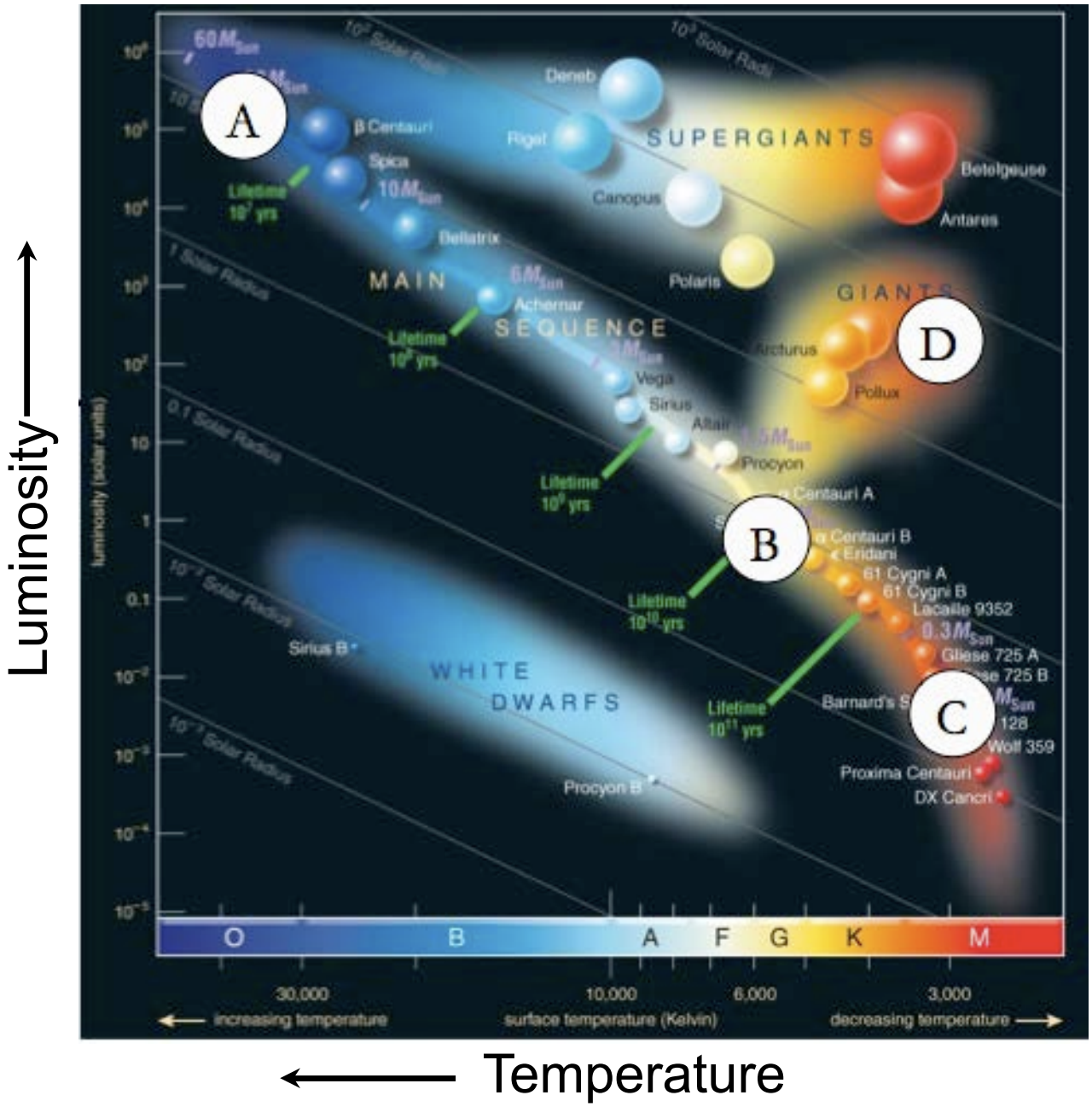

- Which of these stars can be no more than 10 million years old?

© 2014 Pearson Education, Inc.

Luminosity

Temperature

- Which of these stars can be no more than 10 million years old?

A

© 2014 Pearson Education, Inc.

Variable Stars

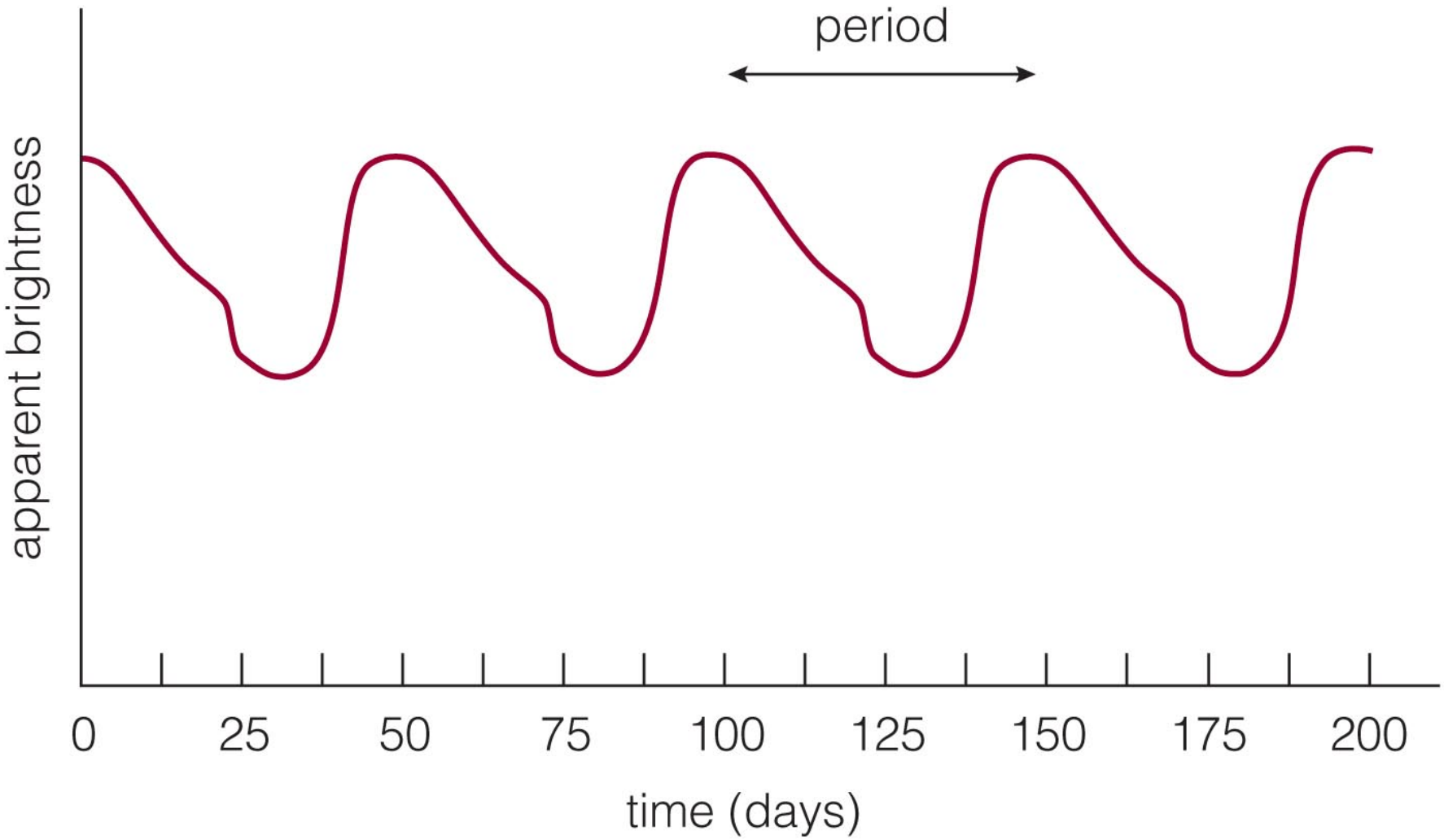

© 2014 Pearson Education, Inc.

Variable Stars: Long-Period Variables

Many stars are found to pulsate in size and brightness. These stars are called **pulsating variable stars**.

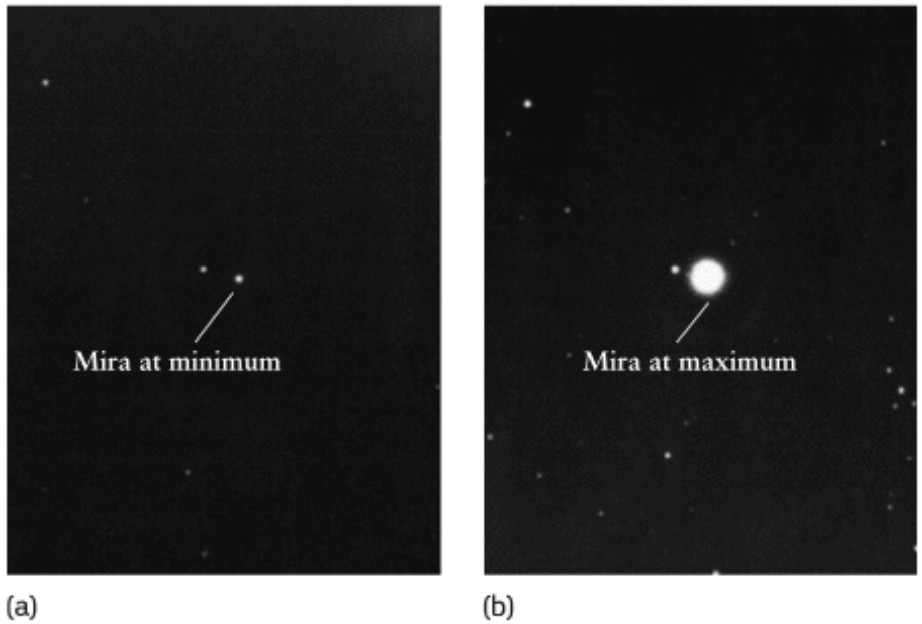

Long-period variables are **pulsating cool red giants** that vary in brightness by a factor of 100 over a period of months to years. Typical surface temperatures of long-period variables are ~3,500K and luminosities of 10-10,000 L_{solar}.

The first **long-period variable** star discovered was Mira (Period ~ 332 days).

Variable Stars: Cepheid Variables

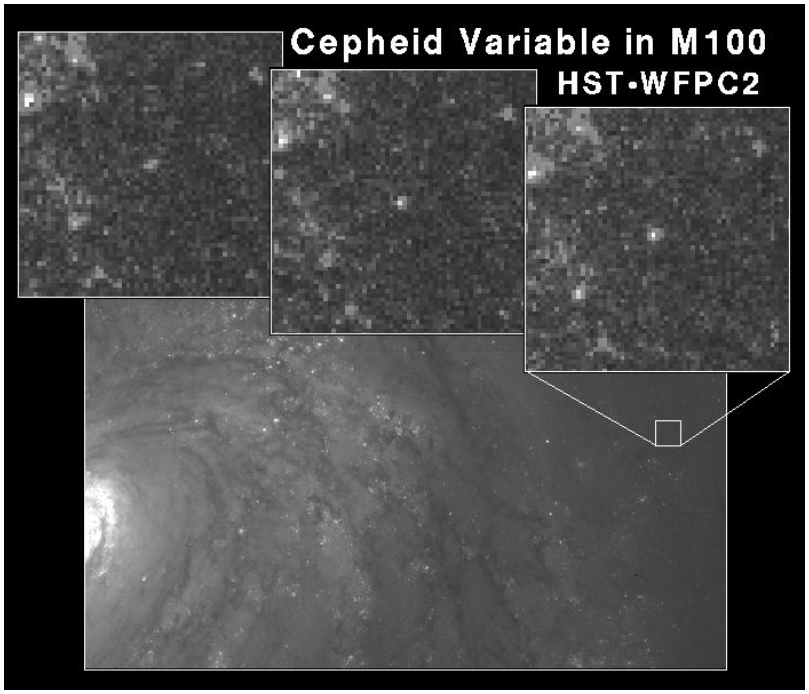

Pulsating supergiant stars that exhibit rapid brightening followed by gradual dimming with periods ranging from a few to a hundred days **are called Cepheid variables**.

The first Cepheid variable discovered was δ Cephei.

Variable Stars

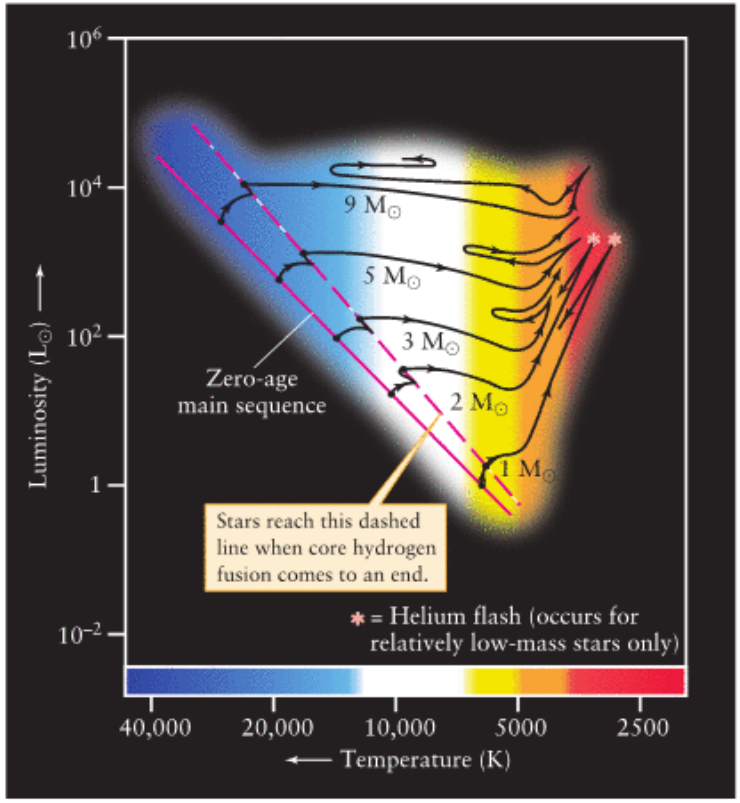

(a) Post-main-sequence evolutionary tracks of five stars with different mass

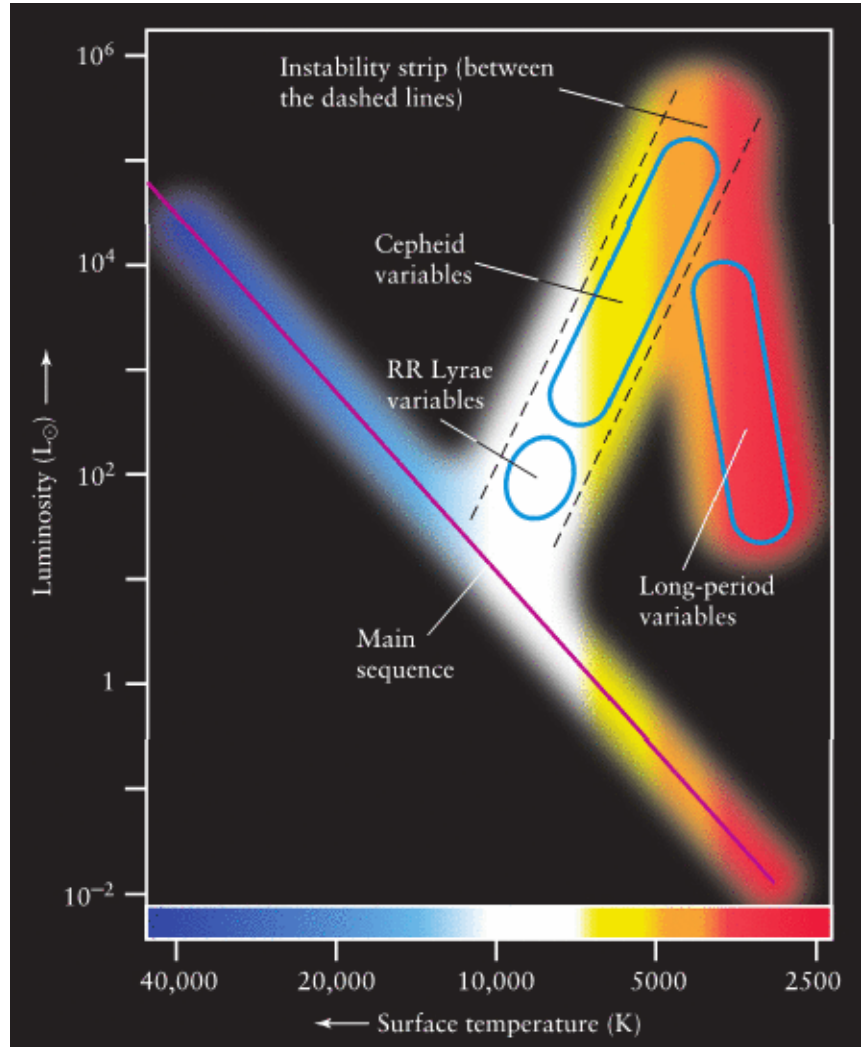

After He fusion begins stars move across an instability strip near the middle of the H-R diagram where they begin to pulsate.

Variable Stars

Why Cepheids vary:

When a Cepheid variable pulsates, the star's surface oscillates up and down. During these cyclical expansions and contractions, the star's gases alternately heat up and cool down.

Arthur Eddington suggested that a Cepheid pulsates because the **star is more opaque when compressed** than when expanded. When the star is compressed and opaque, heat cannot easily escape increasing the internal pressure that pushes the star surface outward.

John Cox showed that under certain conditions He in the outer layers of a star becomes ionized and opaque when compressed.

Cepheid Variables: Period-Luminosity Relation

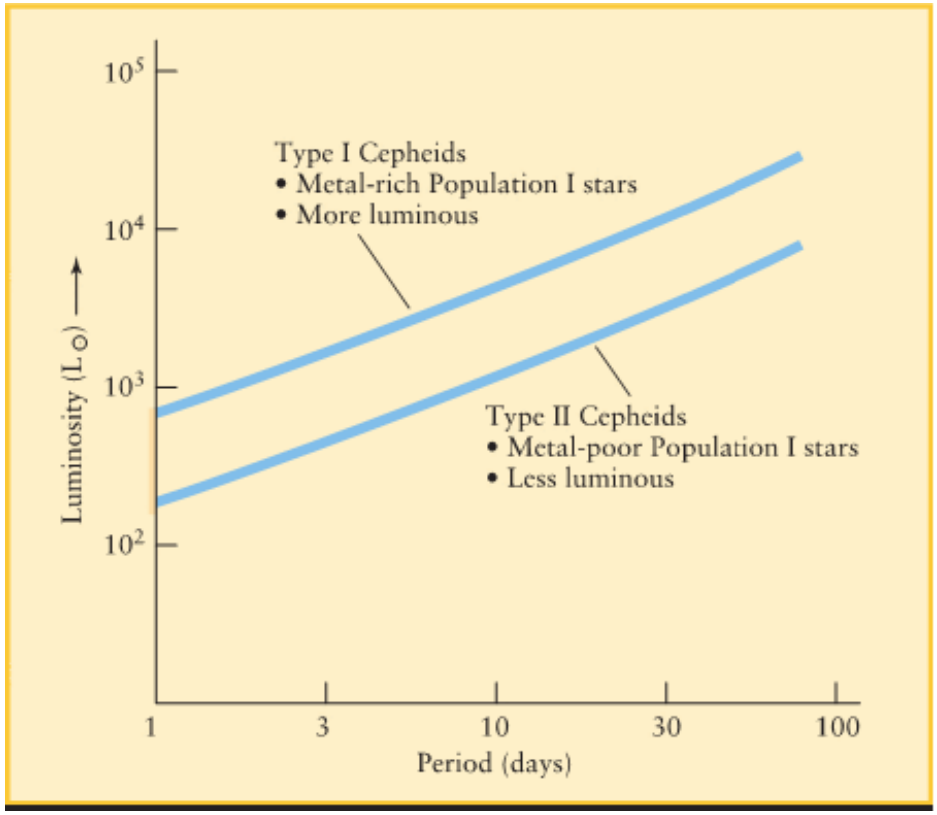

The **P-L relation** together with the brightness of a Cepheid are **used to infer its distance.**

The abundance of metals in a Cepheid's outer layers plays a significant role on how it pulsates.

Metal rich Cepheids are called **Type I Cepheids.**

Metal poor Cepheids are called **Type II Cepheids.**

The period of a Cepheid's pulsations is correlated to its **average luminosity**.

Variable Stars: RR Lyrae Stars

RR Lyrae variables are pulsating horizontal branch stars of spectral class A (and rarely F), with a mass of around half the Sun's. Their periods are less than one day and they are commonly found in globular clusters.

RR Lyrae stars are old, relatively low mass, metal-poor "Population II" stars.

RR Lyrae stars are named for their prototype RR Lyrae in the constellation Lyra.

What have we learned?

- **What is a Hertzsprung-Russell diagram?**
  - An H-R diagram plots stellar luminosity of stars versus surface temperature (or color or spectral type).
- **What is the significance of the main sequence?**
  - Normal stars that fuse H to He in their cores fall on the main sequence of an H-R diagram.
  - A star's mass determines its position along the main sequence (high-mass: luminous and blue; low-mass: faint and red).

© 2014 Pearson Education, Inc.

What have we learned?

- **What are giants, supergiants, and white dwarfs?**
  - All stars become larger and redder after core hydrogen burning is exhausted: **giants** and **supergiants**.
  - Most stars end up as tiny **white dwarfs** after fusion has ceased.
- **Why do the properties of some stars vary?**
  - Some stars fail to achieve balance between power generated in the core and power radiated from the surface.

© 2014 Pearson Education, Inc.

15.3 Star Clusters

- Our goals for learning:
  - **What are the two types of star clusters?**
  - **How do we measure the age of a star cluster?**

© 2014 Pearson Education, Inc.

What are the two types of star clusters?

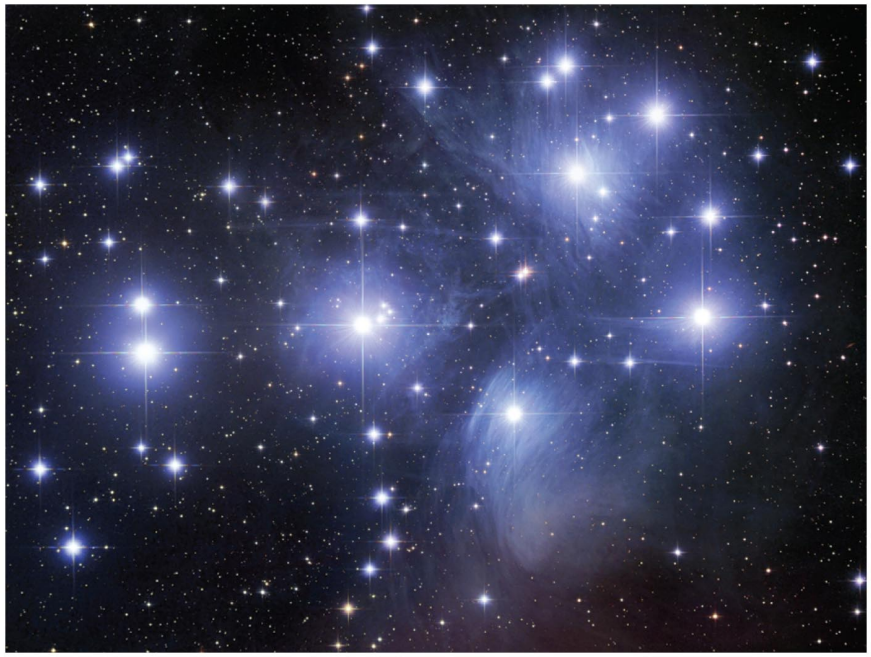

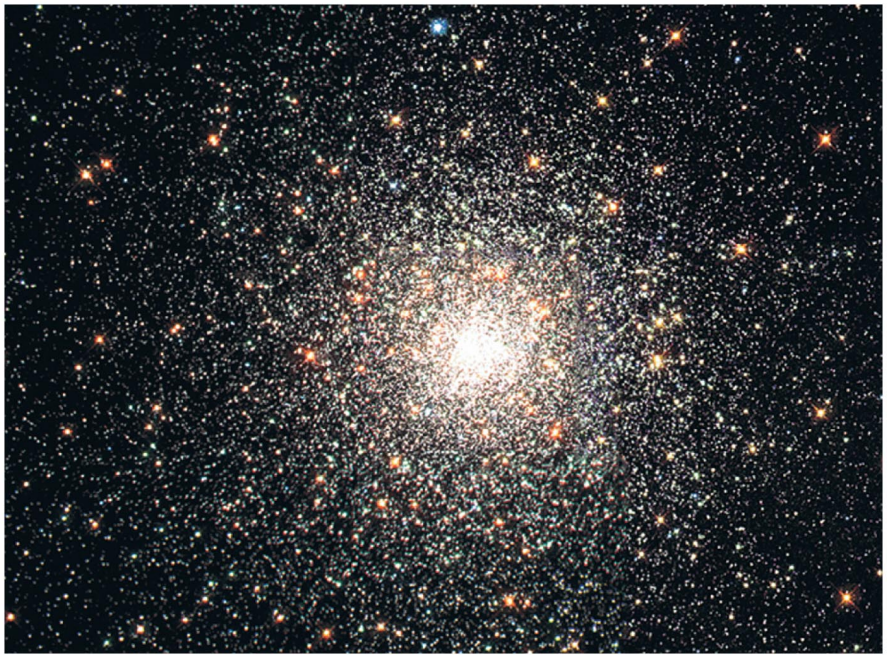

© 2014 Pearson Education, Inc.

Star Clusters

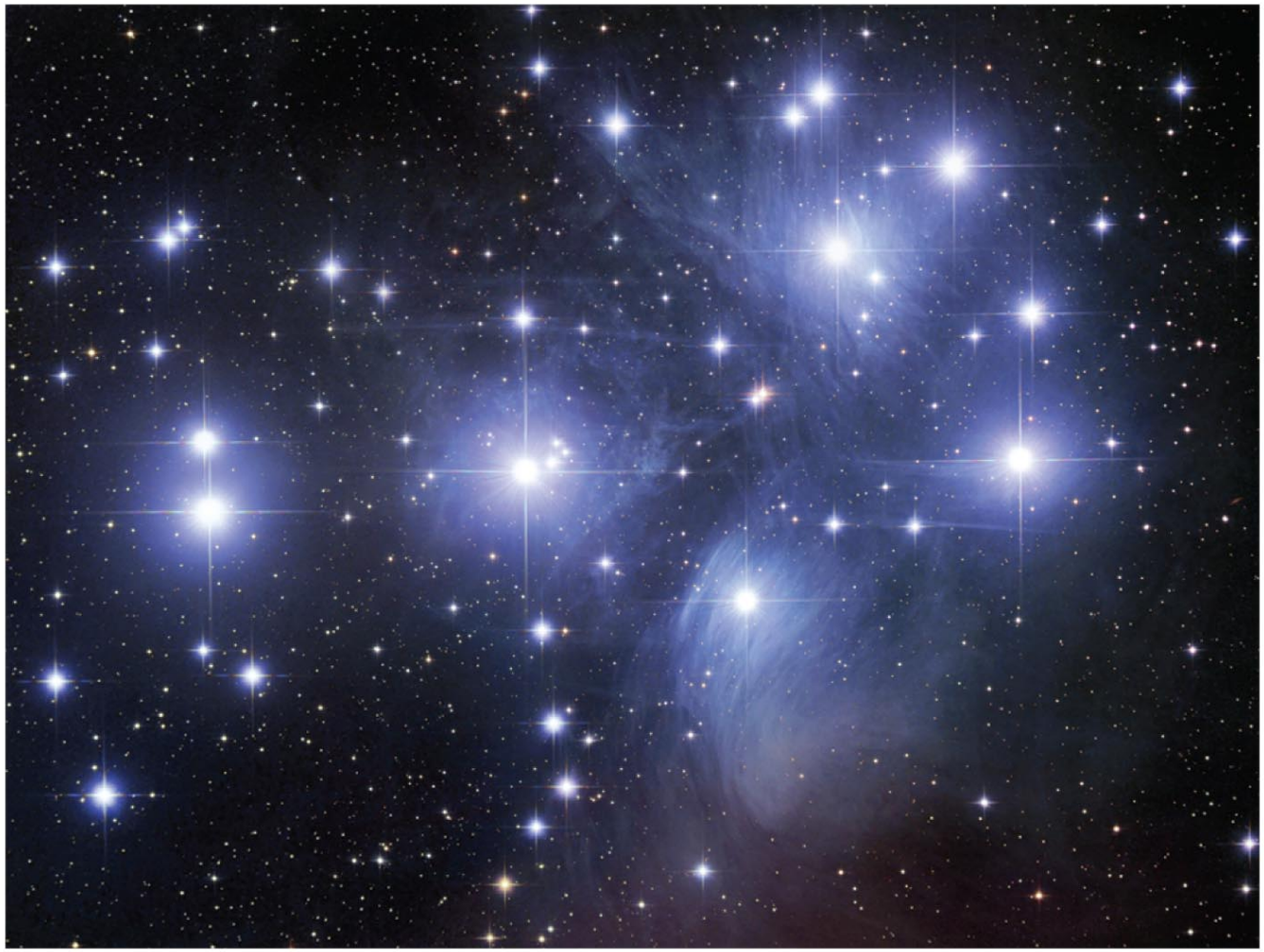

Large cold and dense clouds of gas and dust can collapse to form groups of stars referred to as **star clusters**.

There are two main types of star clusters: open and globular clusters.

Because the stars in a star cluster were all born at roughly the same time, the different **properties of all the stars in a cluster are a function only of mass.** By studying stars clusters we see how stars of different mass evolve differently.

Over time, radiation pressure from the cluster will disperse the molecular cloud. Typically, ~ **10% of the mass of a gas cloud will coalesce into stars** before radiation pressure drives the rest away.

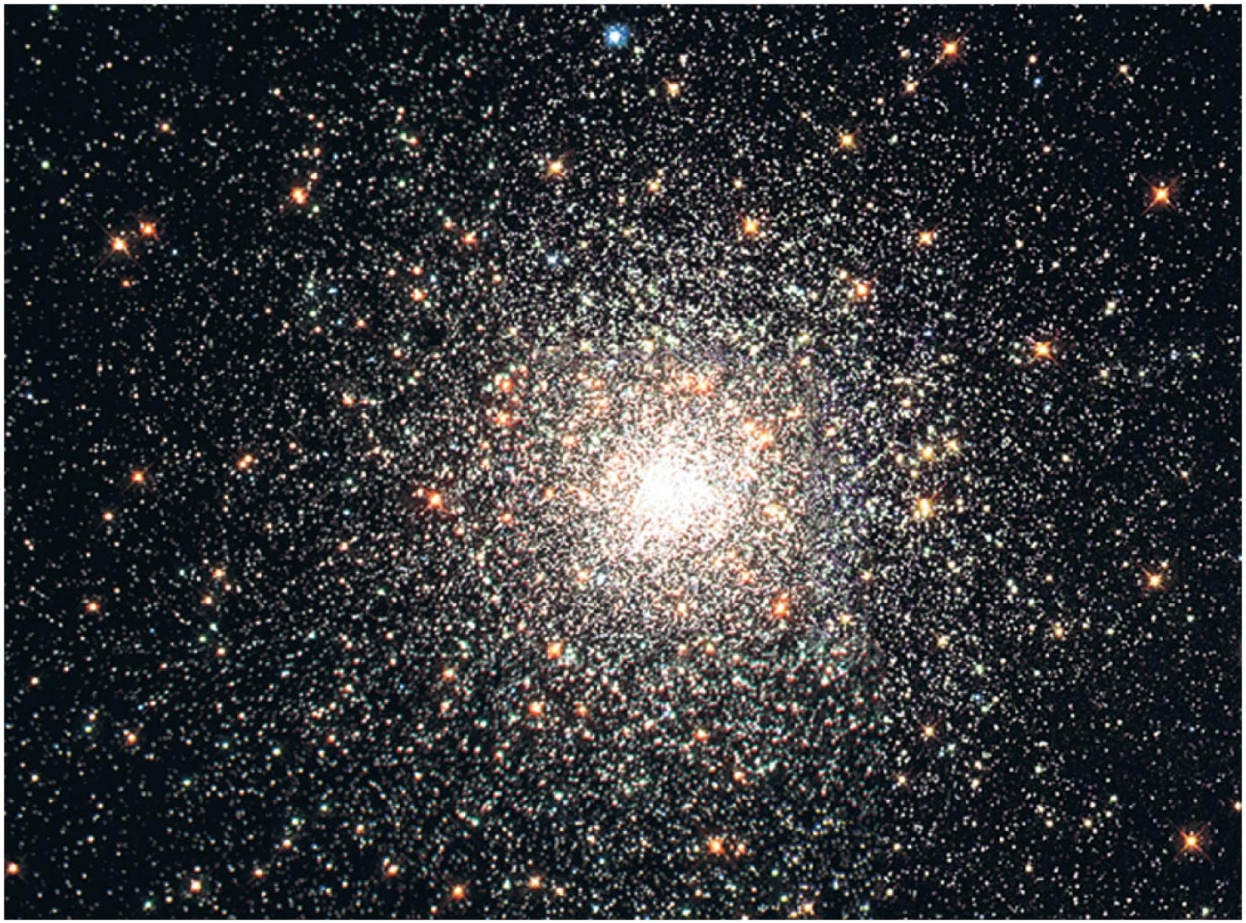

- ***Open cluster:*** is a group of up to a few thousand stars that were formed from the same giant molecular cloud, and are still loosely gravitationally bound to each other.

- ***Globular cluster:*** Up to a million or more stars in a dense ball tightly bound together by gravity

How do we measure the age of a star cluster?

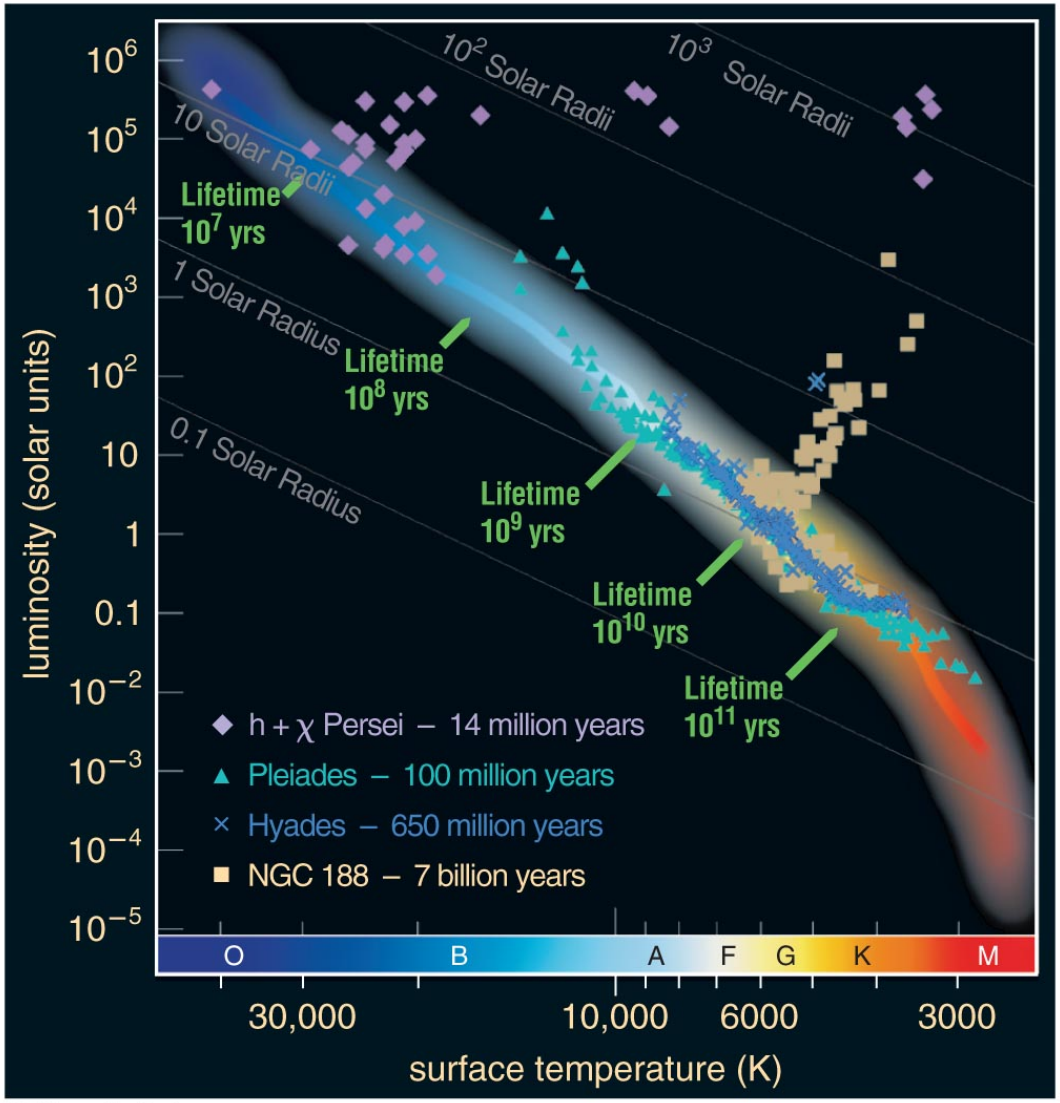

© 2014 Pearson Education, Inc.

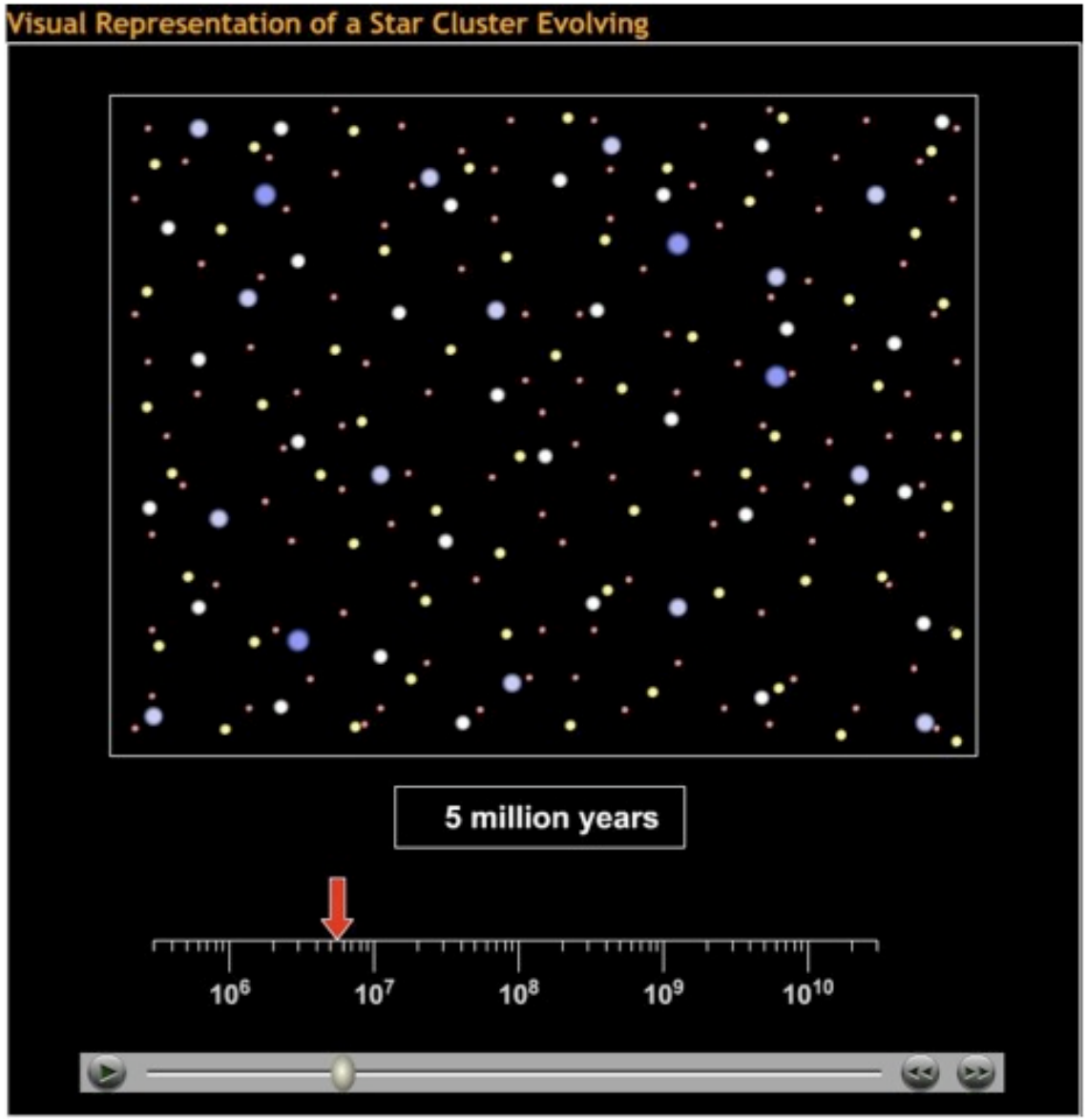

- Massive blue stars die first, followed by white, yellow, orange, and red stars.

© 2014 Pearson Education, Inc.

Example of Open Cluster: Pleiades

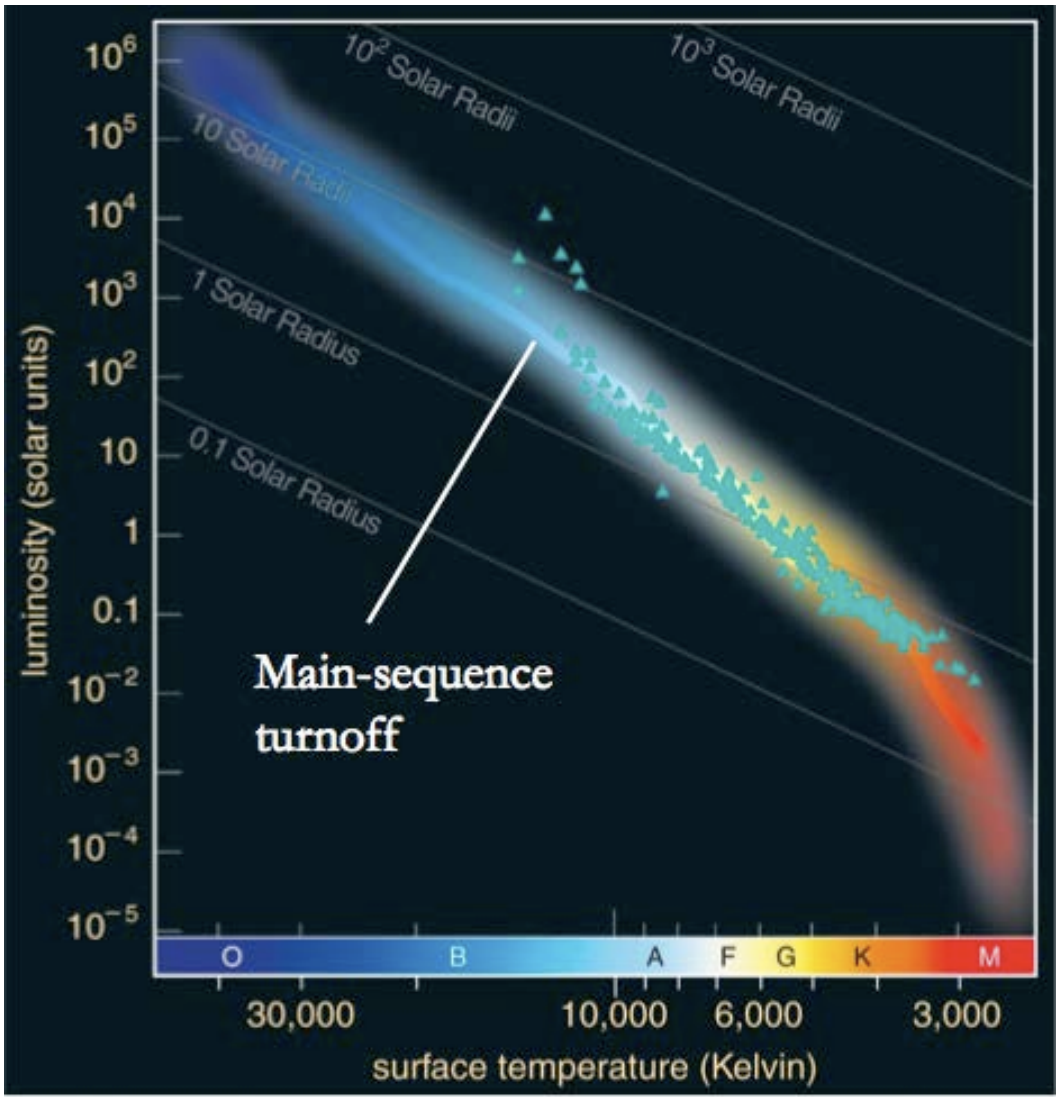

- The Pleiades cluster now has no stars with life expectancy less than around 100 million years.
- Only the most massive stars have left the main sequence

Example of Open Cluster: Pleiades

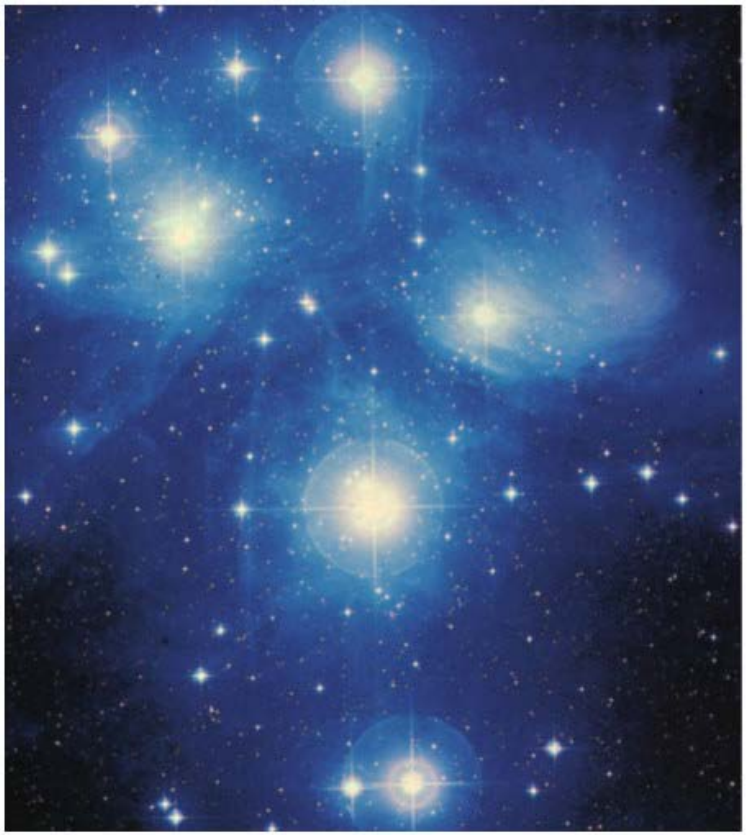

(a)

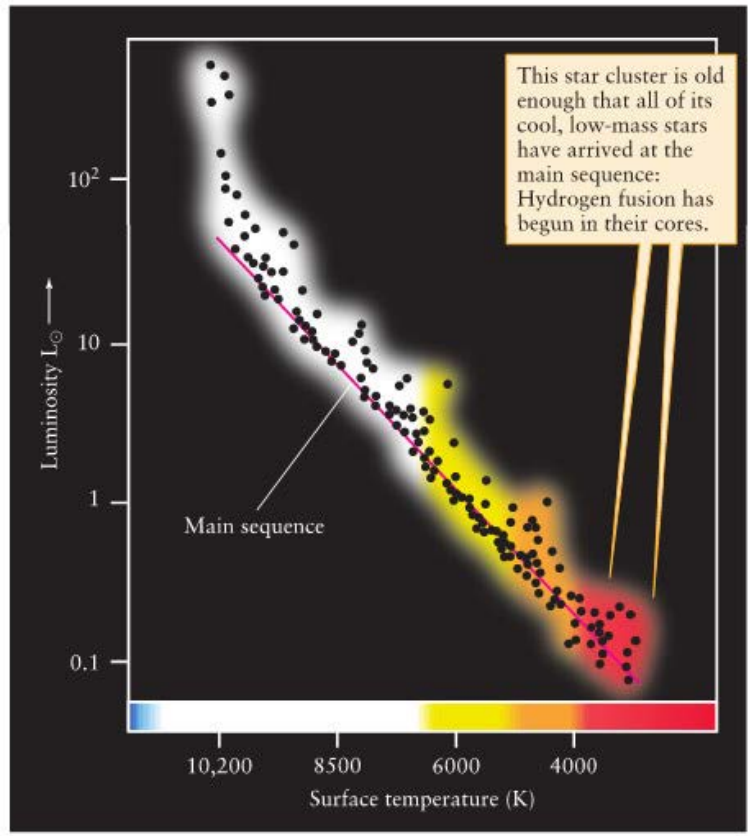

The Pleiades star cluster R I V U X G

(b) An H-R diagram of the stars in the Pleiades

The Pleiades and its H-R Diagram (a) The Pleiades star cluster is 380 ly from Earth in the constellation Taurus. (b) Each dot plotted on this H-R diagram represents a star in the Pleiades. The Pleiades is ~50×10^6 years old. Notice that the most massive stars have stopped fusing H to He in the core and have moved off the main sequence.

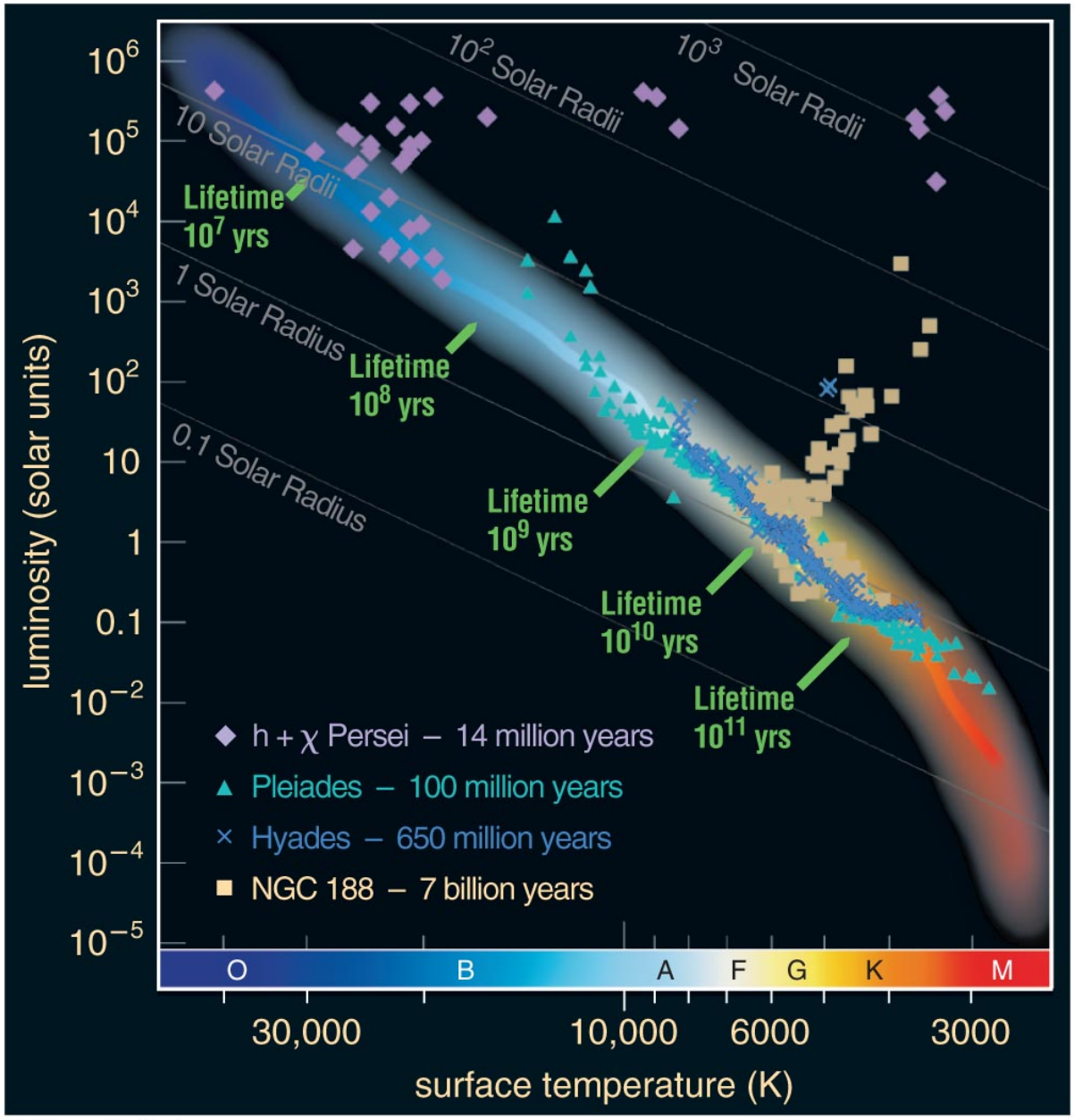

- The main-sequence turnoff point of a cluster tells us its age.

© 2014 Pearson Education, Inc.

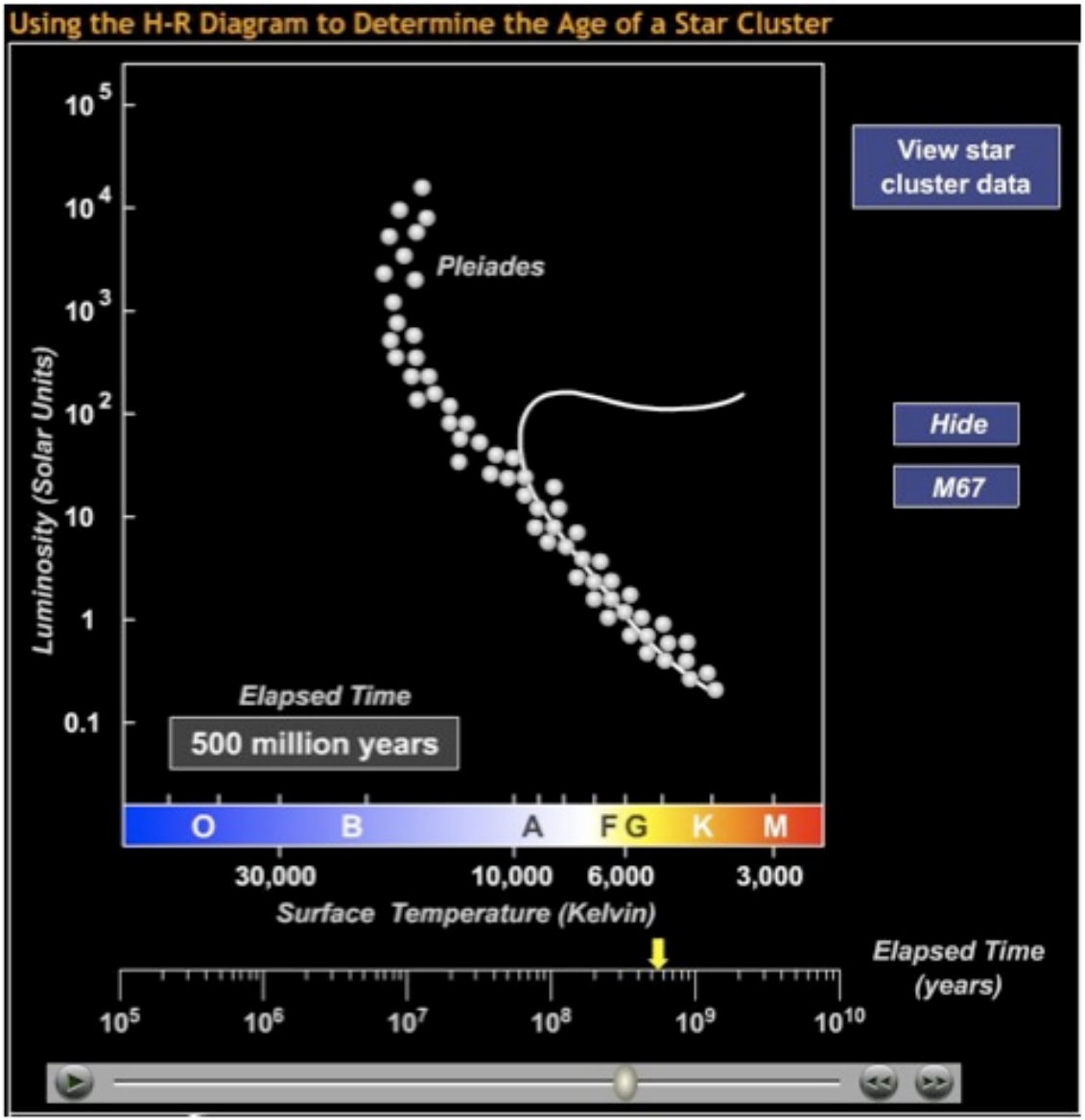

- To determine accurate ages, we compare models of stellar evolution to the cluster data.

© 2014 Pearson Education, Inc.

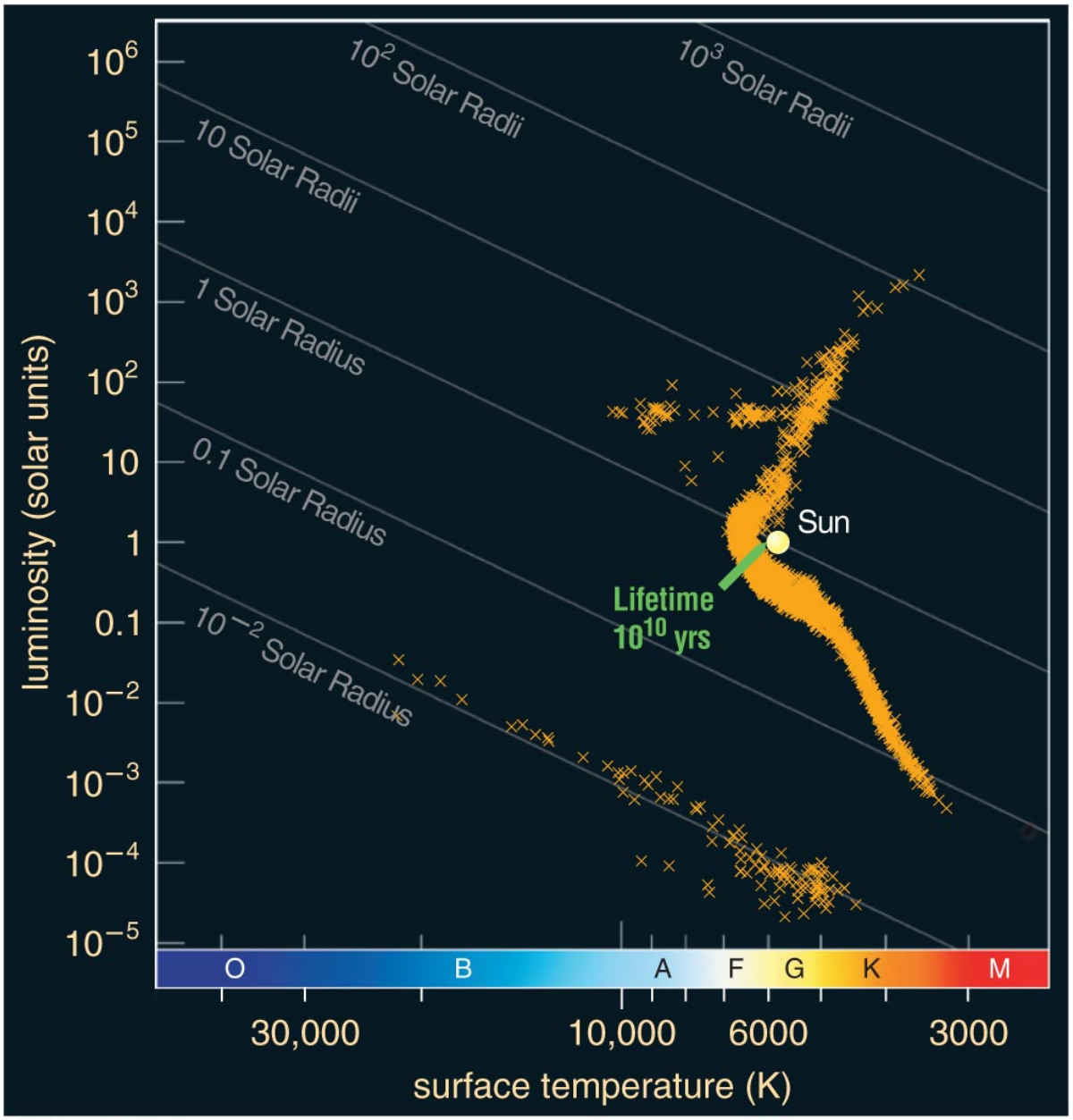

- Detailed modeling of the oldest globular clusters reveals that they are about 13 billion years old.

© 2014 Pearson Education, Inc.

What have we learned?

- **What are the two types of star clusters?**
  - Open clusters are loosely packed and contain up to a few thousand stars.
  - Globular clusters are densely packed and contain hundreds of thousands of stars.
- **How do we measure the age of a star cluster?**
  - A star cluster's age roughly equals the life expectancy of its most massive stars still on the main sequence.

© 2014 Pearson Education, Inc.